www.mymathscloud.com
My Maths Cloud

UNIVERSITY OF CAMBRIDGE INTERNATIONAL EXAMINATIONS
International General Certificate of Secondary Education

CANDIDATE NAME

CENTRE NUMBER

CANDIDATE NUMBER

3360305085

CAMBRIDGE INTERNATIONAL MATHEMATICS **0607/04**

Paper 4 (Extended) **October/November 2012**

2 hours 15 minutes

Candidates answer on the Question Paper

Additional Materials: Geometrical Instruments
Graphics Calculator

READ THESE INSTRUCTIONS FIRST

Write your Centre number, candidate number and name on all the work you hand in.
Write in dark blue or black pen.
Do not use staples, paper clips, highlighters, glue or correction fluid.
You may use a pencil for any diagrams or graphs.
DO **NOT** WRITE IN ANY BARCODES.

Answer **all** the questions.
Unless instructed otherwise, give your answers exactly or correct to three significant figures as appropriate.
Answers in degrees should be given to one decimal place.
For π, use your calculator value.
You must show all the relevant working to gain full marks and you will be given marks for correct methods, including sketches, even if your answer is incorrect.
The number of marks is given in brackets [ ] at the end of each question or part question.
The total number of marks for this paper is 120.

For Examiner's Use

This document consists of **19** printed pages and **1** blank page.

© UCLES 2012

www.mymathscloud.com
My Maths Cloud

Formula List

For the equation $ax^2 + bx + c = 0$ $\quad x = \dfrac{-b \pm \sqrt{b^2 - 4ac}}{2a}$

Curved surface area, A, of cylinder of radius r, height h. $\quad A = 2\pi rh$

Curved surface area, A, of cone of radius r, sloping edge l. $\quad A = \pi rl$

Curved surface area, A, of sphere of radius r. $\quad A = 4\pi r^2$

Volume, V, of pyramid, base area A, height h. $\quad V = \dfrac{1}{3}Ah$

Volume, V, of cylinder of radius r, height h. $\quad V = \pi r^2 h$

Volume, V, of cone of radius r, height h. $\quad V = \dfrac{1}{3}\pi r^2 h$

Volume, V, of sphere of radius r. $\quad V = \dfrac{4}{3}\pi r^3$

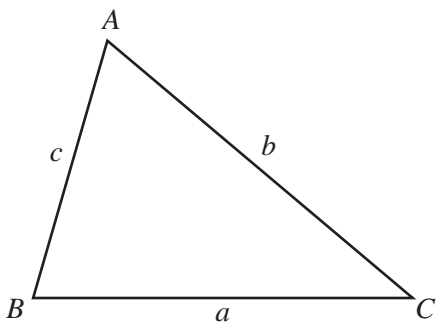

$$\frac{a}{\sin A} = \frac{b}{\sin B} = \frac{c}{\sin C}$$

$$a^2 = b^2 + c^2 - 2bc \cos A$$

$$\text{Area} = \frac{1}{2}bc \sin A$$

Answer **all** the questions.

1 A number of students were asked how many brothers or sisters they have.
The results are shown in the table.

Number of brothers or sisters	0	1	2	3	4	5	6
Frequency	9	15	13	6	2	3	2

Find

(a) the number of students,

Answer(a) ..... [1]

(b) the median,

Answer(b) ..... [1]

(c) the mean,

Answer(c) ..... [1]

(d) the upper quartile,

Answer(d) ..... [1]

(e) the range,

Answer(e) ..... [1]

(f) the mode.

Answer(f) ..... [1]

www.mymathscloud.com
My Maths Cloud

www.mymathscloud.com
My Maths Cloud

2 **(a)** Mr Pereira shares \$200 between his two sons in the ratio

Pedro : Jose = 3 : 2.

(i) Write this ratio in the form n : 1.

Answer(a)(i) ..... : 1 [1]

(ii) Show that Pedro receives \$120.

[1]

(iii) Pedro invests his \$120 at a rate of 4 % per year **simple** interest.

Calculate the **total amount** Pedro has after 2 years.

Answer(a)(iii) \$ ..... [2]

(iv) Jose invests his \$80 at a rate of 3.95 % per year **compound** interest.

Calculate the **total amount** Jose has after 2 years.

Answer(a)(iv) \$ ..... [2]

(v) Show that, over 2 years, 3.95% per year compound interest is better than 4% per year simple interest.

[2]

www.mymathscloud.com
My Maths Cloud

(b) The value of Mr Pereira's car is \$24 000.
The value of the car decreases by 10 % each year.

(i) Find the value of the car after 2 years.

Answer(b)(i) \$ ..... [2]

(ii) Find the number of **complete** years it takes for the value of the car to reduce from \$24 000 to \$10 000.

Answer(b)(ii) ..... [2]

www.mymathscloud.com
My Maths Cloud

3

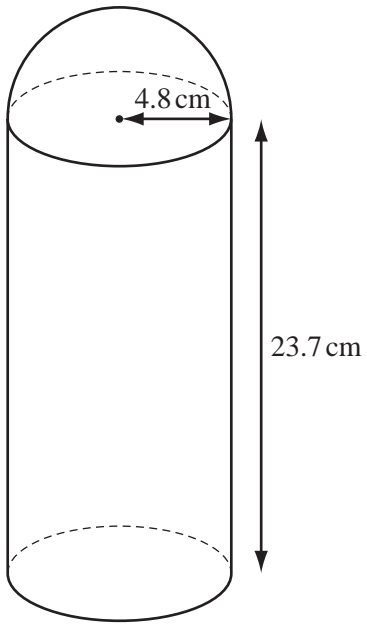

NOT TO SCALE

The diagram shows a solid made using a hemisphere and a cylinder.
The radius of both the hemisphere and the cylinder is 4.8 cm.
The height of the cylinder is 23.7 cm.

(a) **(i)** Calculate the volume of the solid.
Give your answer correct to the nearest cubic centimetre.

Answer(a)(i) ..... cm^3 [4]

(ii) Write your answer to **part(a)(i)** in cubic metres.

Answer(a)(ii) ..... m^3 [1]

(iii) The solid is made of wood.
1 m^3 of wood has a mass of 820 kg.

Calculate the mass of the solid.

Answer(a)(iii) ..... kg [1]

www.mymathscloud.com
My Maths Cloud

(b) The surface of the solid, including the base, is painted at a cost of 0.15 cents per square centimetre.

Calculate the cost of painting the solid.
Give your answer in **dollars**, correct to the nearest cent.

Answer(b) $ ..... [5]

www.mymathscloud.com
My Maths Cloud

4 **(a)** Each interior angle of a regular polygon with n sides is 175°.

Find n.

Answer(a) $n =$ ..... [2]

(b)

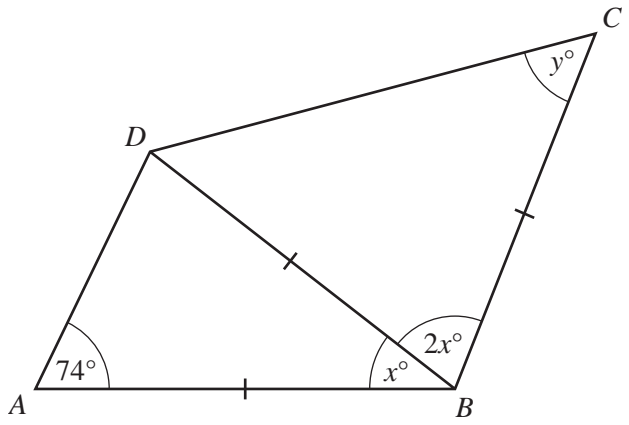

NOT TO SCALE

In the diagram $BA = BD = BC$.
Angle $DAB = 74°$, angle $ABD = x°$, angle $DBC = 2x°$ and angle $BCD = y°$.

(i) Find the value of y.

Answer(b)(i) $y =$ ..... [3]

(ii) Explain why AD is not parallel to BC.

.....

..... [2]

www.mymathscloud.com
My Maths Cloud

(c)

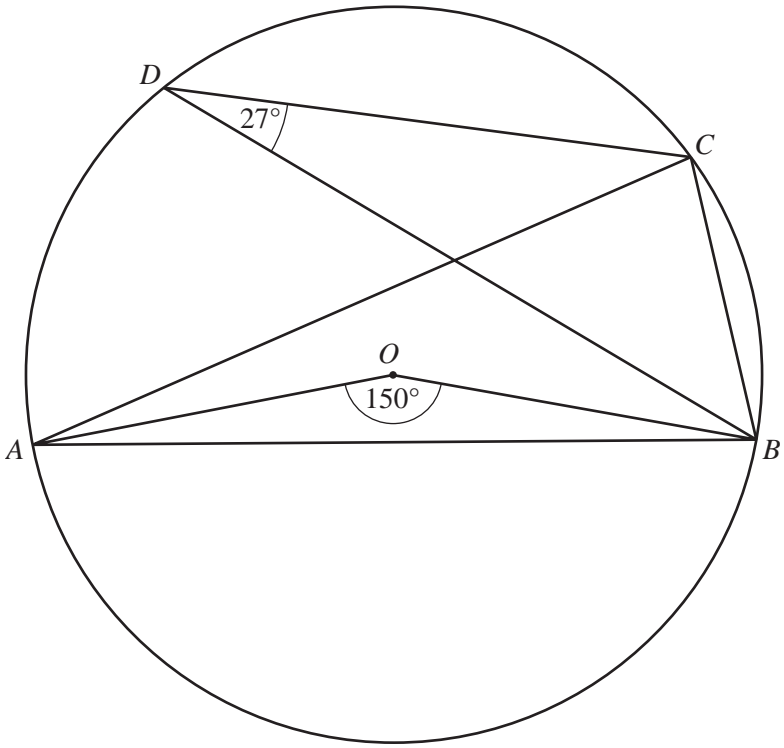

NOT TO SCALE

In the diagram A, B, C and D lie on the circle, centre O.
Angle $AOB = 150°$ and angle $BDC = 27°$.

Calculate

(i) angle ACB,

Answer(c)(i) ..... [1]

(ii) angle OAC.

Answer(c)(ii) ..... [3]

www.mymathscloud.com
My Maths Cloud

5

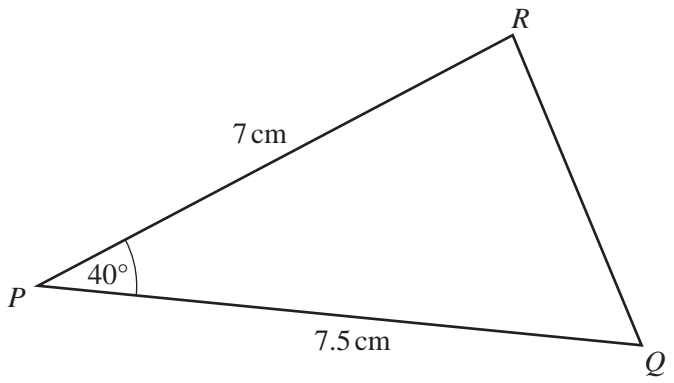

NOT TO SCALE

(a) Calculate the area of triangle *PQR*.

Answer(a) ..... cm^2 [2]

(b) Calculate *QR*.

Answer(b) ..... cm [3]

www.mymathscloud.com
My Maths Cloud

6

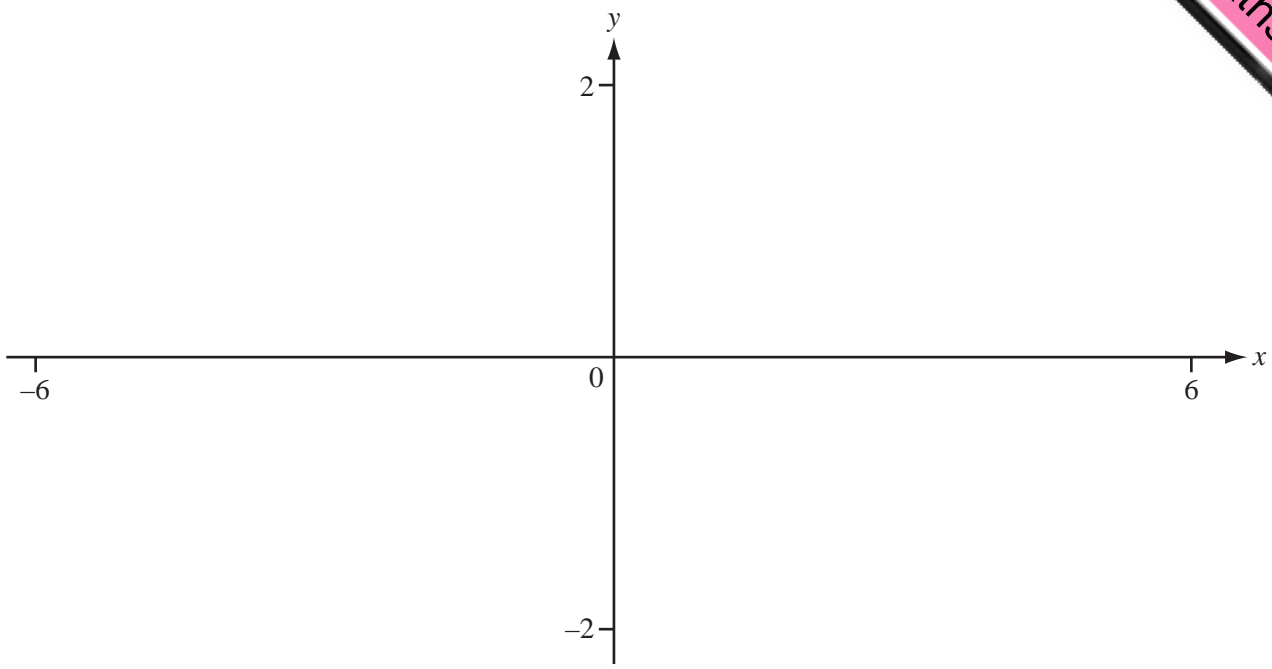

$$f(x) = \frac{4}{x^2 - x - 6}$$

(a) On the diagram sketch the graph of $y = f(x)$ for $-6 \leqslant x \leqslant 6$. [5]

(b) Write down the equations of the three asymptotes.

Answer(b) ..... , ... , ... [3]

(c) Find the range of $f(x)$.

Answer(c) ..... [3]

(d) Write down the range of $|f(x)|$.

Answer(d) ..... [1]

(e) $g(x) = \log x$

(i) On the same diagram sketch the graph of $y = g(x)$. [2]

(ii) Solve the equation $\dfrac{4}{x^2 - x - 6} = \log x$.

Answer(e)(ii) $x =$ ..... or $x =$ ..... [2]

(iii) Solve the equation $\left|\dfrac{4}{x^2 - x - 6}\right| = \log x$.

Answer(e)(iii) ..... [1]

www.mymathscloud.com
My Maths Cloud

7

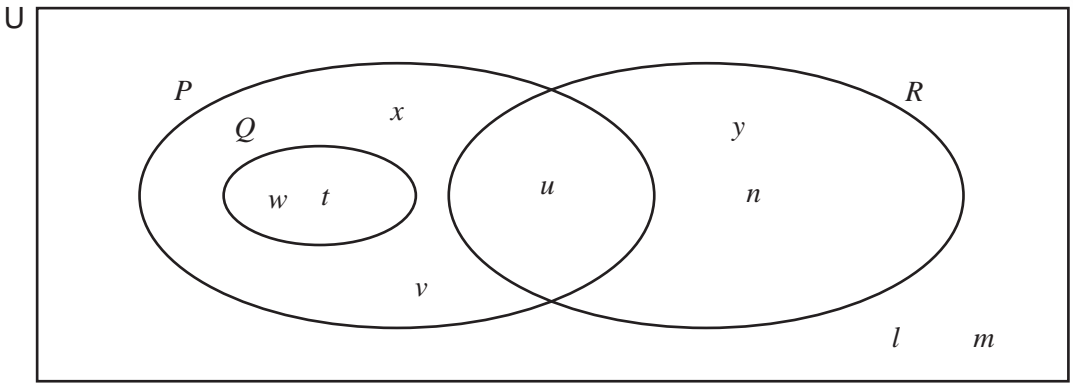

The Venn diagram shows three sets P, Q and R.
$\mathsf{U} = \{l, m, n, t, u, v, w, x, y\}$

(a) Use set notation to complete each statement.

(i) y ..... R [1]

(ii) Q ..... P [1]

(iii) $Q \cap R =$ ..... [1]

(iv) P ..... $Q = P$ [1]

(b) List the elements of the following sets.

(i) $P = \{$ ..... $\}$ [1]

(ii) $P \cap Q = \{$ ..... $\}$ [1]

(iii) $(P \cup R)' = \{$ ..... $\}$ [1]

(iv) $Q \cup R$ $\{$ ..... $\}$ [1]

www.mymathscloud.com
My Maths Cloud

8

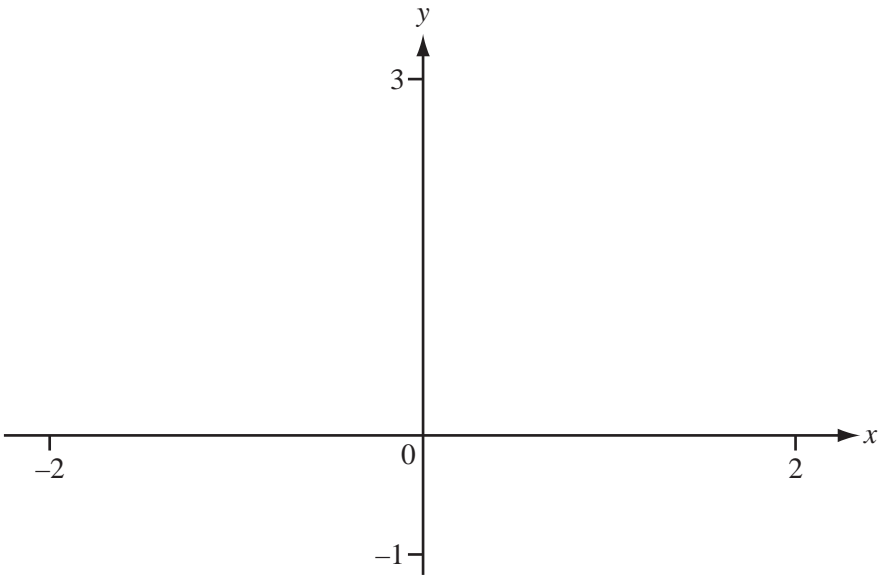

(a) Sketch the following lines.

(i) $y = x + 1$ [1]

(ii) $y = 2 - \frac{x}{3}$ [1]

(b) Find the co-ordinates of the point of intersection, I, of the two lines in **part (a)**.

Answer(b) (..... , ...) [1]

(c) Find the area of the triangle enclosed by the lines $y = x + 1$, $y = 2 - \frac{x}{3}$ and $x = 0$.

Answer(c) ..... [2]

(d) Find the equation of the line which passes through I and is perpendicular to the line $y = x + 1$.

Answer(d) ..... [3]

www.mymathscloud.com
My Maths Cloud

9 200 students measured the distance, d metres, they walked in 5 minutes.
The table shows the results.

Distance (d metres)	$0 \leqslant d < 200$	$200 \leqslant d < 300$	$300 \leqslant d < 350$	$350 \leqslant d < 400$	$400 \leqslant d < 500$
Frequency	13	19	83	70	15

(a) Calculate an estimate of the mean distance walked.

Answer(a) ..... m [2]

(b)

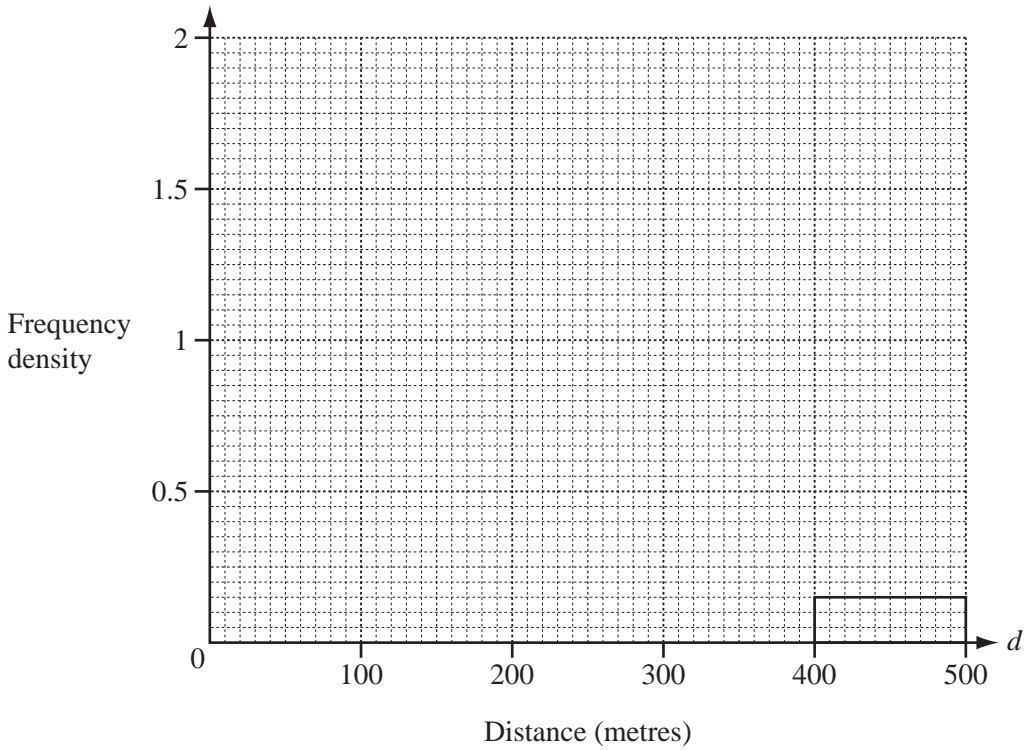

Complete the histogram below.
The bar for $400 \leqslant d < 500$ has already been drawn for you.

[4]

www.mymathscloud.com
My Maths Cloud

10 **(a)** Solve the equation $6 - 3x - x^2 = 0$.

Answer(a) $x =$ ..... or $x =$ ..... [3]

(b) Solve the inequality $6 - 3x - x^2 \leqslant 0$.

Answer(b) ..... [2]

www.mymathscloud.com
My Maths Cloud

11 $f(x) = 2x + 3$ $g(x) = x^2 + x + 2$

(a) Find f(g(2)).

Answer(a) ..... [2]

(b) Find g(f(x)) in its simplest form.

Answer(b) ..... [3]

(c) Find $f^{-1}(x)$.

Answer(c) ..... [2]

(d) **(i)** Find the value of f(f(1)).

Answer(d)(i) ..... [1]

(ii) Solve the equation f(f(x)) = f(x).

Answer(d)(ii) $x =$ ..... [2]

www.mymathscloud.com
My Maths Cloud

12

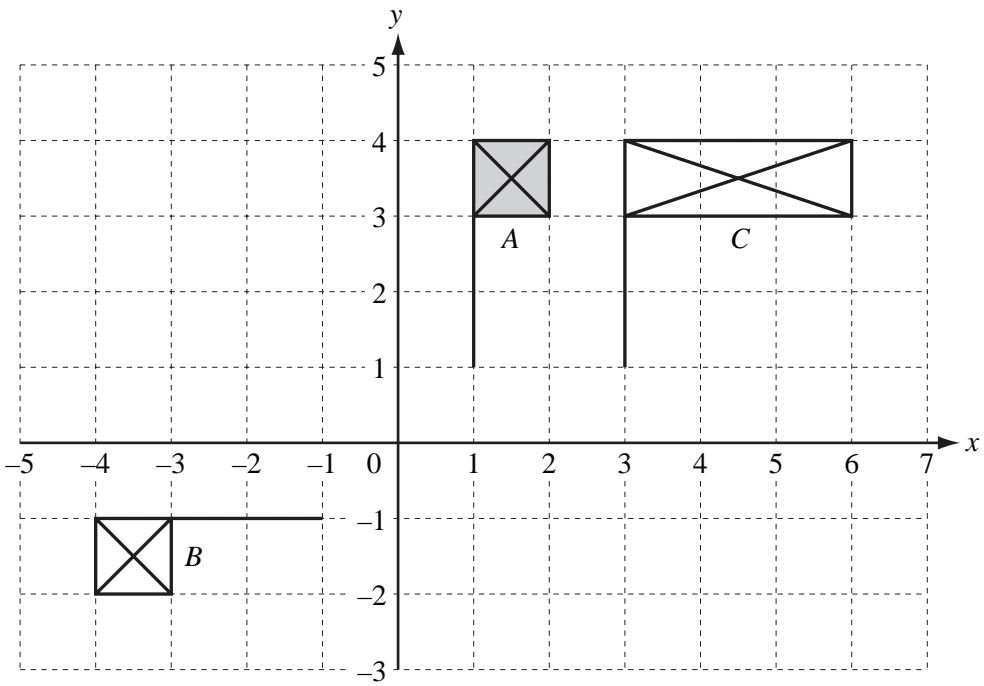

(a) Describe fully the **single** transformation that maps flag *A* onto

(i) flag *B*,

.....

..... [2]

(ii) flag *C*.

.....

..... [3]

(b) Draw the rotation of flag *A* through 90° clockwise about the point (1, – 1). [2]

www.mymathscloud.com
My Maths Cloud

13 Sara cycles 10 km at a speed of $(x + 3)$ km/h.
She then cycles a further 4 km at a speed of x km/h.
The total time taken is 1 hour.

(a) **(i)** Write down an expression in x for the time Sara takes to cycle the first 10 km.

Answer(a)(i) ..... hours [1]

(ii) Show that $x^2 - 11x - 12 = 0$.

[3]

(b) Factorise $x^2 - 11x - 12$.

Answer(b) ..... [2]

(c) Find the number of minutes Sara takes to cycle the first 10 km.

Answer(c) ..... min [2]

www.mymathscloud.com
My Maths Cloud

14

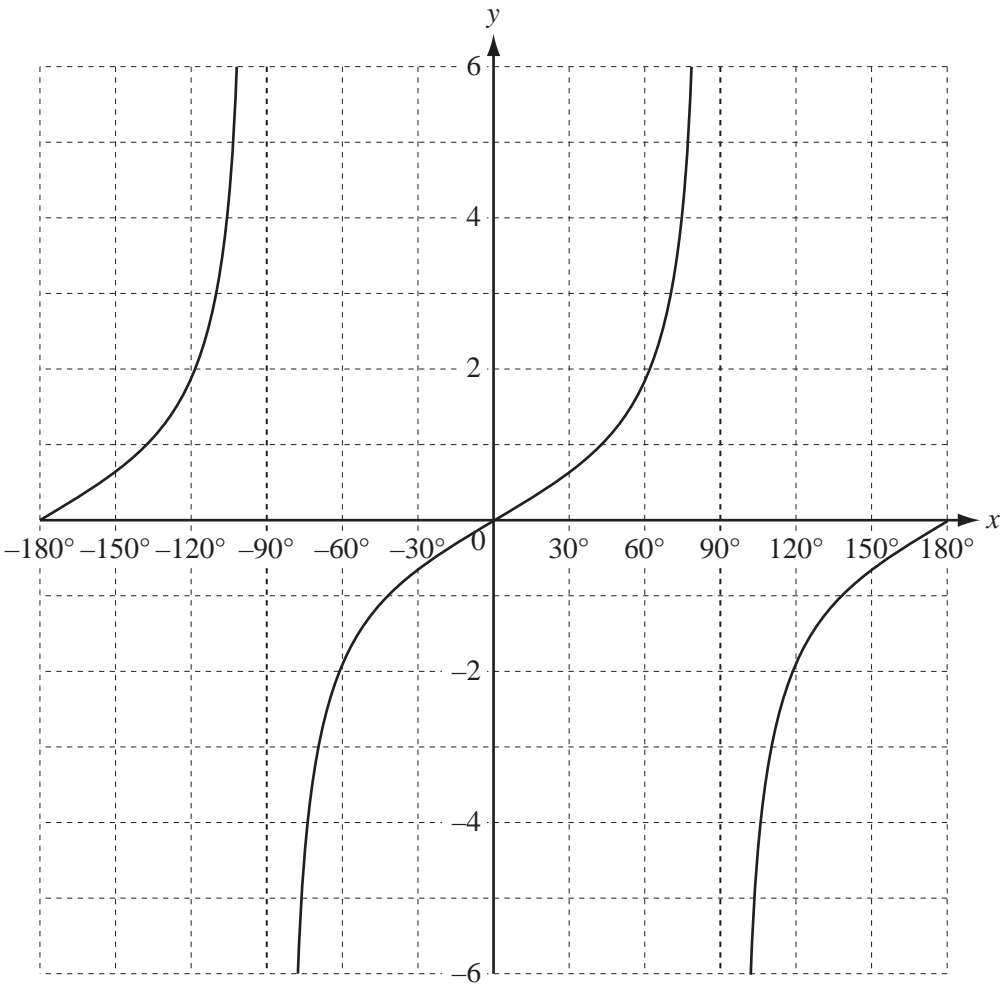

The diagram shows the graph of $y = \tan x$ for $-180° \leqslant x \leqslant 180°$.

(a) **(i)** On the diagram sketch the graph of $y = \tan(x - 60°)$ for $-180° \leqslant x \leqslant 180°$. [2]

(ii) Describe fully the **single** transformation that maps the graph of $y = \tan x$ onto the graph of $y = \tan(x - 60°)$.

.....

..... [2]

(b) Solve the equation $\tan x = \sqrt{3}$ for $-180° \leqslant x \leqslant 180°$.

Answer(b) ..... [2]

BLANK PAGE

www.mymathscloud.com
My Maths Cloud

Permission to reproduce items where third-party owned material protected by copyright is included has been sought and cleared where possible. Every reasonable effort has been made by the publisher (UCLES) to trace copyright holders, but if any items requiring clearance have unwittingly been included, the publisher will be pleased to make amends at the earliest possible opportunity.

University of Cambridge International Examinations is part of the Cambridge Assessment Group. Cambridge Assessment is the brand name of University of