www.mymathscloud.com
My Maths Cloud

Cambridge IGCSE

Cambridge International Examinations
Cambridge International General Certificate of Secondary Education

CANDIDATE NAME	

CENTRE NUMBER						CANDIDATE NUMBER					

CAMBRIDGE INTERNATIONAL MATHEMATICS **0607/53**

Paper 5 (Core) **May/June 2018**

1 hour

Candidates answer on the Question Paper.

Additional Materials: Graphics Calculator

READ THESE INSTRUCTIONS FIRST

Write your Centre number, candidate number and name on all the work you hand in.
Write in dark blue or black pen.
Do not use staples, paper clips, glue or correction fluid.
You may use an HB pencil for any diagrams or graphs.
DO **NOT** WRITE IN ANY BARCODES.

Answer **all** the questions.
You must show all relevant working to gain full marks for correct methods, including sketches.
In this paper you will also be assessed on your ability to provide full reasons and communicate your mathematics clearly and precisely.
At the end of the examination, fasten all your work securely together.
The total number of marks for this paper is 24.

This document consists of **7** printed pages and **1** blank page.

DC (LEG/SG) 153610/1
© UCLES 2018

CAMBRIDGE International Examinations

[Turn over

www.mymathscloud.com
My Maths Cloud

Answer **all** the questions.

INVESTIGATION **ESTIMATING π**

This investigation is about using relative frequency to estimate the value of π.

Area of rectangle = length × width. Area, A, of circle radius r is $A = \pi r^2$.

Lee draws circles on rectangular pieces of paper.
He drops grains of rice at random onto the pieces of paper.
He counts the number of grains of rice inside each circle.

1

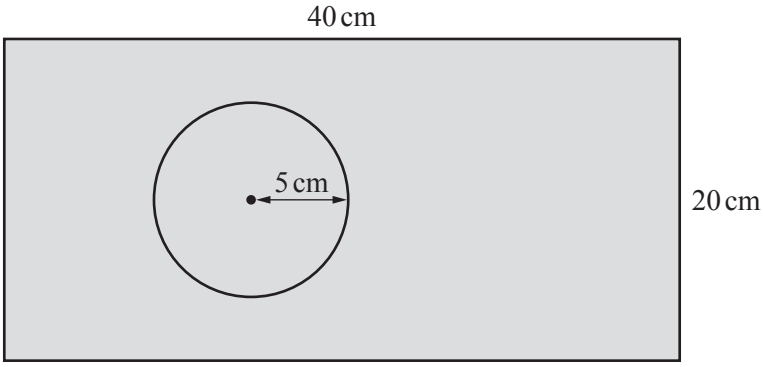

Lee draws a circle of radius 5 cm on a rectangular piece of paper measuring 40 cm by 20 cm.

NOT TO SCALE

(a) **(i)** Find the area of the rectangle.

.....

(ii) The probability, p, that a grain of rice lands **inside** the circle is

$$p = \frac{\text{area of circle}}{\text{area of rectangle}}.$$

The area of the circle is $25 \times \pi$.

Show that p is approximately 0.098 for this piece of paper.

(b)

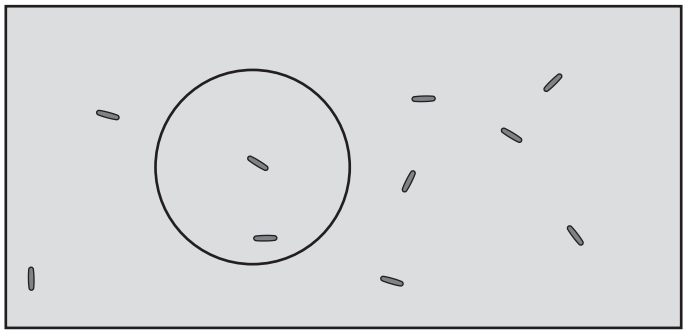

Lee drops 10 grains of rice at random onto the piece of paper.
The diagram shows the result.

NOT TO SCALE

Key: represents one grain of rice.

www.mymathscloud.com
My Maths Cloud

(i) How many of the grains of rice are inside the circle?

.....

(ii) The relative frequency that a grain of rice is inside the circle

$$= \frac{\text{number of grains of rice inside the circle}}{\text{total number of grains of rice dropped}}.$$

Find the relative frequency that a grain of rice is inside the circle.

.....

(c)

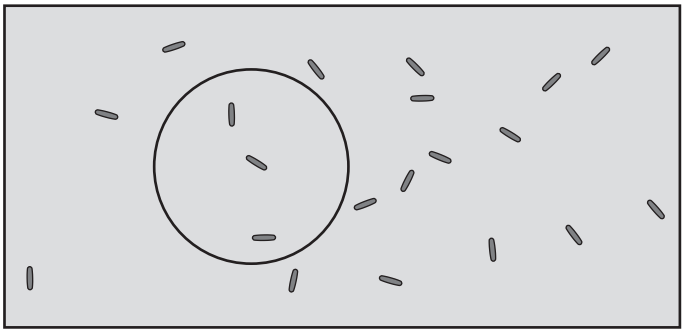

Lee drops 10 more grains of rice at random onto the piece of paper.

NOT TO SCALE

Show that the relative frequency that a grain of rice is inside the circle is 0.15 .

(d) The relative frequency that a grain of rice is inside the circle gives an estimate for the probability, p.

The area of the circle is $25 \times \pi$.

Use $\dfrac{\text{area of circle}}{\text{area of rectangle}} = 0.15$ to show that an estimate for π is 4.8 .

www.mymathscloud.com
My Maths Cloud

2

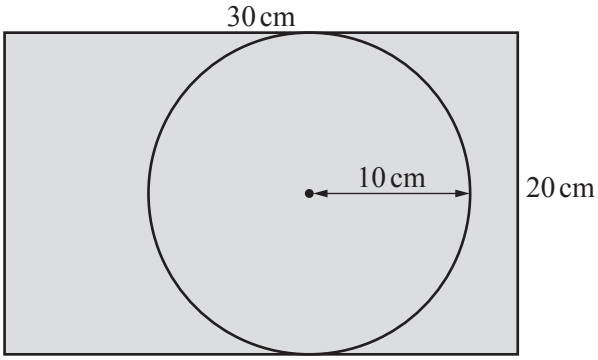

Lee draws a circle of radius 10 cm on a rectangular piece of paper measuring 30 cm by 20 cm.

NOT TO SCALE

(a) Complete this statement with a number.

Area of circle = ... × π

(b) Lee drops 10 grains of rice at random onto the piece of paper.

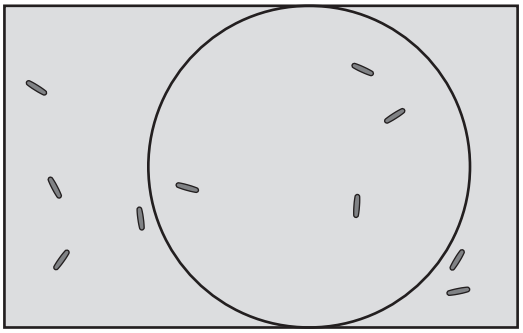

Diagram A shows the result.

A

NOT TO SCALE

Lee removes the 10 grains of rice and drops another 10 grains of rice at random onto the piece of paper.

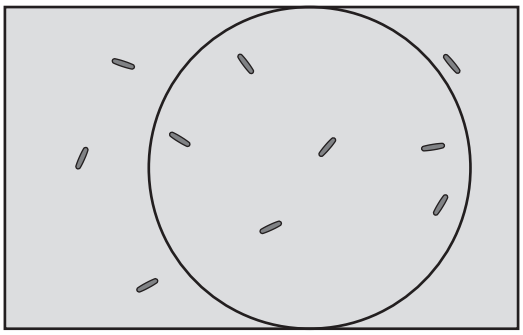

Diagram B shows the result.

B

NOT TO SCALE

www.mymathscloud.com
My Maths Cloud

(i) Complete the table.

	A	B	Combined results for all 20 grains of rice
Number of grains of rice inside circle			
Relative frequency			$\frac{10}{20}$

(ii) Use the formula

$$\frac{\text{area of circle}}{\text{area of rectangle}} = \text{relative frequency}$$

to estimate π using the combined results for all 20 grains of rice.

$\pi =$ .....

www.mymathscloud.com
My Maths Cloud

3

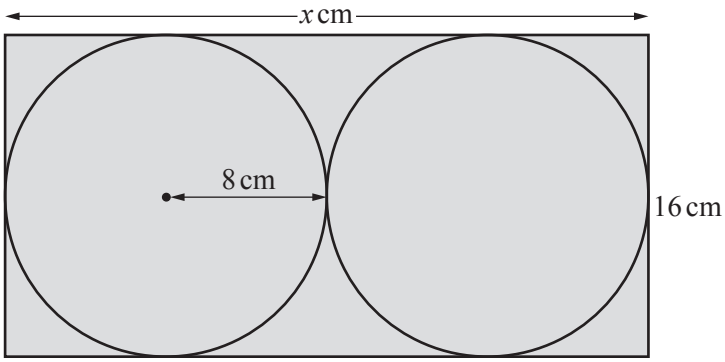

Lee draws two circles on a different rectangular piece of paper.
The circles touch the edges of the piece of paper and touch each other.

(a) **(i)** Find the value of x.

.....

(ii) Complete this statement with a number.

Total area of the two circles = ... × π

(b) Lee drops 50 grains of rice at random onto the piece of paper.
He removes the 50 grains of rice and drops another 50 grains of rice at random onto the piece of paper.
The table shows his results.

	First 50	Second 50	Combined results for all 100 grains of rice
Number of grains of rice inside circle	36	43	
Relative frequency			

Complete the table.

(c) Use the formula $\dfrac{\text{total area of circles}}{\text{area of rectangle}}$ = relative frequency to estimate π.

π = ...

(d) Give **one** reason why the estimate for π in **question 3(c)** is more accurate than the estimate for π in **question 2(b)(ii)**.

.....

www.mymathscloud.com
My Maths Cloud

4

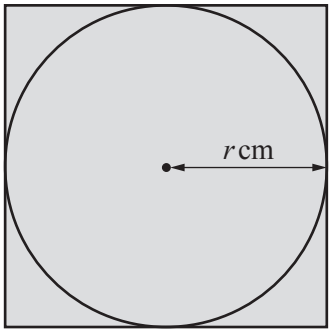

Lee draws one circle of radius r cm on a different piece of paper.
The circle touches all four edges of the paper.

(a) Lee drops 500 grains of rice at random onto the piece of paper.
He removes the 500 grains of rice and drops another 500 grains of rice at random onto the piece of paper.
The combined number of grains of rice inside the circle is 785.

Use the formula $\dfrac{\text{area of circle}}{\text{area of rectangle}} = \text{relative frequency}$ to estimate π.

$\pi =$ .....

(b) Complete this sentence with a single number.

To estimate the value of π when the circle touches all four edges of the paper, multiply

the relative frequency by .....

(c) Lee drops n grains of rice at random onto the piece of paper.
He removes the n grains of rice and drops another n grains of rice at random onto the piece of paper.
The combined number of grains of rice inside the circle is k.

Show that $\dfrac{2k}{n}$ is an estimate for π.

BLANK PAGE

www.mymathscloud.com
My Maths Cloud

Permission to reproduce items where third-party owned material protected by copyright is included has been sought and cleared where possible. Every reasonable effort has been made by the publisher (UCLES) to trace copyright holders, but if any items requiring clearance have unwittingly been included, the publisher will be pleased to make amends at the earliest possible opportunity.

To avoid the issue of disclosure of answer-related information to candidates, all copyright acknowledgements are reproduced online in the Cambridge International Examinations Copyright Acknowledgements Booklet. This is produced for each series of examinations and is freely available to download at www.cie.org.uk after the live examination series.

Cambridge International Examinations is part of the Cambridge Assessment Group. Cambridge Assessment is the brand name of University of Cambridge Local Examinations Syndicate (UCLES), which is itself a department of the University of Cambridge.

© UCLES 2018