www.mymathscloud.com
My Maths Cloud

Cambridge IGCSE

Cambridge International Examinations
Cambridge International General Certificate of Secondary Education

CANDIDATE NAME	

CENTRE NUMBER						CANDIDATE NUMBER				

6664898167

MATHEMATICS **0580/42**

Paper 4 (Extended) **October/November 2015**

2 hours 30 minutes

Candidates answer on the Question Paper.

Additional Materials: Electronic calculator
Tracing paper (optional)
Geometrical instruments

READ THESE INSTRUCTIONS FIRST

Write your Centre number, candidate number and name on all the work you hand in.
Write in dark blue or black pen.
You may use an HB pencil for any diagrams or graphs.
Do not use staples, paper clips, glue or correction fluid.
DO **NOT** WRITE IN ANY BARCODES.

Answer **all** questions.
If working is needed for any question it must be shown below that question.
Electronic calculators should be used.
If the degree of accuracy is not specified in the question, and if the answer is not exact, give the answer to three significant figures. Give answers in degrees to one decimal place.
For π, use either your calculator value or 3.142.

At the end of the examination, fasten all your work securely together.
The number of marks is given in brackets [ ] at the end of each question or part question.
The total of the marks for this paper is 130.

The syllabus is approved for use in England, Wales and Northern Ireland as a Cambridge International Level 1/Level 2 Certificate.

This document consists of **16** printed pages.

DC (NH/SW) 106111/2
© UCLES 2015

CAMBRIDGE International Examinations

[Turn over

www.mymathscloud.com
My Maths Cloud

1 A film company uses 512 actors in a film.
The actors are in the ratio men : women : children = 7 : 11 : 14.

(a) **(i)** Show that there are 224 children in the film.

Answer(a)(i)

[2]

(ii) Find the number of men in the film.

Answer(a)(ii) ..... [1]

(b) Every working day, each child is given $1 to spend.
Each child works for 45 days.

Calculate the total amount that the film company gives the children to spend.
Give your answer correct to the nearest $100.

Answer(b) $..... [2]

(c) The children have lessons every day in groups of no more than 12.

Calculate the smallest possible number of groups.

Answer(c) ..... [2]

(d) The film costs four million and ninety three thousand dollars to make.

(i) Write this number in figures.

Answer(d)(i) ..... [1]

(ii) Write your answer to **part (d)(i)** in standard form.

Answer(d)(ii) ..... [1]

(e) A DVD copy of the film costs $2.75 to make.
The selling price is $8.20 .

Calculate the percentage profit.

Answer(e) .....% [3]

www.mymathscloud.com
My Maths Cloud

2 The table shows some values for $y = x^3 - 3x + 2$.

x	–2	–1.5	–1	–0.5	0	0.5	1	1.5	2
y		3.125		3.375	2		0		4

(a) Complete the table of values. [4]

(b)

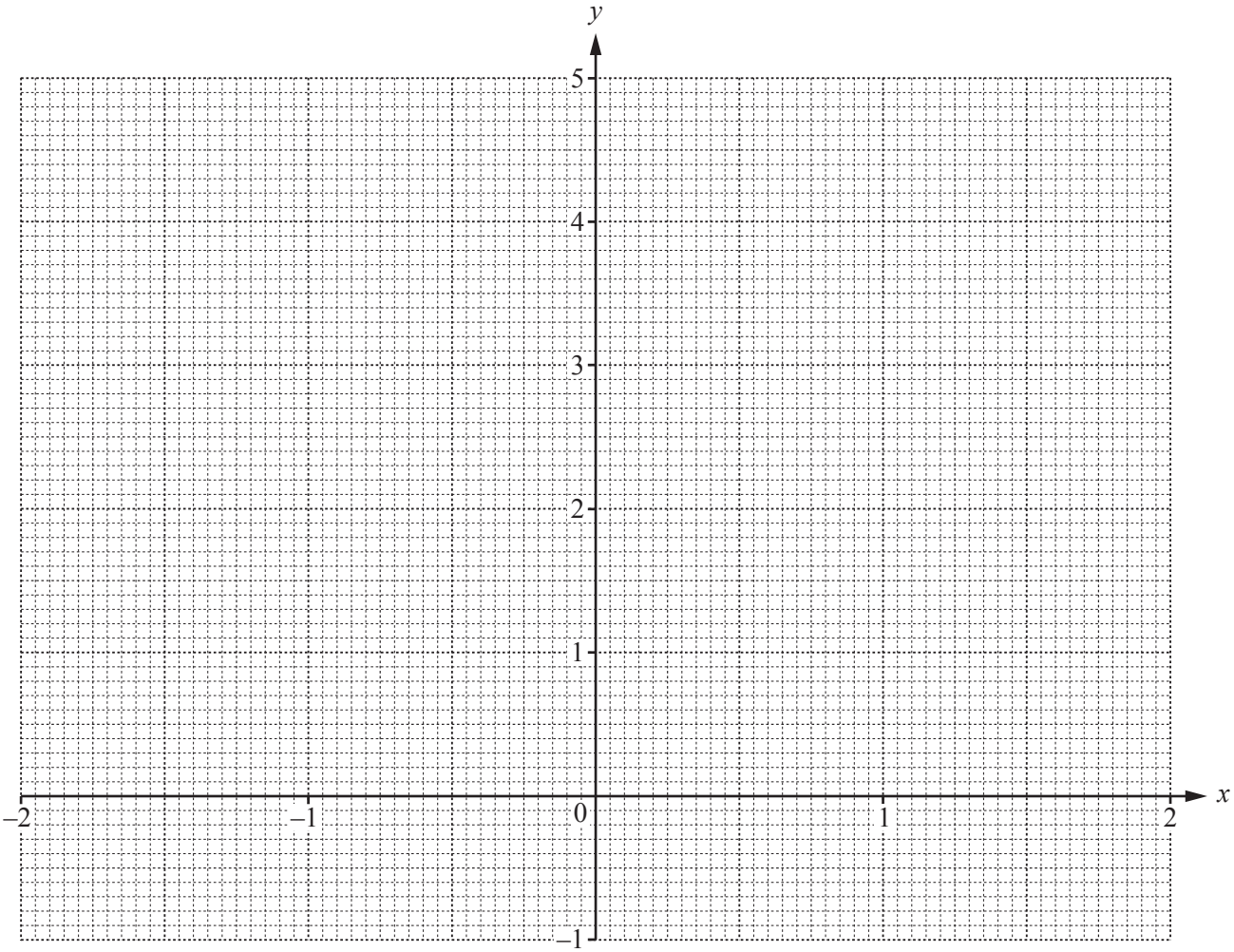

On the grid, draw the graph of $y = x^3 - 3x + 2$ for $-2 \leqslant x \leqslant 2$.

[4]

(c) By drawing a suitable line, solve the equation $x^3 - 3x + 2 = x + 1$ for $-2 \leqslant x \leqslant 2$.

Answer(c) $x =$ ..... or $x =$ ..... [3]

(d) By drawing a suitable tangent, find an estimate of the gradient of the curve at the point where $x = -1.5$.

Answer(d) ..... [3]

www.mymathscloud.com
My Maths Cloud

3 Leo measured the rainfall each day, in millimetres, for 120 days.
The cumulative frequency table shows the results.

Rainfall (r mm)	$r \leqslant 20$	$r \leqslant 25$	$r \leqslant 35$	$r \leqslant 40$	$r \leqslant 60$	$r \leqslant 70$
Cumulative frequency	5	13	72	90	117	120

(a)

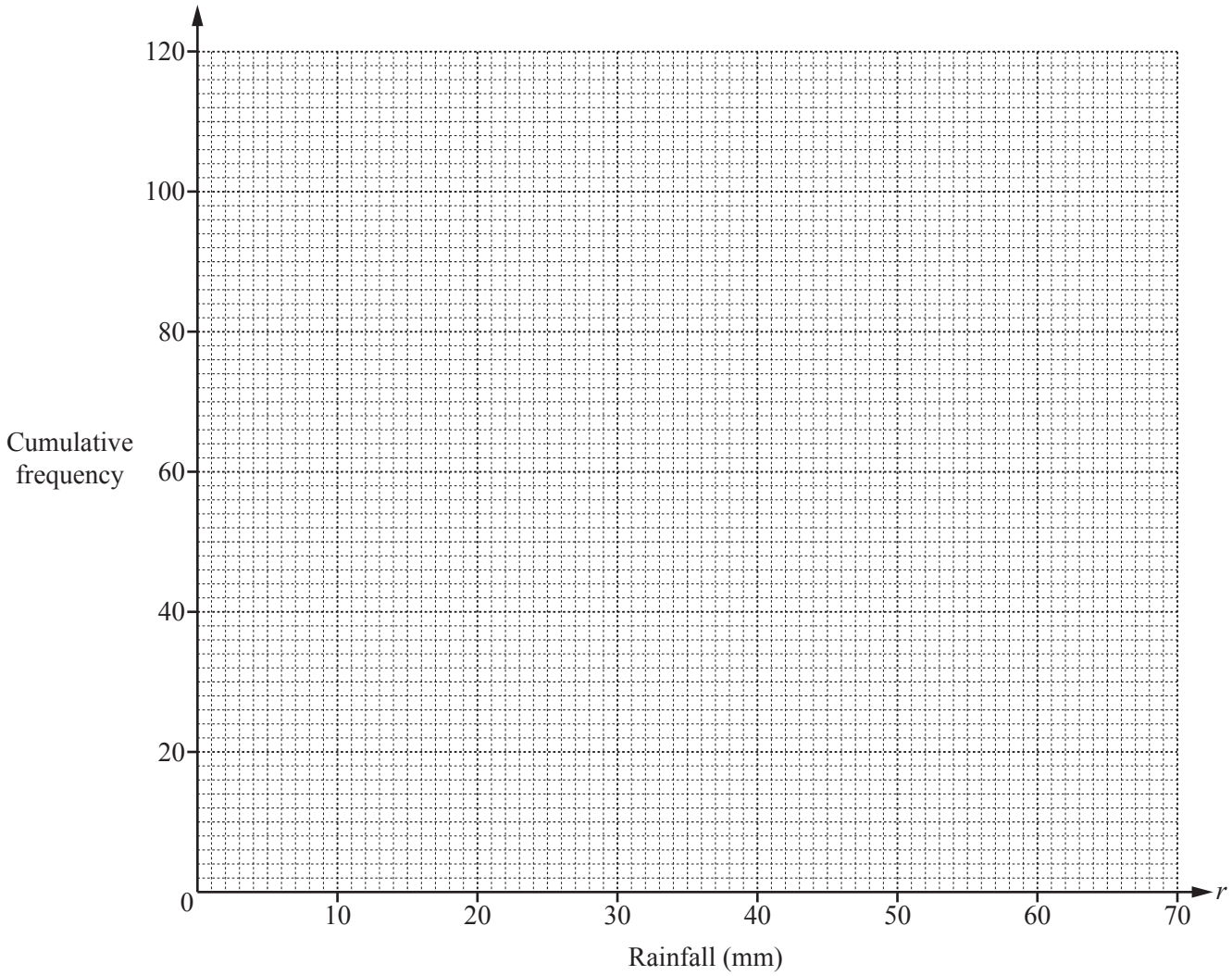

On the grid below, draw a cumulative frequency diagram to show these results.

[3]

(b) **(i)** Find the median.

Answer(b)(i) ..... mm [1]

(ii) Use your diagram to find the number of days when the rainfall was more than 50 mm.

Answer(b)(ii) ..... [2]

www.mymathscloud.com
My Maths Cloud

(c) Use the information in the cumulative frequency table to complete the frequency table below.

Rainfall (r mm)	$0 < r \leqslant 20$	$20 < r \leqslant 25$	$25 < r \leqslant 35$	$35 < r \leqslant 40$	$40 < r \leqslant 60$	$60 < r \leqslant 70$
Frequency	5		59			3

[2]

(d) Use your frequency table to calculate an estimate of the mean.
You must show all your working.

Answer(d) .....mm [4]

(e) In a histogram drawn to show the information in the table in **part (c)**, the frequency density for the interval $25 < r \leqslant 35$ is 5.9 .

Calculate the frequency density for the intervals $20 < r \leqslant 25$, $40 < r \leqslant 60$ and $60 < r \leqslant 70$.

Answer(e) $20 < r \leqslant 25$ .....

$40 < r \leqslant 60$ .....

$60 < r \leqslant 70$ ..... [4]

www.mymathscloud.com
My Maths Cloud

4

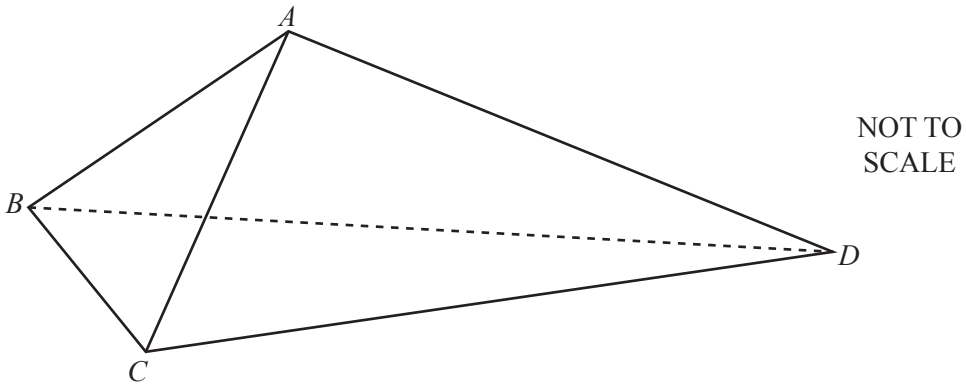

The diagram shows a tent *ABCD*.
The front of the tent is an isosceles triangle *ABC*, with *AB* = *AC*.
The sides of the tent are congruent triangles *ABD* and *ACD*.

(a) *BC* = 1.2 m and angle *ABC* = 68°.

Find *AC*.

Answer(a) *AC* = ... m [3]

(b) *CD* = 2.3 m and *AD* = 1.9 m.

Find angle *ADC*.

Answer(b) Angle *ADC* = ... [4]

www.mymathscloud.com
My Maths Cloud

(c) The floor of the tent, triangle BCD, is also an isosceles triangle with $BD = CD$.

Calculate the area of the floor of the tent.

Answer(c) .....m^2 [4]

(d) When the tent is on horizontal ground, A is a vertical distance 1.25 m above the ground.

Calculate the angle between AD and the ground.

Answer(d) ..... [3]

www.mymathscloud.com
My Maths Cloud

5

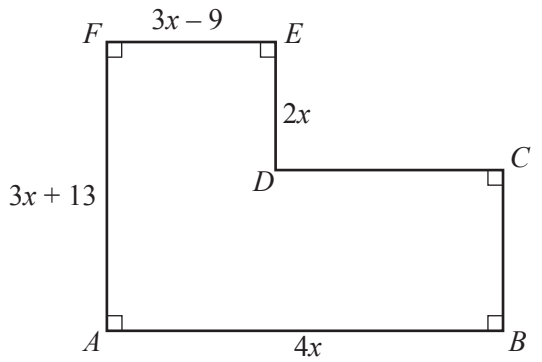

(a) The area of shape *ABCDEF* is $24\,\text{cm}^2$.
All lengths are in centimetres.

NOT TO SCALE

(i) Show that $5x^2 + 17x - 12 = 0$.

Answer(a)(i)

[3]

(ii) Solve, by factorising, the equation $5x^2 + 17x - 12 = 0$.
You must show all your working.

Answer(a)(ii) x = ... or x = ... [3]

www.mymathscloud.com
My Maths Cloud

(b) Solve the simultaneous equations.
You must show all your working.

$$3x - 2y = 23$$
$$-4x - y = -5$$

Answer(b) $x =$ .....

$y =$ ..... [3]

(c) Solve the equation.

$$\frac{2(t+3)}{t} - \frac{t}{t+3} = 1$$

Answer(c) $t =$ ..... [5]

www.mymathscloud.com
My Maths Cloud

6

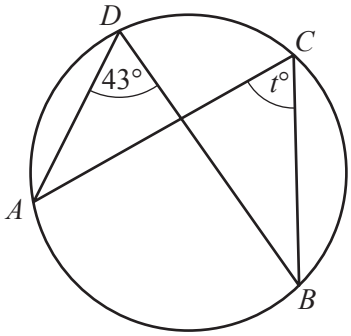

(a) **(i)** A, B, C and D lie on the circumference of the circle.

NOT TO SCALE

Find the value of t.

Answer(a)(i) t = ... [1]

(ii)

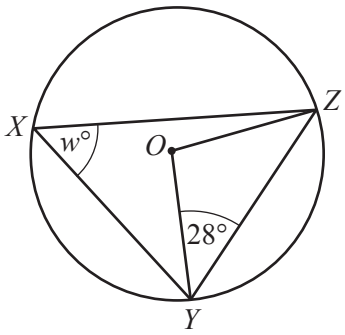

X, Y and Z lie on the circumference of the circle, centre O.

NOT TO SCALE

Find the value of w, giving reasons for your answer.

Answer(a)(ii) w = ... because .....

.....

..... [3]

www.mymathscloud.com
My Maths Cloud

(iii)

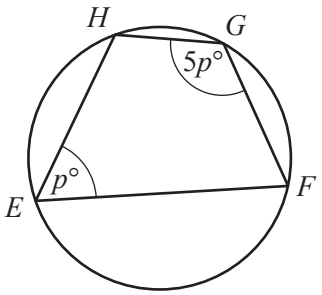

E, F, G and H lie on the circumference of the circle.

NOT TO SCALE

Find the value of p, giving a reason for your answer.

Answer(a)(iii) p = ... because .....

..... [3]

(b)

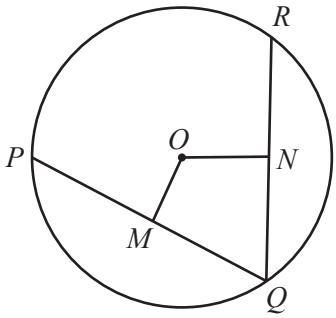

NOT TO SCALE

The diagram shows a circle, centre O.
PQ and QR are chords.
OM is the perpendicular from O to PQ.

(i) Complete the statement.

$PM : PQ$ = ... : ..... [1]

(ii) ON is the perpendicular from O to QR and $PQ = QR$.

Complete the statements to show that triangle OMQ is congruent to triangle ONQ.

..... is a common side.

..... = ... because M is the midpoint of PQ and N is the midpoint of RQ.

..... = ... because equal chords are equidistant from .....

[4]

www.mymathscloud.com
My Maths Cloud

7

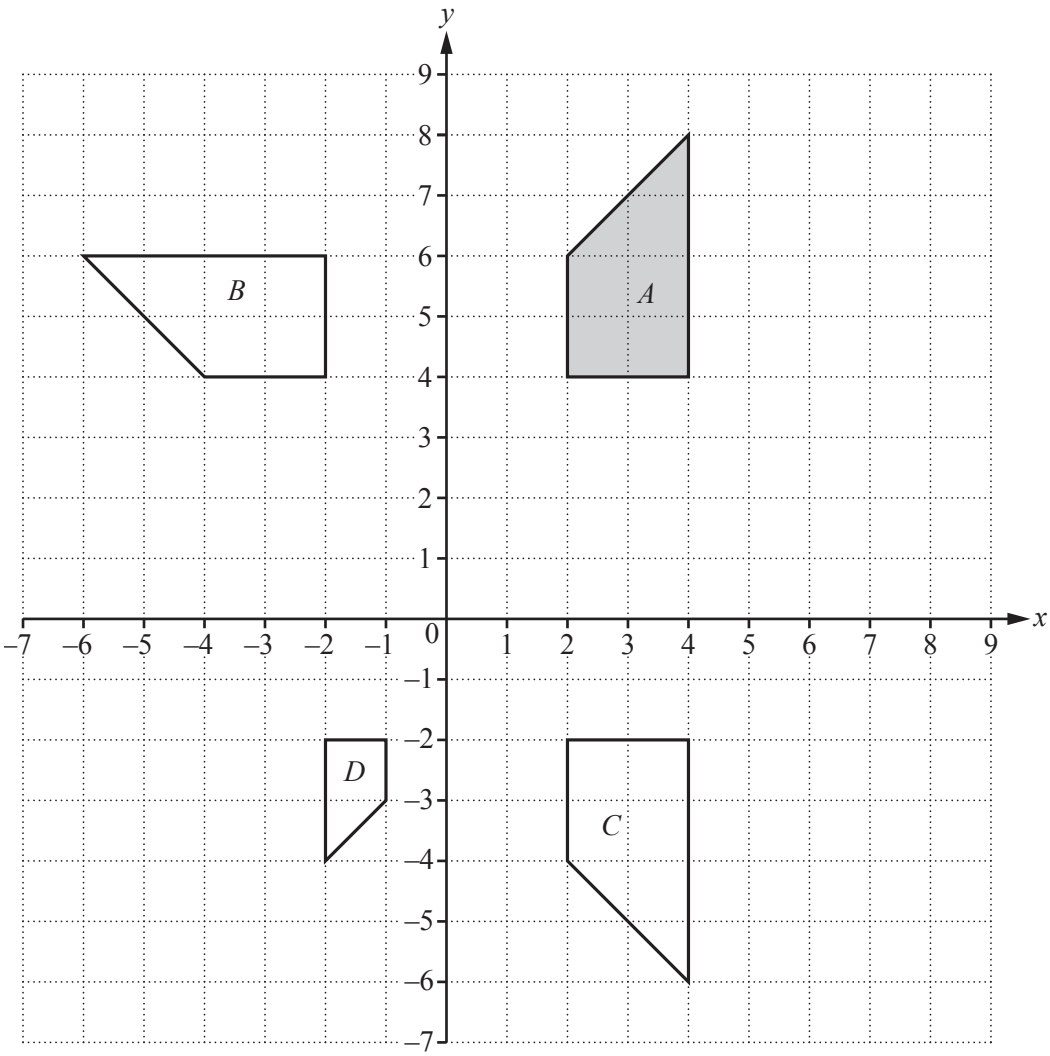

(a) Describe fully the **single** transformation that maps

(i) shape *A* onto shape *B*,

Answer(a)(i) .....

..... [3]

(ii) shape *A* onto shape *C*,

Answer(a)(ii) .....

..... [2]

(iii) shape *A* onto shape *D*.

Answer(a)(iii) .....

..... [3]

www.mymathscloud.com
My Maths Cloud

(b) Find the 2 × 2 matrix that represents the transformation in **part (a)(iii)**.

Answer(b) $\begin{pmatrix} & \\ & \end{pmatrix}$ [2]

(c) On the grid, draw the image of shape *A* after a translation by the vector $\begin{pmatrix} 2 \\ -3 \end{pmatrix}$. [2]

(d) Describe fully the **single** transformation represented by the matrix $\begin{pmatrix} 0 & 1 \\ 1 & 0 \end{pmatrix}$.

Answer(d) .....

..... [2]

www.mymathscloud.com
My Maths Cloud

8 A line AB joins the points A (3, 4) and B (5, 8).

(a) Write down the co-ordinates of the midpoint of the line AB.

Answer(a) (..... , ...) [2]

(b) Calculate the distance AB.

Answer(b) AB = ... [3]

(c) Find the equation of the line AB.

Answer(c) ..... [3]

(d) A line perpendicular to AB passes through the origin and through the point (6, r).

Find the value of r.

Answer(d) r = ... [3]

www.mymathscloud.com
My Maths Cloud

9 $f(x) = 2x + 5$ $g(x) = 2^x$ $h(x) = 7 - 3x$

(a) Find

(i) f(3),

Answer(a)(i) ..... [1]

(ii) gg(3).

Answer(a)(ii) ..... [2]

(b) Find $f^{-1}(x)$.

Answer(b) $f^{-1}(x) =$ ..... [2]

(c) Find fh(x), giving your answer in its simplest form.

Answer(c) ..... [2]

(d) Find the integer values of x which satisfy this inequality.

$$1 < f(x) \leqslant 9$$

Answer(d) ..... [3]

Question 10 is printed on the next page.

www.mymathscloud.com
My Maths Cloud

10 The table shows the first five terms of sequences A, B and C.

Sequence	1st term	2nd term	3rd term	4th term	5th term	6th term
A	3	4	5	6	7	
B	0	1	4	9	16	
C	–3	–3	–1	3	9	

(a) Complete the table for the 6th term of each sequence. [2]

(b) Write down the nth term of sequence A.

Answer(b) ..... [1]

(c) **(i)** Find the nth term of sequence B.

Answer(c)(i) ..... [2]

(ii) Find the value of n when the nth term of sequence B is 8281.

Answer(c)(ii) $n =$ ..... [2]

(d) **(i)** Find the nth term of sequence C in its simplest form.

Answer(d)(i) ..... [2]

(ii) Find the 8th term of sequence C.

Answer(d)(ii) ..... [1]

(e) The nth term of another sequence D is $\left(-\frac{1}{2}\right)^{n-1}$.

Complete the table for the first four terms of sequence D.

Sequence	1st term	2nd term	3rd term	4th term
D				

[3]

Permission to reproduce items where third-party owned material protected by copyright is included has been sought and cleared where possible. Every reasonable effort has been made by the publisher (UCLES) to trace copyright holders, but if any items requiring clearance have unwittingly been included, the publisher will be pleased to make amends at the earliest possible opportunity.

To avoid the issue of disclosure of answer-related information to candidates, all copyright acknowledgements are reproduced online in the Cambridge International Examinations Copyright Acknowledgements Booklet. This is produced for each series of examinations and is freely available to download at www.cie.org.uk after the live examination series.

Cambridge International Examinations is part of the Cambridge Assessment Group. Cambridge Assessment is the brand name of University of Cambridge Local Examinations Syndicate (UCLES), which is itself a department of the University of Cambridge.

© UCLES 2015