www.mymathscloud.com
My Maths Cloud

Cambridge IGCSE

Cambridge International Examinations
Cambridge International General Certificate of Secondary Education

CANDIDATE NAME	

CENTRE NUMBER						CANDIDATE NUMBER				

MATHEMATICS **0580/23**

Paper 2 (Extended) **October/November 2015**

1 hour 30 minutes

Candidates answer on the Question Paper.

Additional Materials: Electronic calculator
Tracing paper (optional)
Geometrical instruments

READ THESE INSTRUCTIONS FIRST

Write your Centre number, candidate number and name on all the work you hand in.
Write in dark blue or black pen.
You may use an HB pencil for any diagrams or graphs.
Do not use staples, paper clips, glue or correction fluid.
DO **NOT** WRITE IN ANY BARCODES.

Answer **all** questions.
If working is needed for any question it must be shown below that question.
Electronic calculators should be used.
If the degree of accuracy is not specified in the question, and if the answer is not exact, give the answer to three significant figures. Give answers in degrees to one decimal place.
For π, use either your calculator value or 3.142.

At the end of the examination, fasten all your work securely together.
The number of marks is given in brackets [ ] at the end of each question or part question.
The total of the marks for this paper is 70.

The syllabus is approved for use in England, Wales and Northern Ireland as a Cambridge International Level 1/Level 2 Certificate.

This document consists of **12** printed pages.

DC (LEG/FD) 103724/1
© UCLES 2015

CAMBRIDGE International Examinations

[Turn over

www.mymathscloud.com
My Maths Cloud

1 Write 168.9 correct to 2 significant figures.

Answer ..... [1]

---

2 Calculate $\dfrac{2.07 - 1.89}{5.71 - 3.92}$.

Answer ..... [1]

---

3 Write 1.7×10^{-4} as an ordinary number.

Answer ..... [1]

---

4 The probability that it will rain on any day is $\frac{1}{5}$.

Calculate an estimate of the number of days it will rain in a month with 30 days.

Answer ..... [1]

---

5 11 12 13 14 15 16

From the list of numbers, write down

(a) the factors of 60,

Answer(a) ..... [1]

(b) the prime numbers.

Answer(b) ..... [1]

---

6 Simplify.

$$1 - 2u + u + 4$$

Answer ..... [2]

---

7 Factorise completely.

$$2x - 4x^2$$

Answer ..... [2]

---

www.mymathscloud.com
My Maths Cloud

8 Find the sum of the interior angles of a 25-sided polygon.

Answer ..... [2]

9

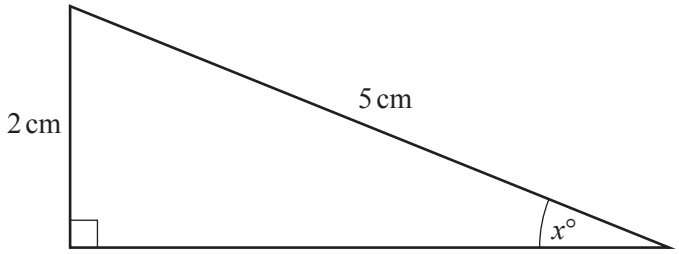

NOT TO SCALE

Calculate the value of x.

Answer x = ... [2]

---

10 Find the value of

(a) $(\sqrt{5})^8$,

Answer(a) ..... [1]

(b) $\left(\frac{1}{27}\right)^{-\frac{2}{3}}$.

Answer(b) ..... [1]

---

www.mymathscloud.com
My Maths Cloud

11 Write the following as single fractions.

(a) $x + \frac{x}{2}$

Answer(a) ..... [1]

(b) $x + \frac{2}{x}$

Answer(b) ..... [1]

12

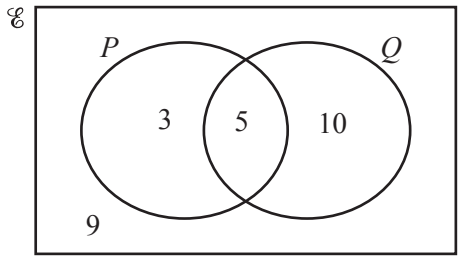

The Venn diagram shows the number of elements in each set.

(a) Find $\mathrm{n}(P' \cap Q)$.

Answer(a) ..... [1]

(b) Complete the statement $\mathrm{n}(\ldots\ldots\ldots\ldots\ldots\ldots\ldots\ldots) = 17$. [1]

---

13 $\mathbf{M} = \begin{pmatrix} 7 & u \\ 2 & 3 \end{pmatrix}$ and $|\mathbf{M}| = 1$.

Find the value of u.

Answer u = ... [2]

---

www.mymathscloud.com
My Maths Cloud

14 Two containers are mathematically similar.
Their volumes are $54\,\text{cm}^3$ and $128\,\text{cm}^3$.
The height of the smaller container is 4.5 cm.

Calculate the height of the larger container.

Answer ..... cm [3]

---

15 Work out $\frac{2}{3} + \frac{1}{6} - \frac{1}{4}$, giving your answer as a fraction in its lowest terms.

Do not use a calculator and show all the steps of your working.

Answer ..... [3]

---

16 Make a the subject of the formula $s = ut + \frac{1}{2}at^2$.

Answer $a =$ ..... [3]

---

www.mymathscloud.com
My Maths Cloud

17 Simplify.

$$\left(\frac{x^{64}}{16y^{16}}\right)^{\frac{1}{4}}$$

Answer ..... [3]

18

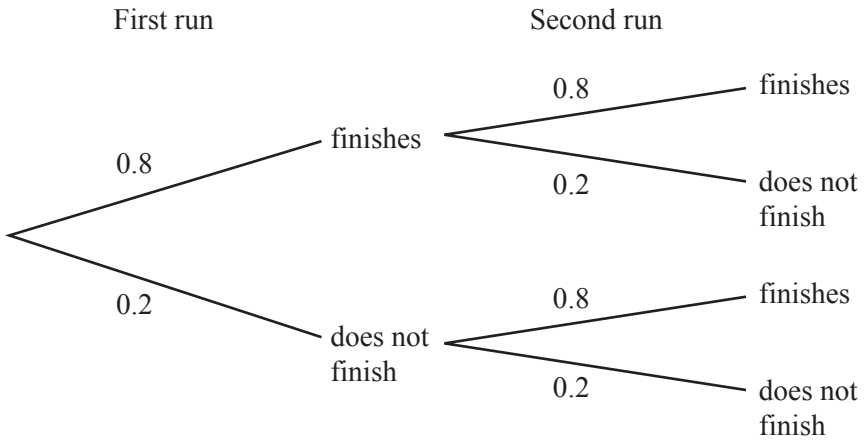

Samira takes part in two charity runs.
The probability that she finishes each run is 0.8 .

Find the probability that Samira finishes at least one run.

Answer ..... [3]

---

www.mymathscloud.com
My Maths Cloud

19 y is inversely proportional to $(x + 2)^2$.
When $x = 1$, $y = 2$.

Find y in terms of x.

Answer $y =$ ..... [2]

---

20 The volume of a cuboid is 878 cm^3, correct to the nearest cubic centimetre.
The length of the base of the cuboid is 7 cm, correct to the nearest centimetre.
The width of the base of the cuboid is 6 cm, correct to the nearest centimetre.

Calculate the lower bound for the height of the cuboid.

Answer ..... cm [3]

---

www.mymathscloud.com
My Maths Cloud

21 Solve the equation $3x^2 + 4x - 5 = 0$.
Show all your working and give your answers correct to 2 decimal places.

Answer $x =$ ..... or $x =$ ..... [4]

---

22 Simplify.

$$\frac{4 + 10w}{8 - 50w^2}$$

Answer ..... [4]

---

www.mymathscloud.com
My Maths Cloud

23

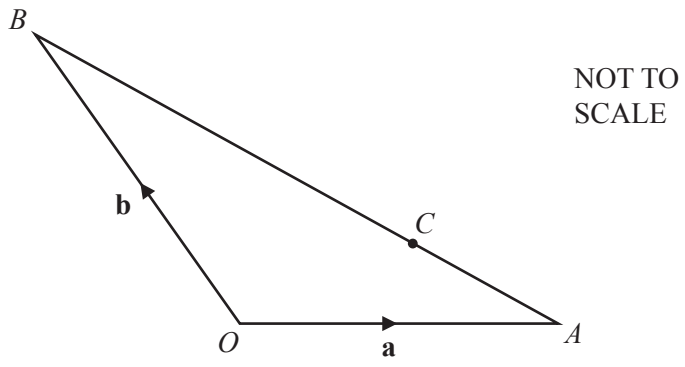

In the diagram, O is the origin, $\overrightarrow{OA} = \mathbf{a}$ and $\overrightarrow{OB} = \mathbf{b}$.
C is on the line AB so that $AC : CB = 1 : 2$.

Find, in terms of **a** and **b**, in its simplest form,

(a) $\overrightarrow{AC}$,

Answer(a) $\overrightarrow{AC}$ = ... [2]

(b) the position vector of C.

Answer(b) ..... [2]

www.mymathscloud.com
My Maths Cloud

24

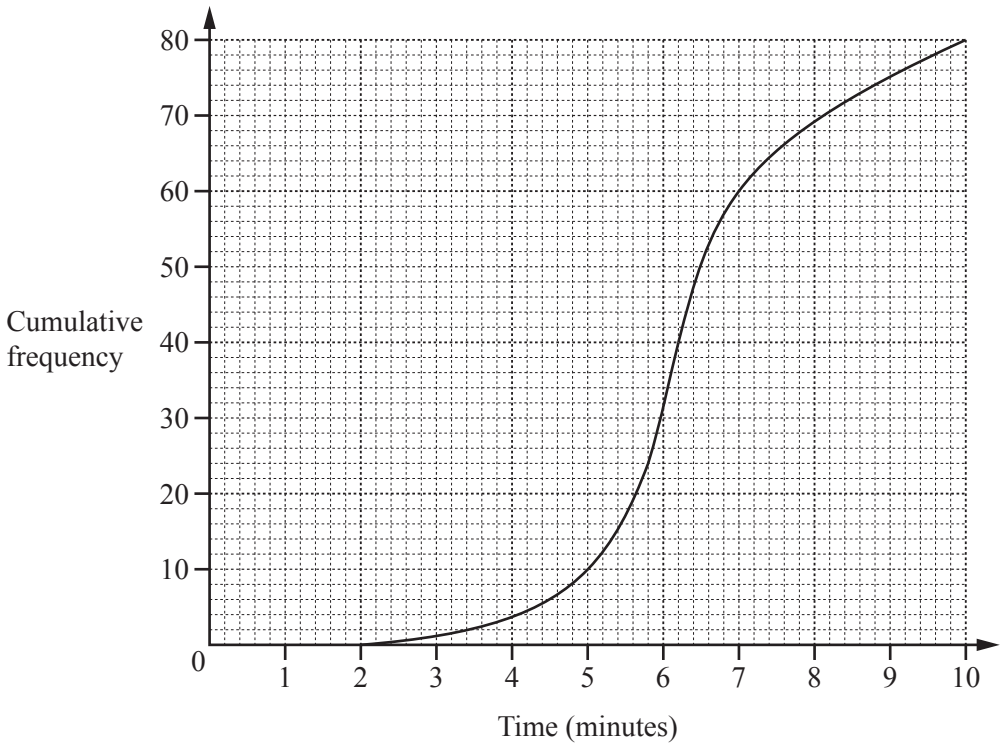

The cumulative frequency diagram shows information about the times, in minutes, taken by 80 students to complete a short test.

Find

(a) the median,

Answer(a) ..... min [1]

(b) the 30th percentile,

Answer(b) ..... min [2]

(c) the number of students taking more than 5 minutes.

Answer(c) ..... [2]

www.mymathscloud.com
My Maths Cloud

25

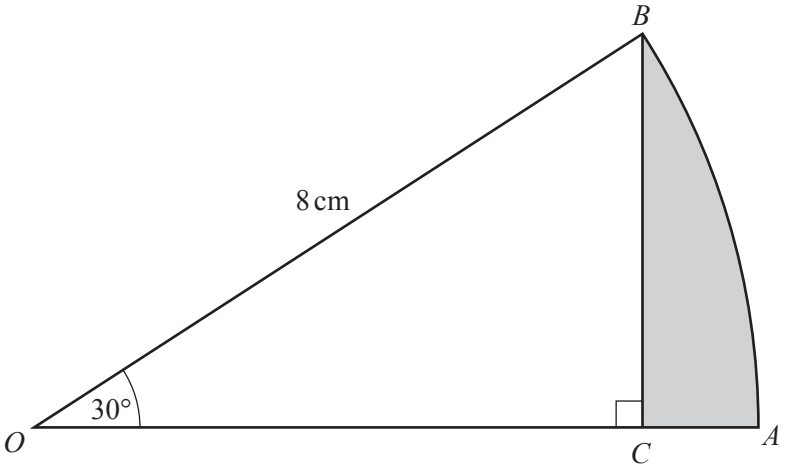

NOT TO SCALE

OAB is the sector of a circle, centre *O*, with radius 8 cm and sector angle 30°.
BC is perpendicular to *OA*.

Calculate the area of the region shaded on the diagram.

Answer ..... cm^2 [5]

Question 26 is printed on the next page.

www.mymathscloud.com
My Maths Cloud

26

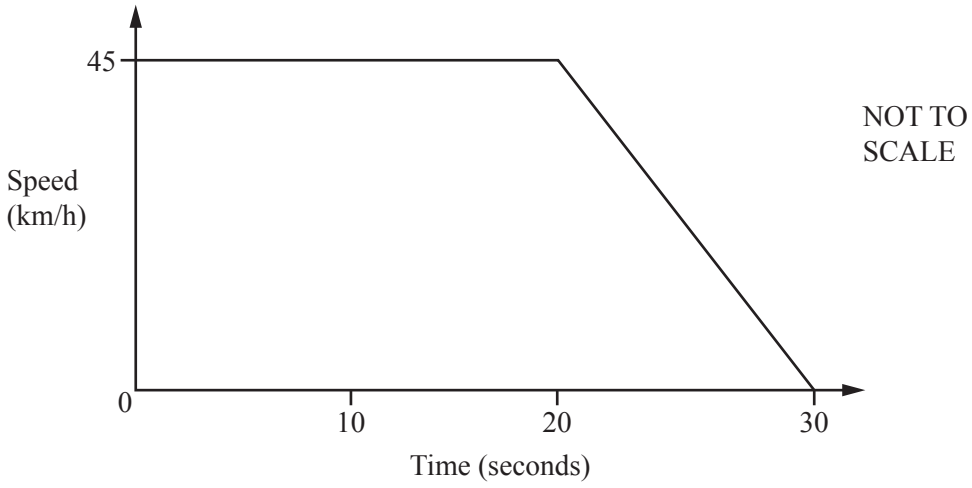

The diagram shows the speed-time graph of a car.
The car travels at 45 km/h for 20 seconds.
The car then decelerates for 10 seconds until it stops.

(a) Change 45 km/h into m/s.

Answer(a) ..... m/s [2]

(b) Find the deceleration of the car, giving your answer in m/s^2.

Answer(b) ..... m/s^2 [1]

(c) Find the distance travelled by the car during the 30 seconds, giving your answer in metres.

Answer(c) ..... m [3]

Permission to reproduce items where third-party owned material protected by copyright is included has been sought and cleared where possible. Every reasonable effort has been made by the publisher (UCLES) to trace copyright holders, but if any items requiring clearance have unwittingly been included, the publisher will be pleased to make amends at the earliest possible opportunity.

To avoid the issue of disclosure of answer-related information to candidates, all copyright acknowledgements are reproduced online in the Cambridge International Examinations Copyright Acknowledgements Booklet. This is produced for each series of examinations and is freely available to download at www.cie.org.uk after the live examination series.

Cambridge International Examinations is part of the Cambridge Assessment Group. Cambridge Assessment is the brand name of University of Cambridge Local Examinations Syndicate (UCLES), which is itself a department of the University of Cambridge.