www.mymathscloud.com
My Maths Cloud

Cambridge Assessment International Education

Cambridge IGCSE™

CANDIDATE NAME	

CENTRE NUMBER						CANDIDATE NUMBER				

MATHEMATICS **0580/32**

Paper 3 (Core) **May/June 2021**

2 hours

You must answer on the question paper.

You will need: Geometrical instruments

INSTRUCTIONS

- Answer **all** questions.
- Use a black or dark blue pen. You may use an HB pencil for any diagrams or graphs.
- Write your name, centre number and candidate number in the boxes at the top of the page.
- Write your answer to each question in the space provided.
- Do **not** use an erasable pen or correction fluid.
- Do **not** write on any bar codes.
- You should use a calculator where appropriate.
- You may use tracing paper.
- You must show all necessary working clearly.
- Give non-exact numerical answers correct to 3 significant figures, or 1 decimal place for angles in degrees, unless a different level of accuracy is specified in the question.
- For π, use either your calculator value or 3.142.

INFORMATION

- The total mark for this paper is 104.
- The number of marks for each question or part question is shown in brackets [ ].

This document has **20** pages. Any blank pages are indicated.

DC (LK/FC) 200344/2
© UCLES 2021

www.mymathscloud.com
My Maths Cloud

1 Alex is building a house.

The materials cost $1\frac{1}{2}$ times the cost of the land.

The wages cost $1\frac{1}{4}$ times the cost of the land.

(a) Show that the ratio of costs, in its simplest form, is land : materials : wages = 4 : 6 : 5.

[2]

(b) The wages cost \$47 500.

Show that the total cost of land, materials and wages is \$142 500.

[2]

(c) Work out the cost of

(i) the land,

\$ ..... [2]

(ii) the materials.

\$ ..... [1]

www.mymathscloud.com
My Maths Cloud

(d) Alex borrows \$28 000 for 6 years at a rate of 5.5% per year compound interest.

Calculate the amount he repays at the end of the 6 years.
Give your answer correct to the nearest dollar.

\$ ..... [3]

(e) When Alex sells the house, he makes a profit of 27% on the \$142 500.

Calculate the selling price of the house.

\$ ..... [2]

2

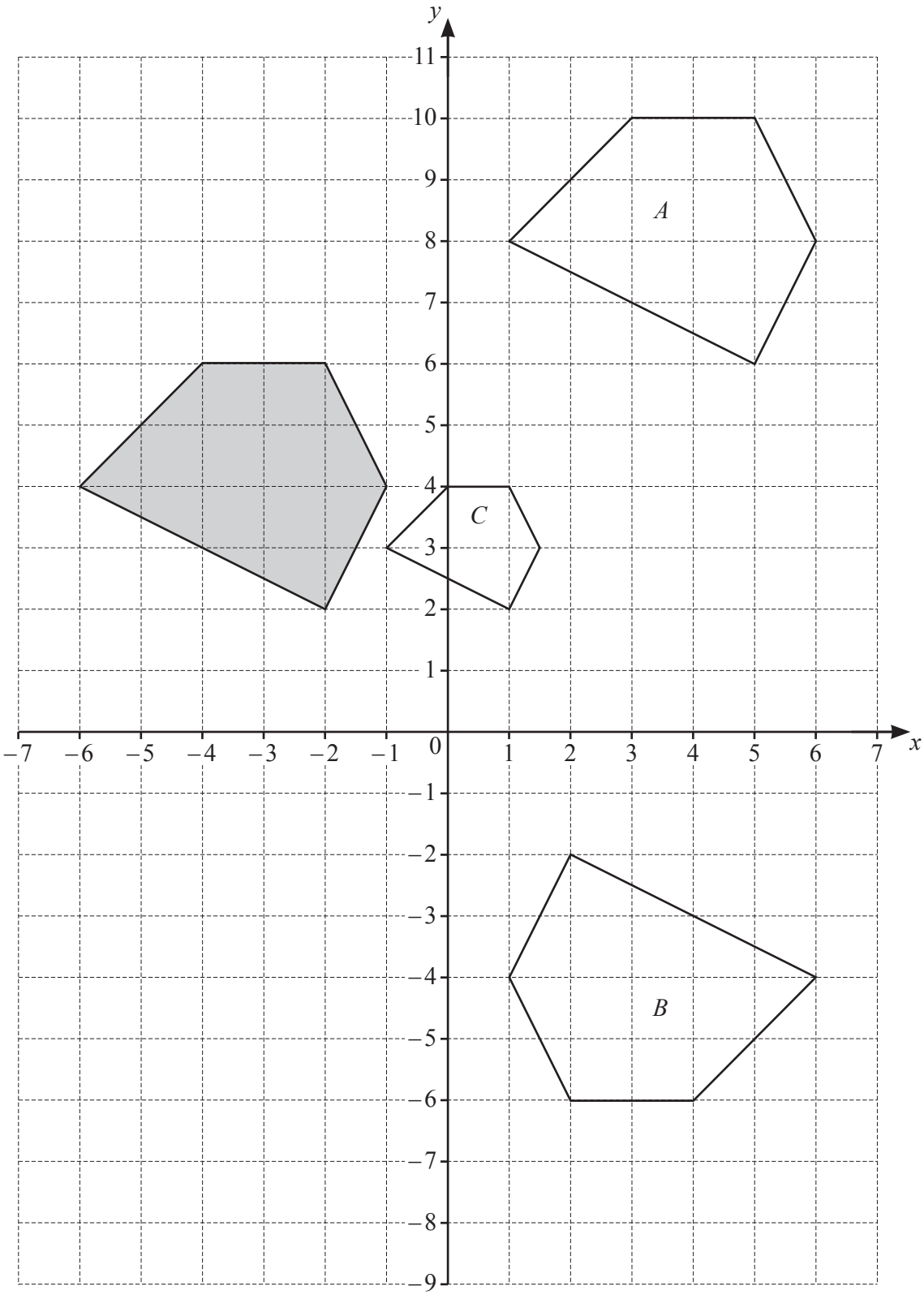

The diagram shows four polygons on a 1 cm^2 grid.

www.mymathscloud.com
My Maths Cloud

(a) Write down the mathematical name of the shaded polygon.

..... [1]

(b) Find the area of the shaded polygon.

..... cm^2 [2]

(c) Describe fully the **single** transformation that maps

(i) the shaded polygon onto polygon A,

.....

..... [2]

(ii) the shaded polygon onto polygon B,

.....

..... [3]

(iii) the shaded polygon onto polygon C.

.....

..... [3]

(d) On the grid, draw the image of the shaded polygon after a reflection in the line $y = 0$. [2]

www.mymathscloud.com
My Maths Cloud

3 Pierre travels from his home in Lyon to Singapore.

(a) He travels by train from Lyon to Paris.
The train leaves Lyon at 9.05 am and arrives in Paris at 1.30 pm.

(i) Write 1.30 pm in the 24-hour clock system.

..... [1]

(ii) Work out, in hours and minutes, the time the train journey takes.

..... h ..... min [1]

(b) He then travels by plane from Paris to Singapore.
The plane leaves Paris at 1635 on Thursday and arrives in Singapore 13 hours and 45 minutes later.
The local time in Singapore is 6 hours ahead of the local time in Paris.

Work out the day and time in Singapore when the plane arrives.

Day ..... Time ..... [3]

(c) The distance from Paris to Singapore is 10 736 kilometres.

Work out the average speed of the plane.

..... km/h [2]

www.mymathscloud.com
My Maths Cloud

(d) Pierre buys a watch for 400 Singapore dollars.
The exchange rate is 1 Singapore dollar = 0.658 euros.

Work out the cost of the watch in euros.

..... euros [1]

(e) Pierre stays at a hotel in Singapore for 5 nights.
The cost per night of the room is $170.
His total hotel bill is $975.40 .

Calculate how much Pierre spends on other hotel items.

$ ..... [2]

www.mymathscloud.com
My Maths Cloud

4 **(a)** Put a ring around the fraction that is equivalent to $\frac{7}{12}$.

$\frac{35}{62}$ $\frac{20}{36}$ $\frac{49}{84}$ $\frac{82}{144}$ $\frac{64}{110}$

[1]

(b) Write these numbers in order, starting with the smallest.

$\frac{7}{12}$ 0.6 58% $\frac{8}{13}$ $\frac{2}{3}$

..... < ..... < ..... < ..... < ..... [2]
smallest

(c) Write 0.724 as a fraction in its simplest form.

..... [1]

(d) The mass, m grams, of a ball is 415 g, correct to the nearest 5 grams.

Complete the statement about the value of m.

..... $\leqslant m <$ ..... [2]

(e) Ruth uses three-quarters of a bag of flour to make one cake.

Work out the number of bags of flour she needs to buy to make 7 cakes.

..... [3]

www.mymathscloud.com
My Maths Cloud

(f) A tin of soup costs \$$t$ and a packet of biscuits costs \$$p$.

(i) 3 tins of soup and 2 packets of biscuits cost \$15.50 .

Complete the equation.

$$3t + 2p = \text{.....}$$ [1]

(ii) 5 tins of soup and 4 packets of biscuits cost \$28.50 .

Write down another equation in terms of t and p.

..... [1]

(iii) Solve the two simultaneous equations.
You must show all your working.

$t =$ .....

$p =$ ..... [3]

www.mymathscloud.com

5 **(a)** Complete the table of values for $y = \frac{18}{x}$.

x	-8	-6	-4	-3	-2		2	3	4	6	8
y		-3		-6				6		3	

[3]

(b)

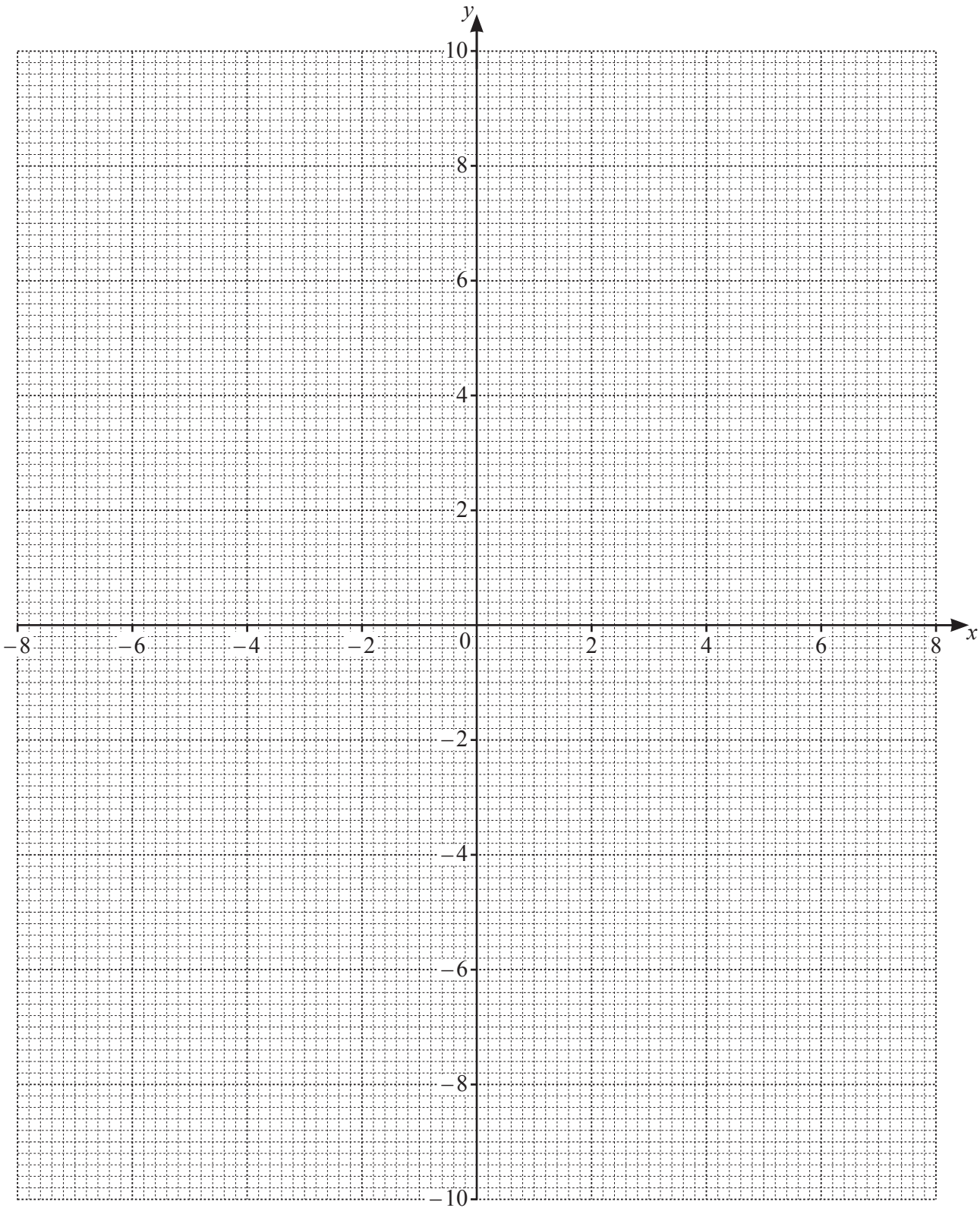

On the grid, draw the graph of $y = \frac{18}{x}$ for $-8 \leqslant x \leqslant -2$ and $2 \leqslant x \leqslant 8$.

[4]

www.mymathscloud.com
My Maths Cloud

(c) Write down the order of rotational symmetry of the graph.

..... [1]

(d) **(i)** On the grid, plot and join the points $(-8, -3)$ and $(6, 4)$. [2]

(ii) Write down the values of x where this line intersects the graph of $y = \frac{18}{x}$.

$x =$ ..... and $x =$ ..... [2]

(iii) Find the equation of this line in the form $y = mx + c$.

$y =$ ..... [2]

www.mymathscloud.com
My Maths Cloud

6

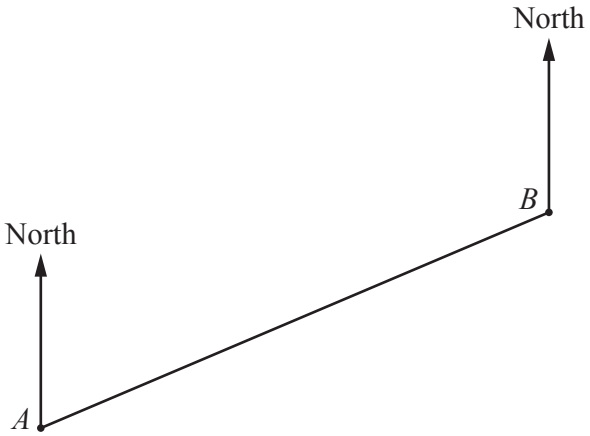

(a) The scale drawing shows the positions of house A and house B.
The scale is 1 centimetre represents 12 metres.

Scale: 1 cm to 12 m

(i) Work out the actual distance, in metres, from house A to house B.

..... m [2]

(ii) Measure the bearing of house A from house B.

..... [1]

(iii) Another house, C, is 102 metres from house B on a bearing of 157°.

On the scale drawing, mark the position of house C.

[3]

(b)

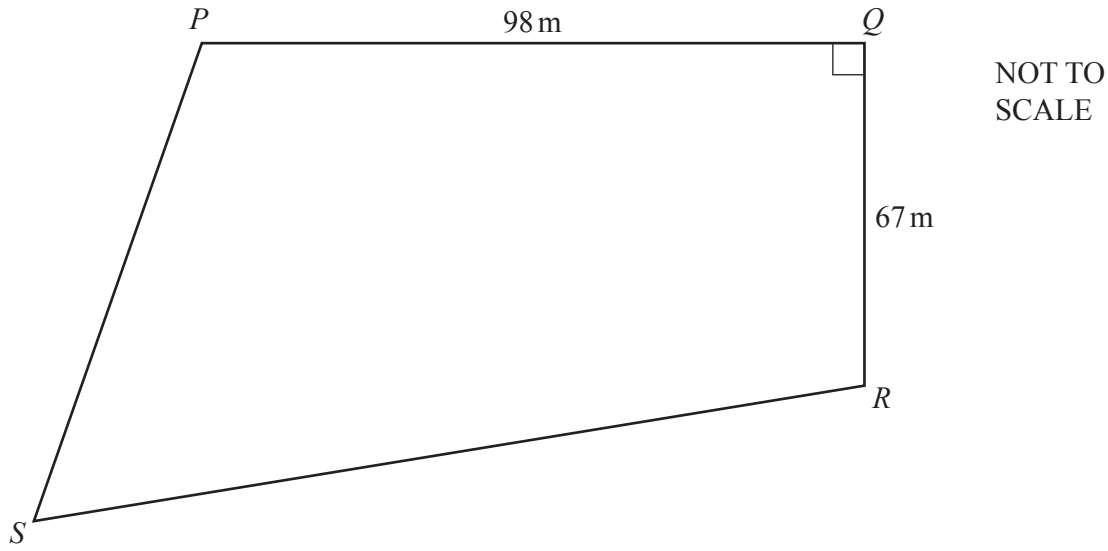

The diagram shows a field *PQRS*.
PQ = 98 m, *QR* = 67 m and angle *PQR* = 90°.
There is a straight path from *P* to *R*.

Calculate the length of this path.

..... m [2]

www.mymathscloud.com
My Maths Cloud

7 **(a)** The favourite sport of each of 135 boys is recorded in the table.

Favourite sport	Frequency	Pie chart sector angle
Soccer	54	144°
Hockey	45	
Rugby	27	
Other	9	

(i) Complete the table.

[2]

(ii)

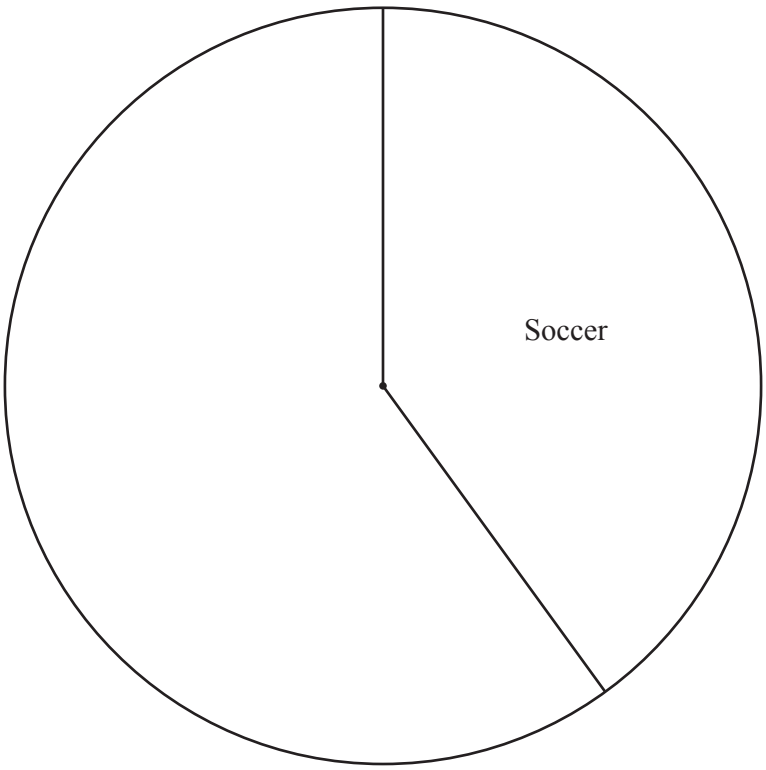

Complete the pie chart to show these results.
The sector for soccer has been drawn for you.

[2]

(iii) One of these boys is picked at random.

Find the probability that soccer is his favourite sport.

..... [1]

www.mymathscloud.com
My Maths Cloud

(b) 135 girls are asked if they like soccer (S) and if they like hockey (H).

$n(S) = 53$, $n(H) = 68$ and $n(S \cup H) = 110$.

(i)

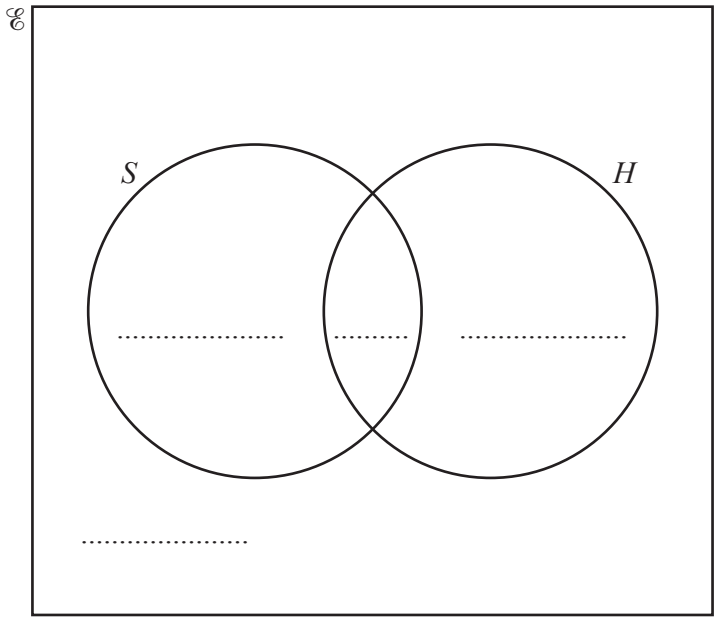

Complete the Venn diagram.

[3]

(ii) Write down $n(S \cap H)$.

..... [1]

www.mymathscloud.com
My Maths Cloud

8 **(a)**

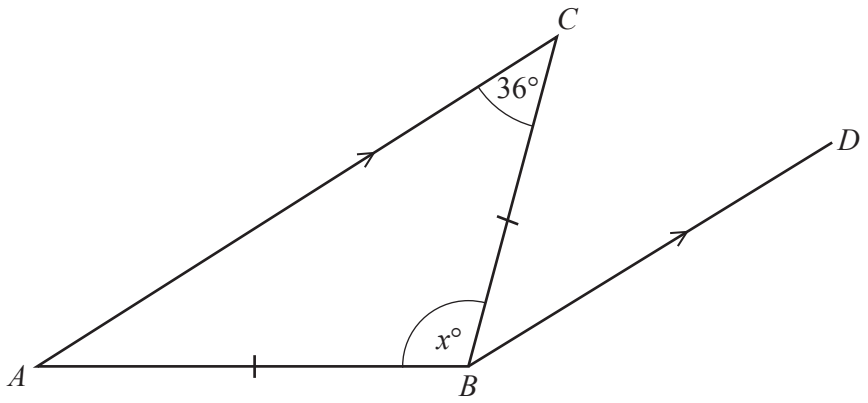

NOT TO SCALE

The diagram shows a triangle ABC and a line BD.
$AB = BC$ and AC is parallel to BD.

(i) Angle $ACB = 36°$.

Write down the mathematical name for this type of angle.

..... [1]

(ii) Write down the mathematical name for triangle ABC.

..... [1]

(iii) Work out the value of x.

$x =$ ..... [2]

(iv) Find angle CBD.
Give a geometrical reason for your answer.

Angle $CBD =$ ..... because .....

..... [2]

(b)

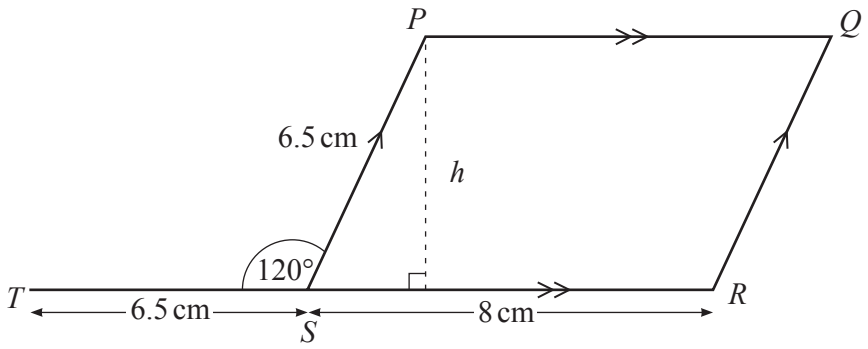

NOT TO SCALE

The diagram shows a quadrilateral, *PQRS*.
PQ is parallel to *SR* and *SP* is parallel to *RQ*.
TSR is a straight line.
SR = 8 cm, *PS* = *ST* = 6.5 cm and angle *PST* = 120°.

(i) Write down the mathematical name of quadrilateral *PQRS*.

..... [1]

(ii) Work out the perimeter of quadrilateral *PQRS*.

..... cm [1]

(iii) Find angle *PSR*.
Give a reason for your answer.

Angle *PSR* = ... because .....

..... [2]

(iv) *PS* and *ST* are two sides of a regular polygon.

Work out the number of sides of this regular polygon.

..... [1]

(v) Show that the height, *h*, of the quadrilateral *PQRS* is 5.63 cm, correct to 2 decimal places.

[2]

(vi) Work out the area of quadrilateral *PQRS*.

..... cm^2 [2]

www.mymathscloud.com
My Maths Cloud

9

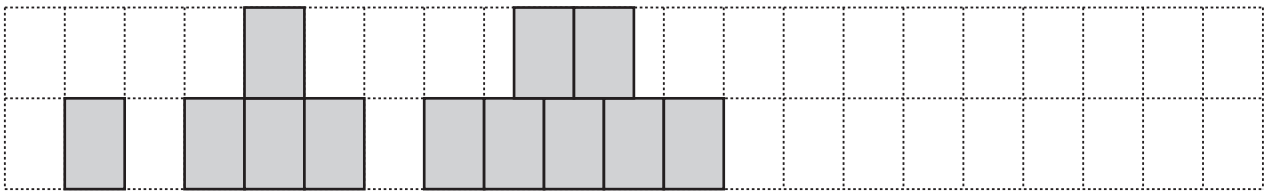

A sequence of patterns is made using rectangular blocks.

Pattern 1 Pattern 2 Pattern 3 Pattern 4

(a) Draw Pattern 4. [1]

(b) Complete the table.

Pattern number	1	2	3	4	5
Number of blocks	1	4	7		

[2]

(c) Find an expression, in terms of n, for the number of blocks in Pattern n.

..... [2]

(d) Tara wants to make one pattern in this sequence.
She has 84 blocks.

Work out the largest pattern number she can make and the number of blocks remaining.

Pattern number .....

Number of blocks remaining ..... [4]

BLANK PAGE

www.mymathscloud.com
My Maths Cloud

www.mymathscloud.com
My Maths Cloud

BLANK PAGE

Permission to reproduce items where third-party owned material protected by copyright is included has been sought and cleared where possible. Every reasonable effort has been made by the publisher (UCLES) to trace copyright holders, but if any items requiring clearance have unwittingly been included, the publisher will be pleased to make amends at the earliest possible opportunity.

To avoid the issue of disclosure of answer-related information to candidates, all copyright acknowledgements are reproduced online in the Cambridge Assessment International Education Copyright Acknowledgements Booklet. This is produced for each series of examinations and is freely available to download at www.cambridgeinternational.org after the live examination series.

Cambridge Assessment International Education is part of the Cambridge Assessment Group. Cambridge Assessment is the brand name of the University of Cambridge Local Examinations Syndicate (UCLES), which itself is a department of the University of Cambridge.

© UCLES 2021