www.mymathscloud.com
My Maths Cloud

Cambridge IGCSE

Cambridge International Examinations
Cambridge International General Certificate of Secondary Education

CANDIDATE NAME	

CENTRE NUMBER						CANDIDATE NUMBER					

MATHEMATICS **0580/42**

Paper 4 (Extended) **May/June 2016**

2 hours 30 minutes

Candidates answer on the Question Paper.

Additional Materials: Electronic calculator
Tracing paper (optional)
Geometrical instruments

READ THESE INSTRUCTIONS FIRST

Write your Centre number, candidate number and name on all the work you hand in.
Write in dark blue or black pen.
You may use an HB pencil for any diagrams or graphs.
Do not use staples, paper clips, glue or correction fluid.
DO **NOT** WRITE IN ANY BARCODES.

Answer **all** questions.
If working is needed for any question it must be shown below that question.
Electronic calculators should be used.
If the degree of accuracy is not specified in the question, and if the answer is not exact, give the answer to three significant figures. Give answers in degrees to one decimal place.
For π, use either your calculator value or 3.142.

At the end of the examination, fasten all your work securely together.
The number of marks is given in brackets [ ] at the end of each question or part question.
The total of the marks for this paper is 130.

The syllabus is approved for use in England, Wales and Northern Ireland as a Cambridge International Level 1/Level 2 Certificate.

This document consists of **16** printed pages.

DC (NH/SW) 112696/3
© UCLES 2016

CAMBRIDGE International Examinations

[Turn over

www.mymathscloud.com
My Maths Cloud

1 Mr Chan flies from London to Los Angeles, a distance of 8800 km.
The flight takes 11 hours and 10 minutes.

(a) **(i)** His plane leaves London at 09 35 local time.
The local time in Los Angeles is 8 hours behind the time in London.

Calculate the local time when the plane arrives in Los Angeles.

..... [2]

(ii) Work out the average speed of the plane in km/h.

..... km/h [2]

(b) There are three types of tickets, economy, business and first class.
The price of these tickets is in the ratio economy : business : first class = 2 : 5 : 9.

(i) The price of a business ticket is \$2350.

Calculate the price of a first class ticket.

\$..... [2]

(ii) Work out the price of an economy ticket as a percentage of the price of a first class ticket.

..... % [1]

(c) The price of a business ticket for the same journey with another airline is \$2240.

(i) The price of a first class ticket is 70% more than a business ticket.

Calculate the price of this first class ticket.

\$..... [2]

www.mymathscloud.com
My Maths Cloud

(ii) The price of a business ticket is 180% **more** than an economy ticket.

Calculate the price of this economy ticket.

$..... [3]

(d) Mr Chan hires a car in Los Angeles.
The charges are shown below.

Car Hire
$28.00 per day plus $6.50 per day insurance.
$1.25 for every kilometre travelled after the first 800 km. The first 800 km are included in the price.

Mr Chan hired the car for 12 days and paid $826.50 .

(i) Find the number of kilometres Mr Chan travelled in this car.

..... km [4]

(ii) The car used fuel at an average rate of 1 litre for every 10 km travelled.
Fuel costs $1.30 per litre.

Calculate the cost of the fuel used by the car during the 12 days.

$..... [2]

www.mymathscloud.com
My Maths Cloud

2 **(a)** Work out the value of x in each of the following.

(i) $3^x = 243$

$x =$ ..... [1]

(ii) $16^x = 4$

$x =$ ..... [1]

(iii) $8^x = 32$

$x =$ ..... [2]

(iv) $27^x = \frac{1}{9}$

$x =$ ..... [2]

(b) Solve by factorisation.

$$y^2 - 7y - 30 = 0$$

Show your working.

$y =$ ..... or $y =$ ..... [3]

www.mymathscloud.com
My Maths Cloud

3 **(a)**

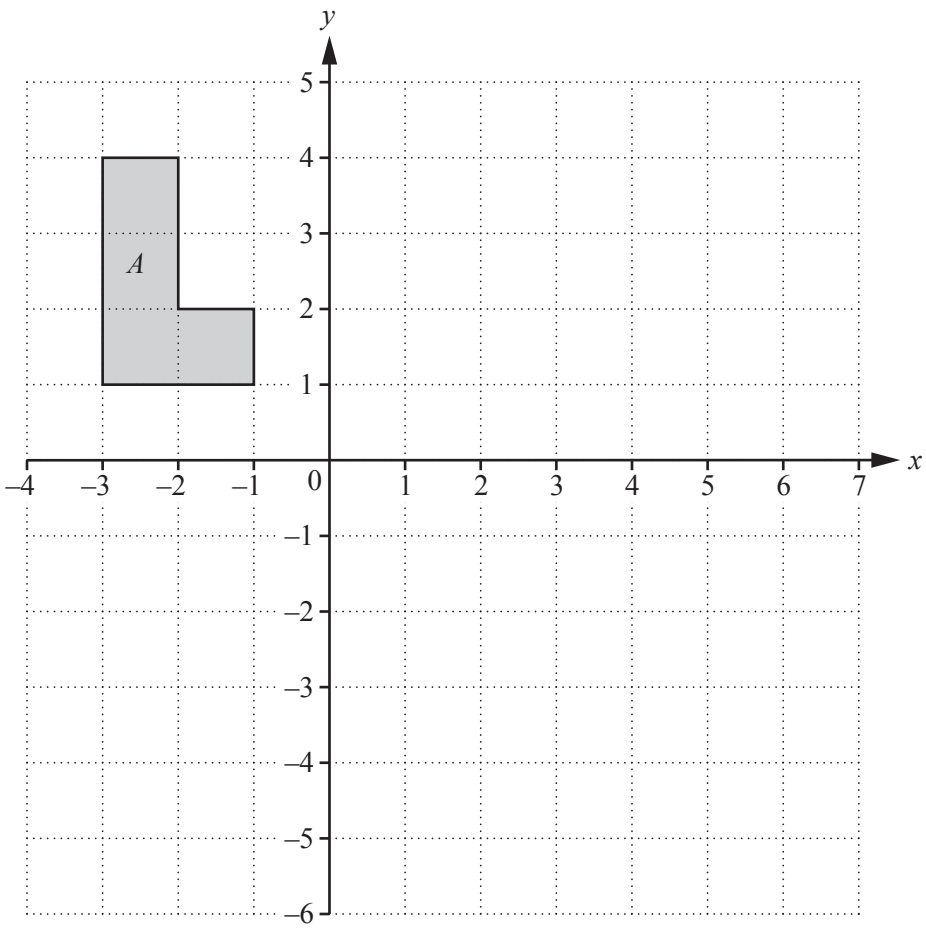

On the grid, draw the image of

(i) shape A after a reflection in the line $x = 1$, [2]

(ii) shape A after an enlargement with scale factor –2, centre (0, 1), [2]

(iii) shape A after the transformation represented by the matrix $\begin{pmatrix} 0 & -1 \\ 1 & 0 \end{pmatrix}$. [3]

(b) Describe fully the **single** transformation represented by the matrix $\begin{pmatrix} 3 & 0 \\ 0 & 3 \end{pmatrix}$.

.....

..... [3]

www.mymathscloud.com
My Maths Cloud

4 $f(x) = x^2 - \frac{1}{x} - 4\,,\ x \neq 0$

(a) **(i)** Complete the table.

x	–3	–2	–1	–0.5	–0.1		0.2	0.5	1	2	3
$f(x)$	5.3	0.5		–1.8	6.0		–9.0	–5.8	–4		4.7

[2]

(ii)

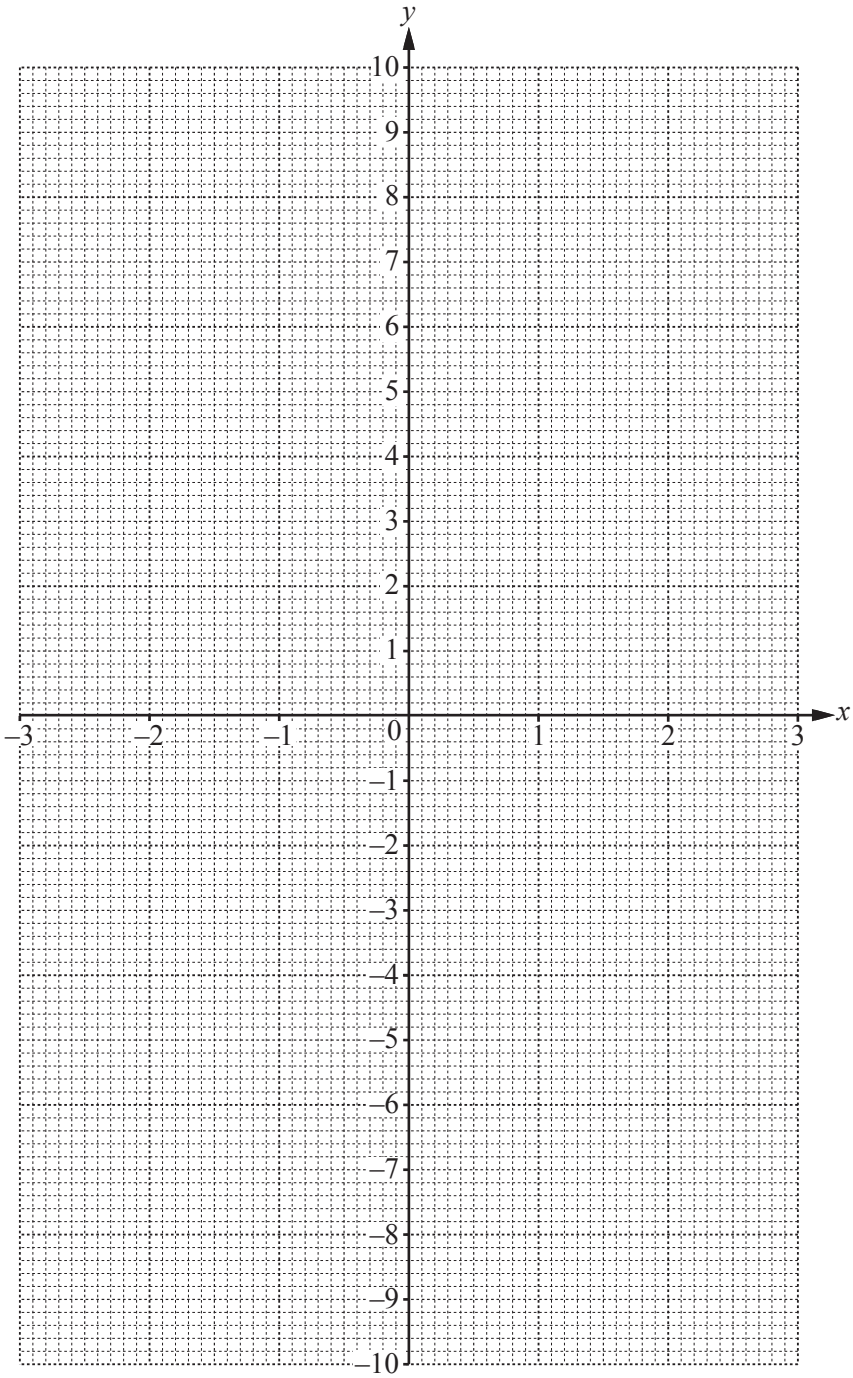

On the grid, draw the graph of $y = f(x)$ for $-3 \leqslant x \leqslant -0.1$ and $0.2 \leqslant x \leqslant 3$.

[5]

www.mymathscloud.com
My Maths Cloud

(b) Use your graph to solve the equation $f(x) = 0$.

$x =$ ..... or $x =$ ..... or $x =$ ..... [3]

(c) Find an integer k, for which $f(x) = k$ has one solution.

$k =$ ..... [1]

(d) **(i)** By drawing a suitable straight line, solve the equation $f(x) + 2 = -5x$.

$x =$ ..... or $x =$ ..... [4]

(ii) $f(x) + 2 = -5x$ can be written as $x^3 + ax^2 + bx - 1 = 0$.

Find the value of a and the value of b.

$a =$ .....

$b =$ ..... [2]

www.mymathscloud.com
My Maths Cloud

5

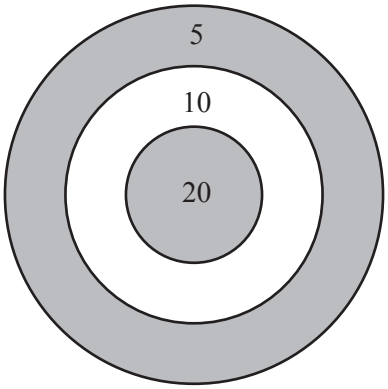

Kiah plays a game.
The game involves throwing a coin onto a circular board.
Points are scored for where the coin lands on the board.

If the coin lands on part of a line or misses the board then 0 points are scored.
The table shows the probabilities of Kiah scoring points on the board with one throw.

Points scored	20	10	5	0
Probability	x	0.2	0.3	0.45

(a) Find the value of x.

x = ... [2]

(b) Kiah throws a coin fifty times.

Work out the expected number of times she scores 5 points.

..... [1]

(c) Kiah throws a coin two times.

Calculate the probability that

(i) she scores either 5 or 0 with her first throw,

..... [2]

(ii) she scores 0 with her first throw and 5 with her second throw,

..... [2]

www.mymathscloud.com
My Maths Cloud

(iii) she scores a total of 15 points with her two throws.

..... [3]

(d) Kiah throws a coin three times.

Calculate the probability that she scores a total of 10 points with her three throws.

..... [5]

www.mymathscloud.com
My Maths Cloud

6

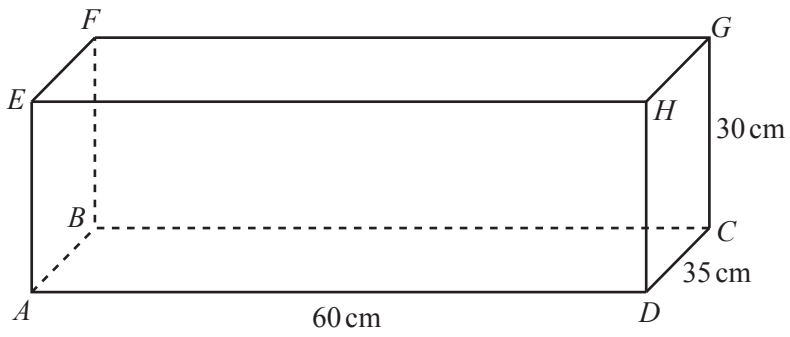

The diagram shows a cuboid.

NOT TO SCALE

$AD = 60$ cm, $CD = 35$ cm and $CG = 30$ cm.

(a) Write down the number of planes of symmetry of this cuboid.

..... [1]

(b) **(i)** Work out the surface area of the cuboid.

..... cm^2 [3]

(ii) Write your answer to **part (b)(i)** in square metres.

..... m^2 [1]

(c) Calculate

(i) the length AG,

AG = ... cm [4]

www.mymathscloud.com
My Maths Cloud

(ii) the angle between AG and the base $ABCD$.

..... [3]

(d) **(i)** Show that the volume of the cuboid is 63 000 cm^3.

[1]

(ii) A cylinder of height 40 cm has the same volume as the cuboid.

Calculate the radius of the cylinder.

..... cm [3]

www.mymathscloud.com
My Maths Cloud

7

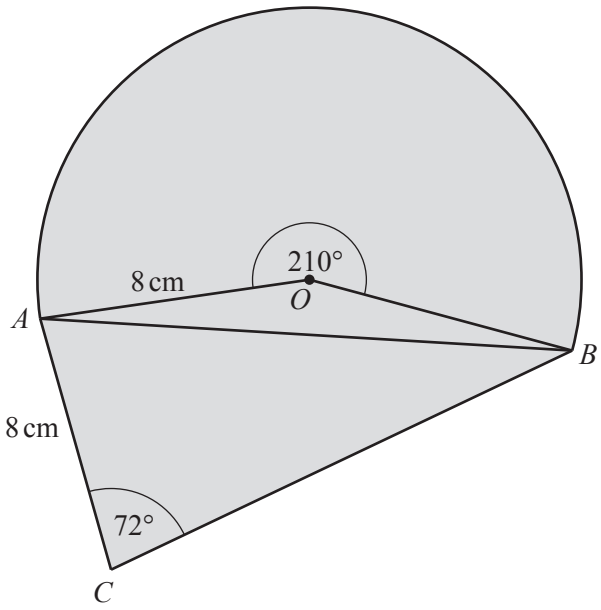

NOT TO SCALE

The diagram shows a design for a logo made from a sector and two triangles.
The sector, centre O, has radius 8 cm and sector angle 210°.
$AC = 8$ cm and angle $ACB = 72°$.

(a) Show that angle $OAB = 15°$.

[2]

(b) Calculate the length of the straight line AB.

$AB =$ ..... cm [4]

www.mymathscloud.com
My Maths Cloud

(c) Calculate angle *ABC*.

Angle *ABC* = ... [3]

(d) Calculate the total area of the logo design.

.....cm^2 [6]

(e) The logo design is an enlargement with scale factor 4 of the actual logo.

Calculate the area of the actual logo.

.....cm^2 [2]

www.mymathscloud.com
My Maths Cloud

8 $f(x) = 5x + 7$ $g(x) = \dfrac{4}{x-3}$, $x \neq 3$

(a) Find

(i) fg(1),

..... [2]

(ii) gf(x),

..... [2]

(iii) $g^{-1}(x)$,

$g^{-1}(x) =$ ..... [3]

(iv) $f^{-1}f(2)$.

..... [1]

www.mymathscloud.com
My Maths Cloud

(b) $f(x) = g(x)$

(i) Show that $5x^2 - 8x - 25 = 0$.

[3]

(ii) Solve $5x^2 - 8x - 25 = 0$.
Show all your working and give your answers correct to 2 decimal places.

$x =$ ..... or $x =$ ..... [4]

Question 9 is printed on the next page.

www.mymathscloud.com
My Maths Cloud

9 A line joins the points A (–2, –5) and B (4, 13).

(a) Calculate the length AB.

AB = ... [3]

(b) Find the equation of the line through A and B.
Give your answer in the form $y = mx + c$.

y = ... [3]

(c) Another line is parallel to AB and passes through the point (0, –5).

Write down the equation of this line.

..... [2]

(d) Find the equation of the perpendicular bisector of AB.

..... [5]

Permission to reproduce items where third-party owned material protected by copyright is included has been sought and cleared where possible. Every reasonable effort has been made by the publisher (UCLES) to trace copyright holders, but if any items requiring clearance have unwittingly been included, the publisher will be pleased to make amends at the earliest possible opportunity.

To avoid the issue of disclosure of answer-related information to candidates, all copyright acknowledgements are reproduced online in the Cambridge International Examinations Copyright Acknowledgements Booklet. This is produced for each series of examinations and is freely available to download at www.cie.org.uk after the live examination series.

Cambridge International Examinations is part of the Cambridge Assessment Group. Cambridge Assessment is the brand name of University of Cambridge Local Examinations Syndicate (UCLES), which is itself a department of the University of Cambridge.

© UCLES 2016