www.mymathscloud.com
My Maths Cloud

UNIVERSITY OF CAMBRIDGE INTERNATIONAL EXAMINATIONS
International General Certificate of Secondary Education

CANDIDATE NAME	

CENTRE NUMBER						CANDIDATE NUMBER				

8443737097

MATHEMATICS **0580/31**

Paper 3 (Core) **May/June 2013**

2 hours

Candidates answer on the Question Paper.

Additional Materials: Electronic calculator Geometrical instruments
Tracing paper (optional)

READ THESE INSTRUCTIONS FIRST

Write your Centre number, candidate number and name on all the work you hand in.
Write in dark blue or black pen.
You may use a pencil for any diagrams or graphs.
Do not use staples, paper clips, highlighters, glue or correction fluid.
DO **NOT** WRITE IN ANY BARCODES.

Answer **all** questions.
If working is needed for any question it must be shown below that question.
Electronic calculators should be used.
If the degree of accuracy is not specified in the question, and if the answer is not exact, give the answer to three significant figures. Give answers in degrees to one decimal place.
For π, use either your calculator value or 3.142.

At the end of the examination, fasten all your work securely together.
The number of marks is given in brackets [ ] at the end of each question or part question.
The total of the marks for this paper is 104.

This document consists of **20** printed pages.

© UCLES 2013

www.mymathscloud.com
My Maths Cloud

1 **(a)** On a map, the height of Hillibar Station is 1047 m and the height of Sular Junction is 297 m.

(i) Calculate the difference in these heights.

Answer(a)(i) ..... m [1]

(ii) The temperature falls by 1°C for every 100 m increase in height.
One day the temperature in Sular Junction is 19°C.

Work out the temperature at Hillibar Station.

Answer(a)(ii) ..... °C [1]

(iii) Write 297 correct to the nearest ten.

Answer(a)(iii) ..... [1]

(iv) Write 1047 correct to the nearest hundred.

Answer(a)(iv) ..... [1]

(b) **(i)** Kim arrives at Hillibar Station at 12 35.
The taxi to her hotel takes 27 minutes.

Work out the time Kim arrives at her hotel.

Answer(b)(i) ..... [1]

(ii) Henry takes 17 minutes to walk from his home to Sular Junction.
He must arrive there by 10 43.

Work out the latest time he can leave home.

Answer(b)(ii) ..... [1]

www.mymathscloud.com
My Maths Cloud

(c) Here is part of a train timetable.
Each journey from Sular Junction to Hillibar Station takes the same time.

Sular Junction	*departs*	1059	1232	1448
Hillibar Station	*arrives*	1235	1408	

(i) Complete the timetable. [2]

(ii) The distance between Sular Junction and Hillibar Station is 64 km.

Calculate the average speed, in kilometres per hour, of a train between these two stations.

Answer(c)(ii) ..... km/h [2]

(iii) Joel arrives at Sular Junction at 1148.

At what time is the next train to Hillibar Station due to depart?

Answer(c)(iii) ..... [1]

www.mymathscloud.com
My Maths Cloud

2 **(a)**

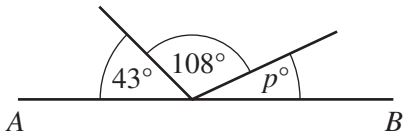

NOT TO SCALE

AB is a straight line.

Find the value of *p*.

Answer(a) $p =$ ..... [1]

(b)

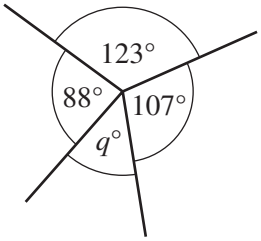

NOT TO SCALE

Find the value of *q*.

Answer(b) $q =$ ..... [1]

(c)

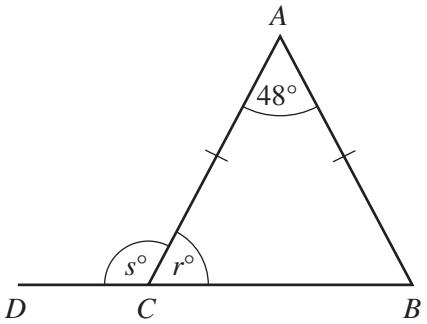

NOT TO SCALE

DCB is a straight line and $AB = AC$.

Find the values of *r* and *s*.

Answer(c) $r =$ .....

$s =$ ..... [2]

www.mymathscloud.com
My Maths Cloud

(d)

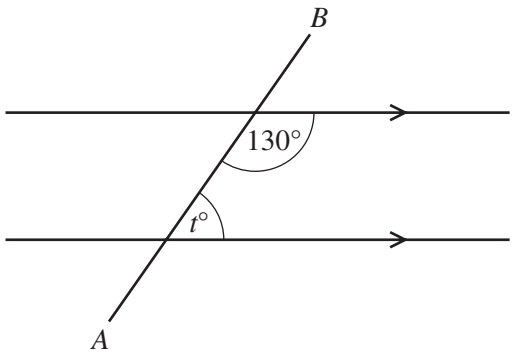

NOT TO SCALE

The straight line *AB* crosses two parallel lines.

Find the value of *t*.

Answer(d) $t =$ ..... [1]

(e)

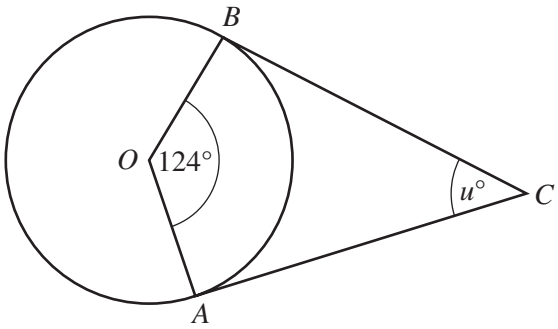

NOT TO SCALE

A and *B* lie on a circle, centre *O*.
AC and *BC* are tangents to the circle.

Find the value of *u*.

Answer(e) $u =$ ..... [2]

www.mymathscloud.com
My Maths Cloud

3 **(a)** On each of the following shapes draw any lines of symmetry.

(i)

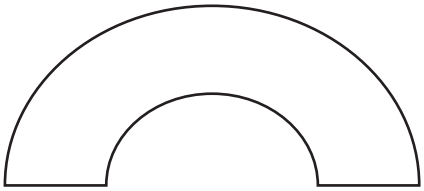

[1]

(ii)

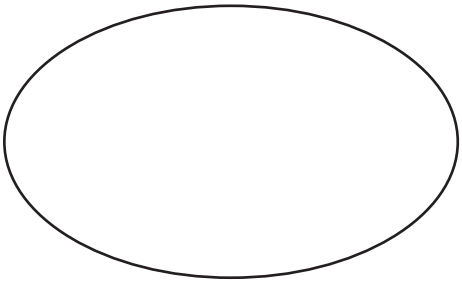

[2]

(b)

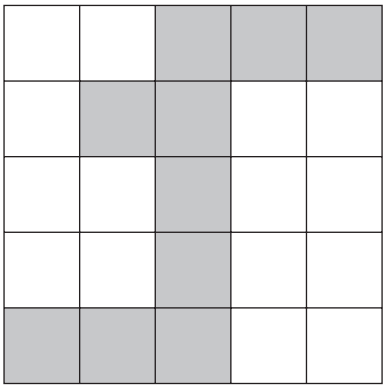

Complete this shape by shading **one** square so that it has rotational symmetry of order 2.

[1]

www.mymathscloud.com
My Maths Cloud

(c)

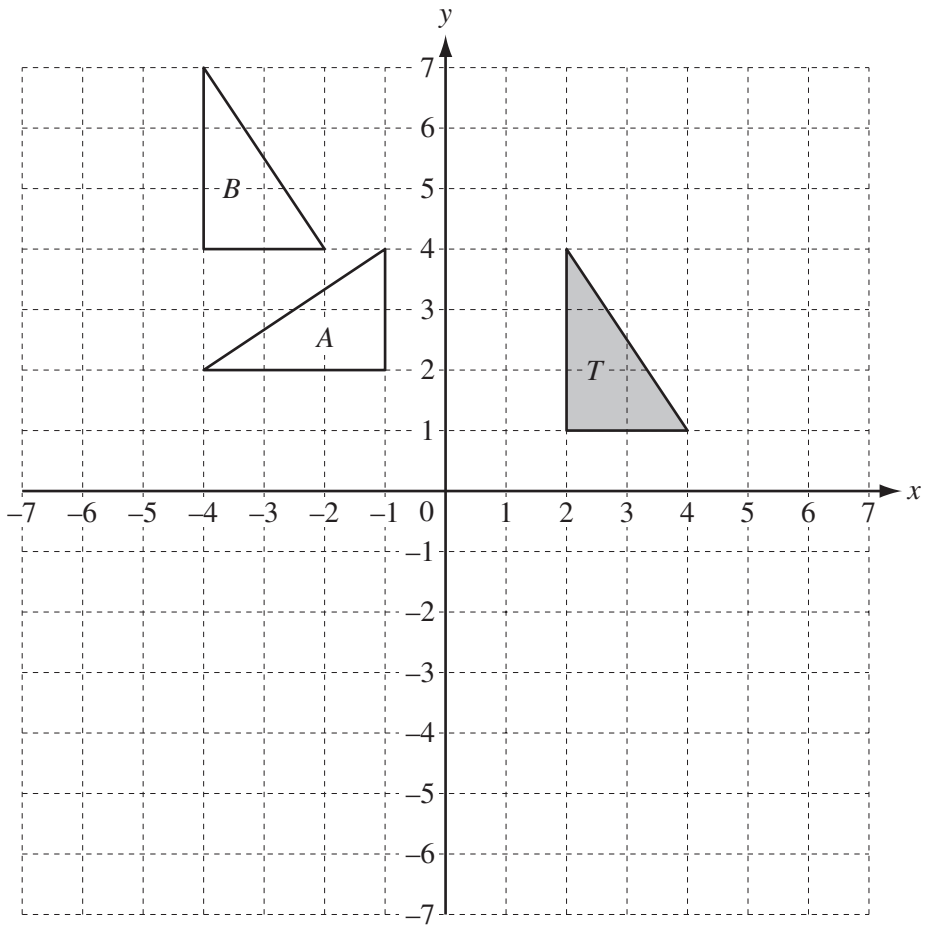

On the grid, draw the image of triangle T after a

(i) reflection in the line $x = 4$, [2]

(ii) translation by the vector $\begin{pmatrix} -5 \\ -4 \end{pmatrix}$, [2]

(iii) rotation, centre (4, 1) through 180°. [2]

(d) Describe fully the **single** transformation that maps

(i) triangle T onto triangle A,

Answer(d)(i) ..... [3]

(ii) triangle T onto triangle B.

Answer(d)(ii) ..... [2]

www.mymathscloud.com

4 The table shows a summary of the types of employment for 90 people.

Employment	Frequency	Pie chart sector angle
Retail	18	72°
Leisure industry	12	48°
Public service	35	
Other	25	

(a) **(i)** Complete the table. [2]

(ii)

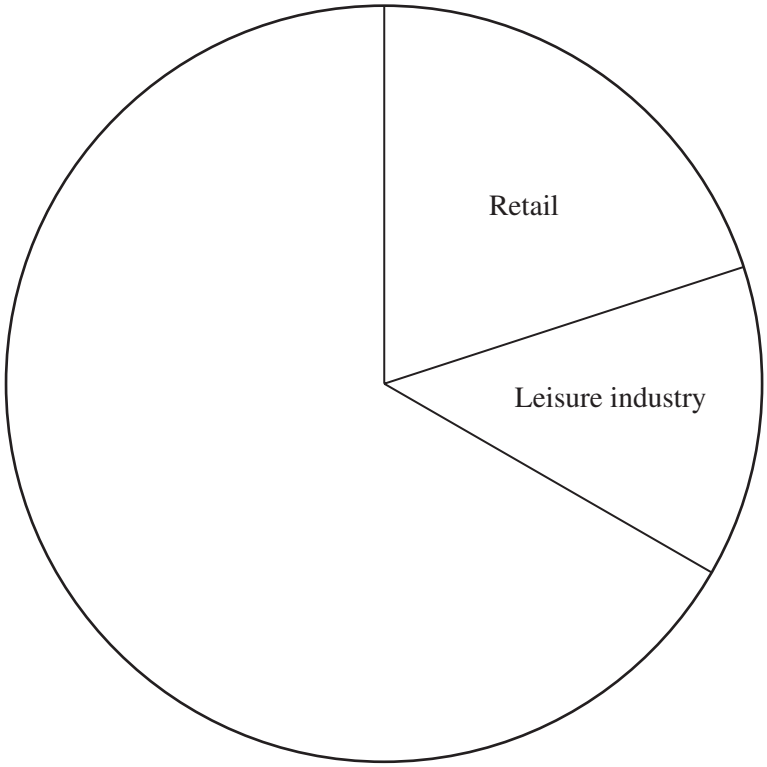

Complete the pie chart and label the sectors.

[2]

www.mymathscloud.com
My Maths Cloud

(b) Here are the ages of the people working in the leisure industry.

16 17 19 23 23 24 27 31 33 40 45 56

(i) Work out the range.

Answer(b)(i) ..... years [1]

(ii) Calculate the mean.

Answer(b)(ii) ..... years [2]

(iii) Sabrina wants to interview someone working in the leisure industry.
She chooses one person at random.

Write down the probability that the person chosen is under 30 years old.

Answer(b)(iii) ..... [1]

www.mymathscloud.com

5 The table shows the height, in metres, above sea-level and the temperature, in °C, at midday for places on a mountain.

Height above sea-level (m)	420	540	660	820	960	1100	1240	1580
Temperature (°C)	29.8	28.3	27.7	27.2	25.4	25.0	24.2	21.0

(a)

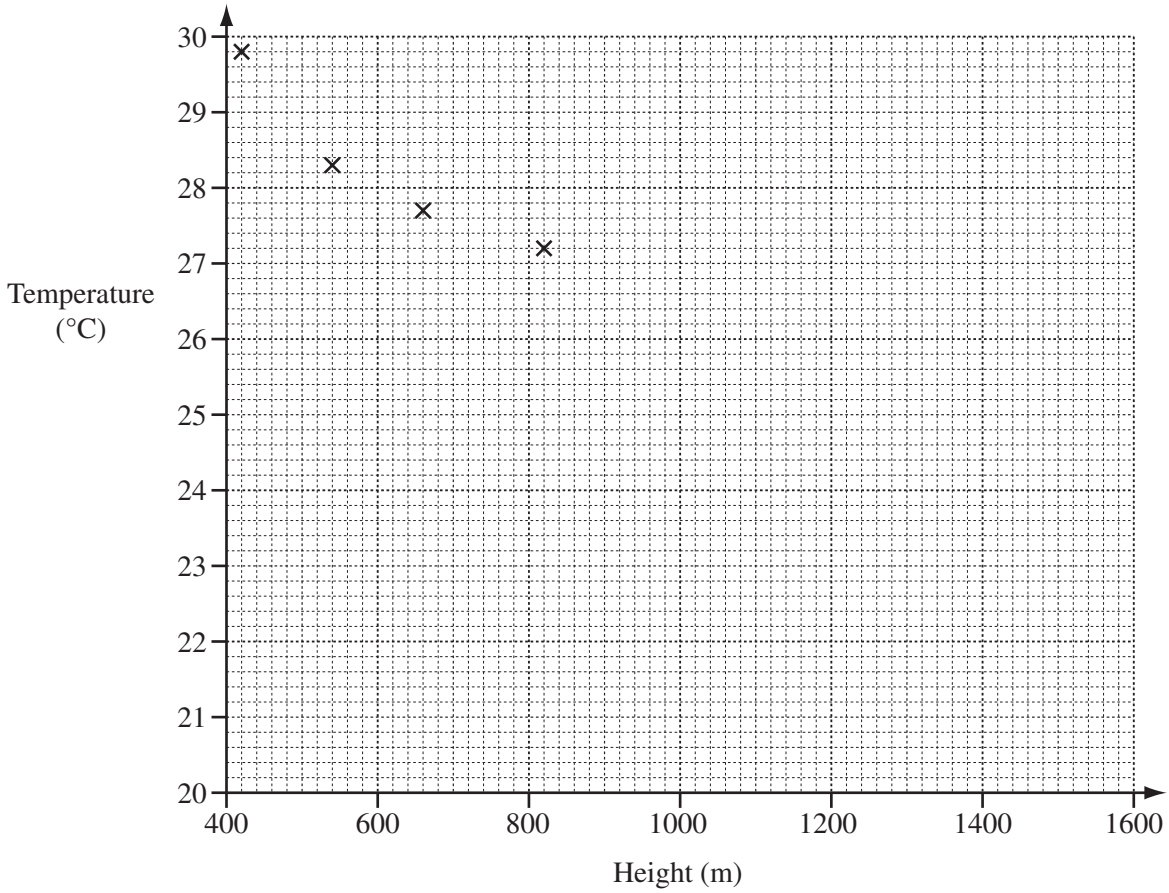

Complete the scatter diagram for these results.
The first four points have been plotted for you.

[2]

(b) What type of correlation does this scatter diagram show?

Answer(b) ..... [1]

(c) On the grid, draw the line of best fit. [1]

(d) Use your line of best fit to estimate the temperature at a height of 1400 m.

Answer(d) ..... °C [1]

www.mymathscloud.com
My Maths Cloud

6 **(a)** **(i)** Write down all the factors of 22.

Answer(a)(i) ..... [2]

(ii) Write down a multiple of 13 between 30 and 50.

Answer(a)(ii) ..... [1]

(b) 1 2 6 9 15 17 19 21 27

(i) Write down all the prime numbers in this list.

Answer(b)(i) ..... [2]

(ii) Write down a cube number from this list.

Answer(b)(ii) ..... [1]

(c) **(i)** Write 0.0035 in standard form.

Answer(c)(i) ..... [1]

(ii) Calculate $(6.3 \times 10^6) \div (1.5 \times 10^2)$.
Write your answer in standard form.

Answer(c)(ii) ..... [2]

www.mymathscloud.com
My Maths Cloud

7

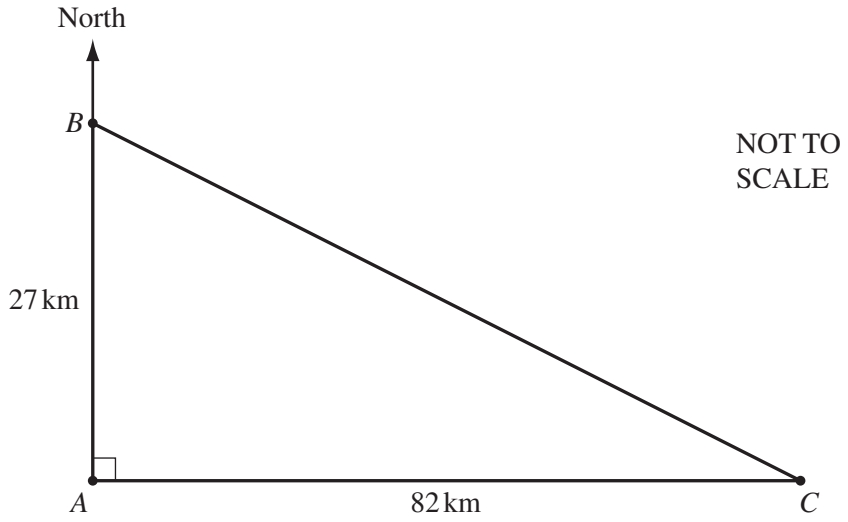

The diagram shows the positions of three towns A, B and C.
B is 27 km north of A and the distance between A and C is 82 km.

(a) Calculate BC.

Answer(a) BC = ... km [2]

(b) Write down the **three figure** bearing of C from A.

Answer(b) ..... [1]

(c) **(i)** Use trigonometry to calculate angle ABC.

Answer(c)(i) Angle ABC = ... [2]

(ii) Work out the bearing of C from B.

Answer(c)(ii) ..... [1]

www.mymathscloud.com
My Maths Cloud

(d) **(i)** Calculate the area of triangle *ABC*.

Answer(d)(i) ..... km^2 [2]

(ii) The land forming the triangle *ABC* is valued at \$8400 for each square kilometre.

Calculate the value of this land.

Answer(d)(ii) \$ ..... [1]

www.mymathscloud.com
My Maths Cloud

8 Ben and Ruth own a company.

(a) The company's profits of \$43 680 are shared in the ratio Ben : Ruth = 2 : 5 .

Calculate Ruth's share of the profits.

Answer(a) \$ ..... [2]

(b) Ruth invests \$15 000 at a rate of 4% per year simple interest.

Calculate how much her investment is worth at the end of 3 years.

Answer(b) \$ ..... [3]

(c) The company employs 450 people.
14% of these people work in sales.

Calculate the number of people who work in sales.

Answer(c) ..... [2]

www.mymathscloud.com
My Maths Cloud

(d) Every year Ben travels 32 000 km on business.

(i)

Car-rent
Cost ($) = 600 + 0.35$d$

where d is the distance travelled in kilometres

Calculate the cost of hiring a car from Car-rent to travel 32 000 km.

Answer(d)(i) $ ..... [2]

(ii)

Drive-easy

Cost = $100 plus $4 for every 10 km travelled

Calculate the cost of hiring a car from Drive-easy to travel 32 000 km.

Answer(d)(ii) $ ..... [2]

www.mymathscloud.com

9 **(a)** **(i)** Complete the table of values for $y = x^2 + x$.

x	–3	–2	–1	0	1	2	3
y	6		0	0		6	

[2]

(ii)

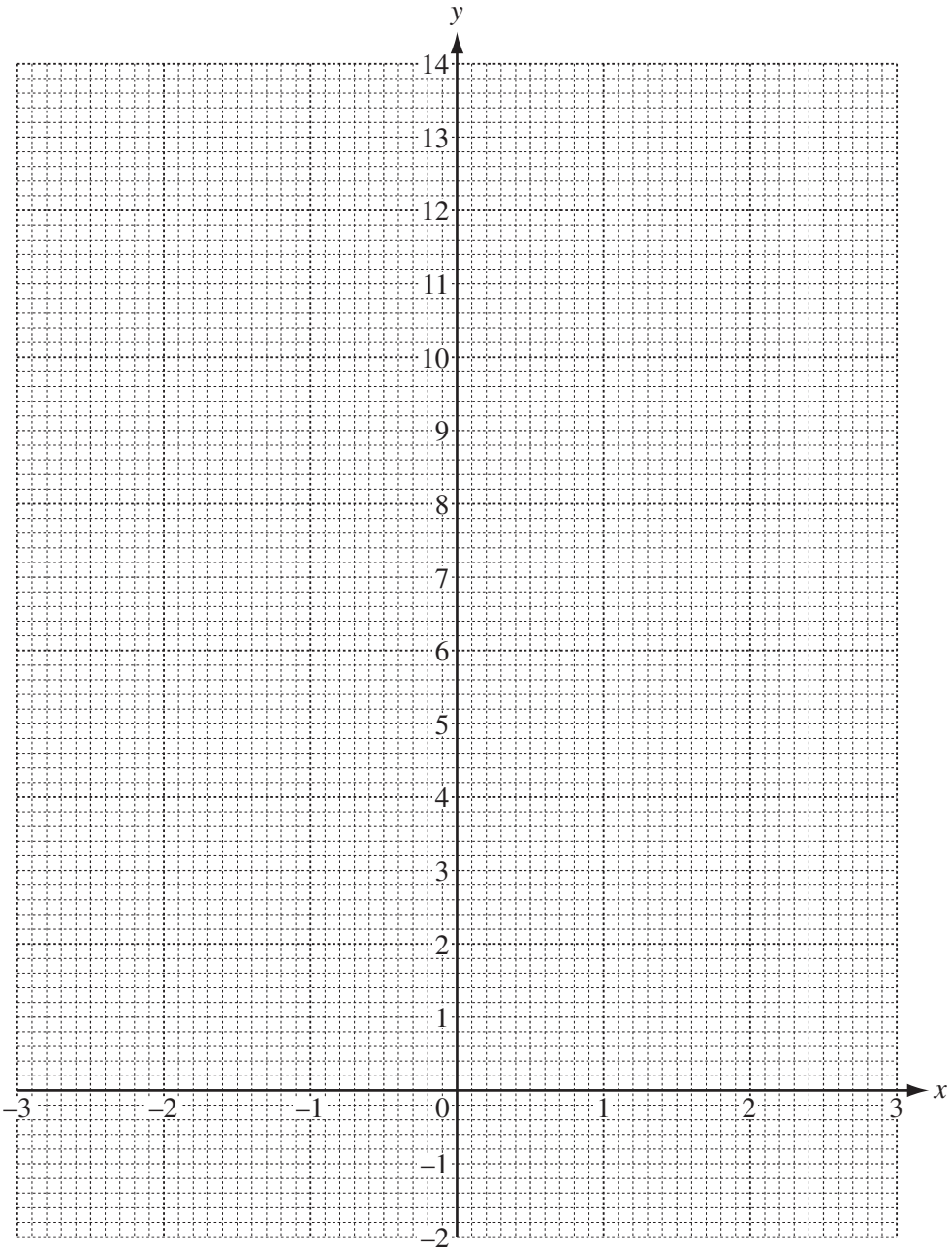

On the grid, draw the graph of $y = x^2 + x$ for $-3 \leqslant x \leqslant 3$.

[4]

(iii) On the grid, draw the line $y = 10$. [1]

(iv) Use both your graphs to solve $x^2 + x = 10$ for $-3 \leqslant x \leqslant 3$.

Answer(a)(iv) $x =$ ..... [1]

www.mymathscloud.com
My Maths Cloud

(b) Another line, L, has the equation $y = \frac{2}{3}x - 5$.

(i) Write down the gradient of L.

Answer(b)(i) ..... [1]

(ii) Write down the equation of a straight line that is parallel to L.

Answer(b)(ii) ..... [1]

(c)

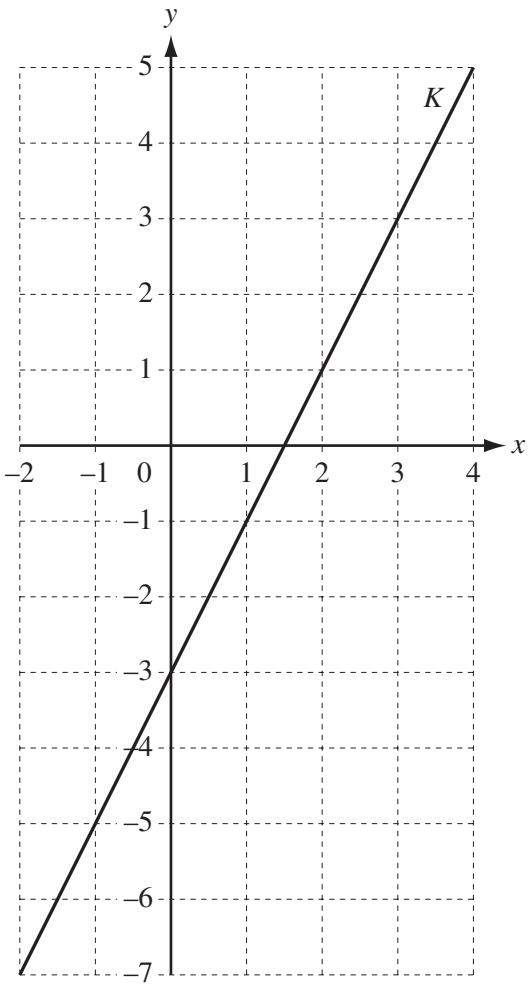

Write the equation of the line, K, in the form $y = mx + c$.

Answer(c) $y =$ ..... [3]

www.mymathscloud.com
My Maths Cloud

10 **(a)** In 2001 Arnold was x years old.
Ken is **34 years younger** than Arnold.

(i) Complete the table, in terms of x, for Arnold's and Ken's ages.

	2001	2013
Arnold's age	x	
Ken's age		

[3]

(ii) In 2013 Arnold is **three** times as old as Ken.

Write down an equation in x and solve it.

Answer(a)(ii) x = ... [4]

www.mymathscloud.com
My Maths Cloud

(b) Solve the simultaneous equations.

$$3x + 2y = 18$$
$$2x - y = 19$$

Answer(b) $x =$ .....

$y =$ ..... [3]

Question 11 is printed on the next page.

www.mymathscloud.com
My Maths Cloud

11 **(a)** Calculate the area of a circle of radius 6 cm.

Answer(a) ..... cm^2 [2]

(b)

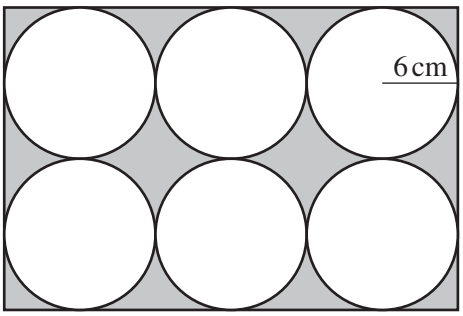

NOT TO SCALE

Each circle in this rectangle has a radius of 6 cm.
The circles fit exactly in the rectangle.

Calculate the shaded area.

Answer(b) ..... cm^2 [4]

Permission to reproduce items where third-party owned material protected by copyright is included has been sought and cleared where possible. Every reasonable effort has been made by the publisher (UCLES) to trace copyright holders, but if any items requiring clearance have unwittingly been included the publisher will be pleased to make amends at the earliest possible opportunity.

University of Cambridge International Examinations is part of the Cambridge Assessment Group. Cambridge Assessment is the brand name of University of Cambridge Local Examinations Syndicate (UCLES), which is itself a department of the University of Cambridge.

© UCLES 2013