www.mymathscloud.com
My Maths Cloud

Cambridge IGCSE

Cambridge International Examinations
Cambridge International General Certificate of Secondary Education

CANDIDATE NAME	

CENTRE NUMBER						CANDIDATE NUMBER					

ADDITIONAL MATHEMATICS **0606/22**

Paper 2 **May/June 2018**

2 hours

Candidates answer on the Question Paper.

Additional Materials: Electronic calculator

READ THESE INSTRUCTIONS FIRST

Write your Centre number, candidate number and name on all the work you hand in.
Write in dark blue or black pen.
You may use an HB pencil for any diagrams or graphs.
Do not use staples, paper clips, glue or correction fluid.
DO **NOT** WRITE IN ANY BARCODES.

Answer **all** the questions.
Give non-exact numerical answers correct to 3 significant figures, or 1 decimal place in the case of angles in degrees, unless a different level of accuracy is specified in the question.
The use of an electronic calculator is expected, where appropriate.
You are reminded of the need for clear presentation in your answers.

At the end of the examination, fasten all your work securely together.
The number of marks is given in brackets [ ] at the end of each question or part question.
The total number of marks for this paper is 80.

This document consists of **15** printed pages and **1** blank page.

DC (KN/SW) 145515/2
© UCLES 2018

CAMBRIDGE International Examinations

[Turn over

Mathematical Formulae

www.mymathscloud.com
My Maths Cloud

1. ALGEBRA

Quadratic Equation

For the equation $ax^2 + bx + c = 0$,

$$x = \frac{-b \pm \sqrt{b^2 - 4ac}}{2a}$$

Binomial Theorem

$$(a + b)^n = a^n + \binom{n}{1}a^{n-1}b + \binom{n}{2}a^{n-2}b^2 + \ldots + \binom{n}{r}a^{n-r}b^r + \ldots + b^n,$$

where n is a positive integer and $\binom{n}{r} = \frac{n!}{(n-r)!r!}$

2. TRIGONOMETRY

Identities

$$\sin^2 A + \cos^2 A = 1$$

$$\sec^2 A = 1 + \tan^2 A$$

$$\operatorname{cosec}^2 A = 1 + \cot^2 A$$

Formulae for ΔABC

$$\frac{a}{\sin A} = \frac{b}{\sin B} = \frac{c}{\sin C}$$

$$a^2 = b^2 + c^2 - 2bc \cos A$$

$$\Delta = \frac{1}{2}bc \sin A$$

www.mymathscloud.com
My Maths Cloud

1 **(i)** Show that $\cos\theta\cot\theta + \sin\theta = \operatorname{cosec}\theta$. [3]

(ii) Hence solve $\cos\theta\cot\theta + \sin\theta = 4$ for $0° \leqslant \theta \leqslant 90°$. [2]

www.mymathscloud.com
My Maths Cloud

2

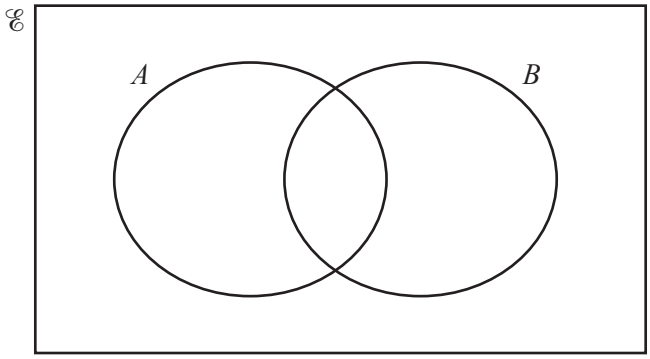

(a) On the Venn diagram below, shade the region that represents $A \cap B'$.

[1]

(b)

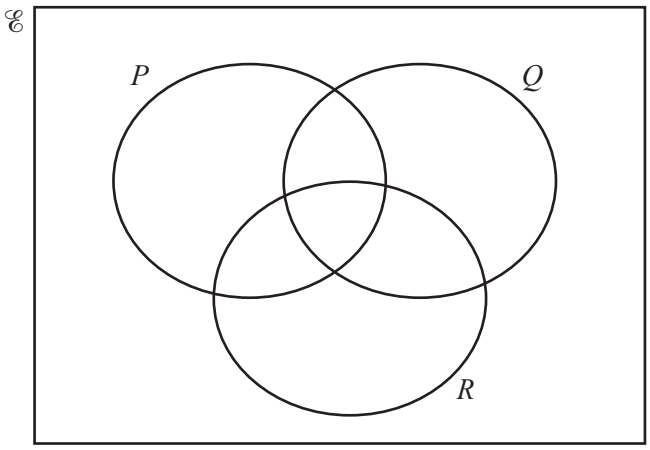

The universal set $\mathscr{E}$ and sets P, Q and R are such that

$(P \cup Q \cup R)' = \varnothing$, $\quad P' \cap (Q \cap R) = \varnothing$,

$\mathrm{n}(Q \cap R) = 8$, $\quad \mathrm{n}(P \cap R) = 8$, $\quad \mathrm{n}(P \cap Q) = 10$,

$\mathrm{n}(P) = 21$, $\quad \mathrm{n}(Q) = 15$, $\quad \mathrm{n}(\mathscr{E}) = 30$.

Complete the Venn diagram to show this information and state the value of $\mathrm{n}(R)$.

$\mathrm{n}(R) =$ ..... [4]

www.mymathscloud.com
My Maths Cloud

3 It is given that $x + 3$ is a factor of the polynomial $\mathrm{p}(x) = 2x^3 + ax^2 - 24x + b$. The remainder when $\mathrm{p}(x)$ is divided by $x - 2$ is -15. Find the remainder when $\mathrm{p}(x)$ is divided by $x + 1$. [6]

www.mymathscloud.com
My Maths Cloud

4 Find the coordinates of the points where the line $2y - 3x = 6$ intersects the curve $\frac{x^2}{4} + \frac{y^2}{9} = 5$. [5]

www.mymathscloud.com
My Maths Cloud

5 **(a)** Four parts in a play are to be given to four of the girls chosen from the seven girls in a drama class. Find the number of different ways in which this can be done. [2]

(b) Three singers are chosen at random from a group of 5 Chinese, 4 Indian and 2 British singers. Find the number of different ways in which this can be done if

(i) no Chinese singer is chosen, [1]

(ii) one singer of each nationality is chosen, [2]

(iii) the three singers chosen are all of the same nationality. [2]

www.mymathscloud.com
My Maths Cloud

6

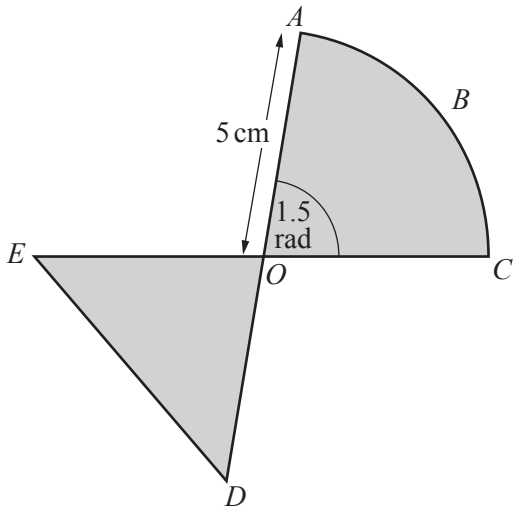

In the diagram, ABC is an arc of the circle centre O, radius 5 cm, and angle AOC is 1.5 radians. AD and CE are diameters of the circle and DE is a straight line.

(i) Find the total perimeter of the shaded regions. [3]

(ii) Find the total area of the shaded regions. [3]

www.mymathscloud.com
My Maths Cloud

7 Vectors **i** and **j** are vectors parallel to the x-axis and y-axis respectively.

Given that $\mathbf{a} = 2\mathbf{i} + 3\mathbf{j}$, $\mathbf{b} = \mathbf{i} - 5\mathbf{j}$ and $\mathbf{c} = 3\mathbf{i} + 11\mathbf{j}$, find

(i) the exact value of $|\mathbf{a} + \mathbf{c}|$, [2]

(ii) the value of the constant m such that $\mathbf{a} + m\mathbf{b}$ is parallel to **j**, [2]

(iii) the value of the constant n such that $n\mathbf{a} - \mathbf{b} = \mathbf{c}$. [2]

www.mymathscloud.com
My Maths Cloud

8 **(a)** $\mathbf{A} = \begin{pmatrix} 2 & -1 \\ 1 & -3 \end{pmatrix}$ and $\mathbf{B} = \begin{pmatrix} 0 & -2 \\ 3 & -5 \end{pmatrix}$. Find $(\mathbf{BA})^{-1}$. [4]

(b) The matrix $\mathbf{X}$ is such that $\mathbf{XC} = \mathbf{D}$, where $\mathbf{C} = \begin{pmatrix} -2 & 5 & 3 \\ 0 & 10 & 4 \end{pmatrix}$ and $\mathbf{D} = \begin{pmatrix} -4 & 5 & 4 \end{pmatrix}$.

(i) State the order of the matrix $\mathbf{C}$. [1]

(ii) Find the matrix $\mathbf{X}$. [2]

www.mymathscloud.com
My Maths Cloud

9 **(i)** Differentiate $x^4(\sqrt{\sin x})$ with respect to x. [4]

(ii) Hence find $\int\left(x + \frac{x^4 \cos x}{\sqrt{\sin x}} + 8x^3(\sqrt{\sin x})\right)\mathrm{d}x$. [3]

www.mymathscloud.com
My Maths Cloud

10

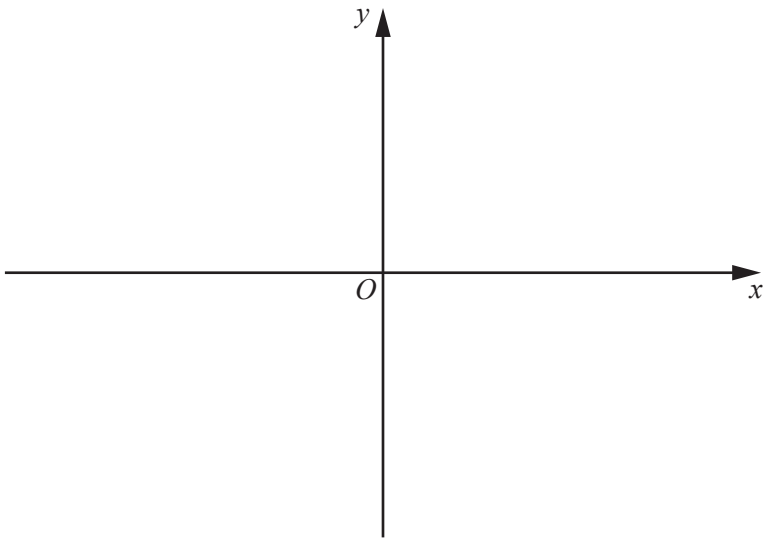

(a) **(i)** On the axes below, sketch the graph of $y = |(x+3)(x-5)|$ showing the coordinates of the points where the curve meets the x-axis. [2]

(ii) Write down a suitable domain for the function $f(x) = |(x+3)(x-5)|$ such that f has an inverse. [1]

(b) The functions g and h are defined by

$$g(x) = 3x - 1 \qquad \text{for } x > 1,$$
$$h(x) = \frac{4}{x} \qquad \text{for } x \neq 0.$$

(i) Find $hg(x)$. [1]

(ii) Find $(hg)^{-1}(x)$. [2]

(c) Given that $p(a) = b$ and that the function p has an inverse, write down $p^{-1}(b)$. [1]

www.mymathscloud.com
My Maths Cloud

11 **(a)** Find $\int \sqrt[3]{2x-1}\,\mathrm{d}x$. [2]

(b) **(i)** Find $\int \sin 4x\,\mathrm{d}x$. [2]

(ii) Hence evaluate $\int_{\frac{\pi}{8}}^{\frac{\pi}{4}} \sin 4x\,\mathrm{d}x$. [2]

(c) Show that $\int_0^{\ln 8} \mathrm{e}^{\frac{x}{3}}\,\mathrm{d}x = 3$. [5]

www.mymathscloud.com
My Maths Cloud

12 In this question all lengths are in centimetres.

The volume of a cone of height h and base radius r is given by $V = \frac{1}{3}\pi r^2 h$.

It is known that $\sin\frac{\pi}{12} = \frac{\sqrt{6}-\sqrt{2}}{4}$, $\cos\frac{\pi}{12} = \frac{\sqrt{6}+\sqrt{2}}{4}$, $\tan\frac{\pi}{12} = 2-\sqrt{3}$.

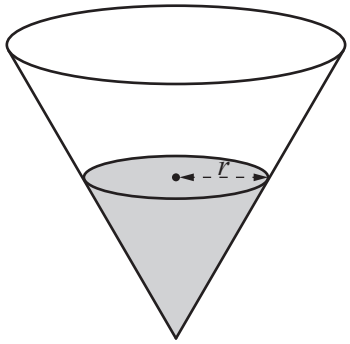

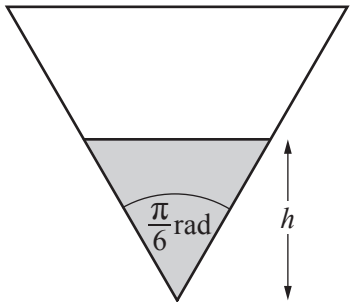

A water cup is in the shape of a cone with its axis vertical. The diagrams show the cup and its cross-section. The vertical angle of the cone is $\frac{\pi}{6}$ radians. The depth of water in the cup is h. The surface of the water is a circle of radius r.

(i) Find an expression for r in terms of h and show that the volume of water in the cup is given by $V = \frac{\pi(7-4\sqrt{3})h^3}{3}$. [4]

(ii) Water is poured into the cup at a rate of $30\,\text{cm}^3\,\text{s}^{-1}$. Find, correct to 2 decimal places, the rate at which the depth of water is increasing when $h = 5$. [4]

www.mymathscloud.com
My Maths Cloud

BLANK PAGE

www.mymathscloud.com
My Maths Cloud

Permission to reproduce items where third-party owned material protected by copyright is included has been sought and cleared where possible. Every reasonable effort has been made by the publisher (UCLES) to trace copyright holders, but if any items requiring clearance have unwittingly been included, the publisher will be pleased to make amends at the earliest possible opportunity.

To avoid the issue of disclosure of answer-related information to candidates, all copyright acknowledgements are reproduced online in the Cambridge International Examinations Copyright Acknowledgements Booklet. This is produced for each series of examinations and is freely available to download at www.cie.org.uk after the live examination series.

Cambridge International Examinations is part of the Cambridge Assessment Group. Cambridge Assessment is the brand name of University of Cambridge Local Examinations Syndicate (UCLES), which is itself a department of the University of Cambridge.

© UCLES 2018