www.mymathscloud.com
My Maths Cloud

Cambridge IGCSE

Cambridge International Examinations
Cambridge International General Certificate of Secondary Education

CANDIDATE NAME	

CENTRE NUMBER						CANDIDATE NUMBER				

6234149436

ADDITIONAL MATHEMATICS **0606/21**

Paper 2 **May/June 2018**

2 hours

Candidates answer on the Question Paper.

Additional Materials: Electronic calculator

READ THESE INSTRUCTIONS FIRST

Write your Centre number, candidate number and name on all the work you hand in.
Write in dark blue or black pen.
You may use an HB pencil for any diagrams or graphs.
Do not use staples, paper clips, glue or correction fluid.
DO **NOT** WRITE IN ANY BARCODES.

Answer **all** the questions.
Give non-exact numerical answers correct to 3 significant figures, or 1 decimal place in the case of angles in degrees, unless a different level of accuracy is specified in the question.
The use of an electronic calculator is expected, where appropriate.
You are reminded of the need for clear presentation in your answers.

At the end of the examination, fasten all your work securely together.
The number of marks is given in brackets [ ] at the end of each question or part question.
The total number of marks for this paper is 80.

This document consists of **15** printed pages and **1** blank page.

DC (NF/SW) 145871/1
© UCLES 2018

CAMBRIDGE International Examinations

[Turn over

Mathematical Formulae

www.mymathscloud.com
My Maths Cloud

1. ALGEBRA

Quadratic Equation

For the equation $ax^2 + bx + c = 0$,

$$x = \frac{-b \pm \sqrt{b^2 - 4ac}}{2a}$$

Binomial Theorem

$$(a + b)^n = a^n + \binom{n}{1}a^{n-1}b + \binom{n}{2}a^{n-2}b^2 + \ldots + \binom{n}{r}a^{n-r}b^r + \ldots + b^n,$$

where n is a positive integer and $\binom{n}{r} = \frac{n!}{(n-r)!r!}$

2. TRIGONOMETRY

Identities

$$\sin^2 A + \cos^2 A = 1$$

$$\sec^2 A = 1 + \tan^2 A$$

$$\operatorname{cosec}^2 A = 1 + \cot^2 A$$

Formulae for ΔABC

$$\frac{a}{\sin A} = \frac{b}{\sin B} = \frac{c}{\sin C}$$

$$a^2 = b^2 + c^2 - 2bc \cos A$$

$$\Delta = \frac{1}{2}bc \sin A$$

www.mymathscloud.com
My Maths Cloud

1 A, B and C are subsets of the same universal set.

(i) Write each of the following statements in words.

(a) $A \not\subset B$ [1]

(b) $A \cap C = \varnothing$ [1]

(ii) Write each of the following statements in set notation.

(a) There are 3 elements in set A or B or both. [1]

(b) x is an element of A but it is not an element of C. [1]

www.mymathscloud.com
My Maths Cloud

2 The variables x and y are such that $y = \ln(3x - 1)$ for $x > \frac{1}{3}$.

(i) Find $\frac{dy}{dx}$. [2]

(ii) Hence find the approximate change in x when y increases from $\ln(1.2)$ to $\ln(1.2) + 0.125$. [3]

www.mymathscloud.com
My Maths Cloud

3 A 7-character password is to be selected from the 12 characters shown in the table. Each character may be used only once.

	Characters			
Upper-case letters	A	B	C	D
Lower-case letters	e	f	g	h
Digits	1	2	3	4

Find the number of different passwords

(i) if there are no restrictions, [1]

(ii) that start with a digit, [1]

(iii) that contain 4 upper-case letters and 3 lower-case letters such that all the upper-case letters are together and all the lower-case letters are together. [3]

www.mymathscloud.com
My Maths Cloud

4 **Do not use a calculator in this question.**

It is given that $x+4$ is a factor of $\mathrm{p}(x) = 2x^3 + 3x^2 + ax - 12$. When $\mathrm{p}(x)$ is divided by $x-1$ the remainder is b.

(i) Show that $a = -23$ and find the value of the constant b. [2]

(ii) Factorise $\mathrm{p}(x)$ completely and hence state all the solutions of $\mathrm{p}(x) = 0$. [4]

www.mymathscloud.com
My Maths Cloud

5 The function f is defined by $f(x) = \dfrac{1}{2x-5}$ for $x > 2.5$.

(i) Find an expression for $f^{-1}(x)$. [2]

(ii) State the domain of $f^{-1}(x)$. [1]

(iii) Find an expression for $f^{2}(x)$, giving your answer in the form $\dfrac{ax+b}{cx+d}$, where a, b, c and d are integers to be found. [3]

www.mymathscloud.com
My Maths Cloud

6

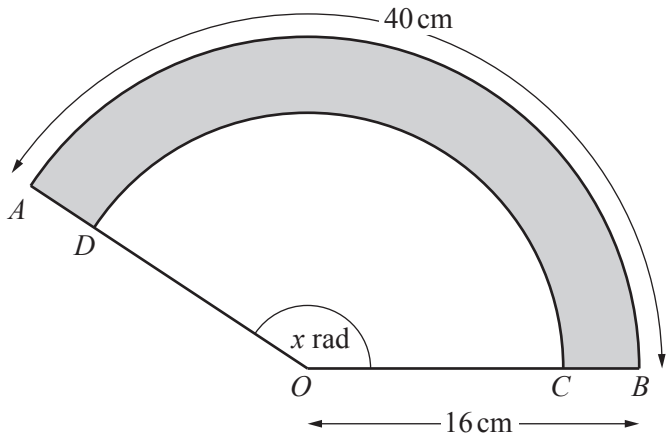

In the diagram AOB and DOC are sectors of a circle centre O. The angle AOB is x radians. The length of the arc AB is 40 cm and the radius OB is 16 cm.

(i) Find the value of x. [2]

(ii) Find the area of sector AOB. [2]

(iii) Given that the area of the shaded region $ABCD$ is 140 cm^2, find the length of OC. [3]

www.mymathscloud.com
My Maths Cloud

7 Differentiate with respect to x

(i) $4x \tan x$, [2]

(ii) $\dfrac{e^{3x+1}}{x^2 - 1}$. [3]

www.mymathscloud.com
My Maths Cloud

8 An experiment was carried out recording values of y for certain values of x. The variables x and y are thought to be connected by the relationship $y = ax^n$, where a and n are constants.

(i) Transform the relationship $y = ax^n$ into straight line form. [2]

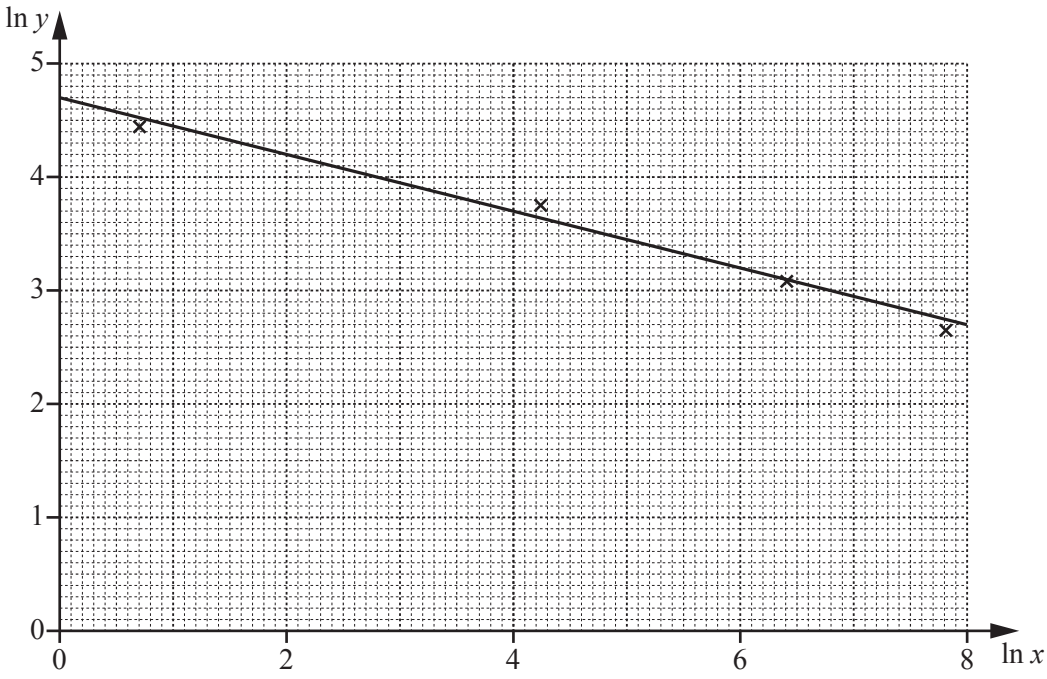

The values of $\ln y$ and $\ln x$ were plotted and a line of best fit drawn. This is shown in the diagram below.

(ii) Use the graph to find the value of a and of n, stating the coordinates of the points that you use. [3]

(iii) Find the value of x when $y = 50$. [2]

www.mymathscloud.com
My Maths Cloud

9 **(i)** Express $5x^2 - 14x - 3$ in the form $p(x+q)^2 + r$, where p, q and r are constants. [3]

(ii)

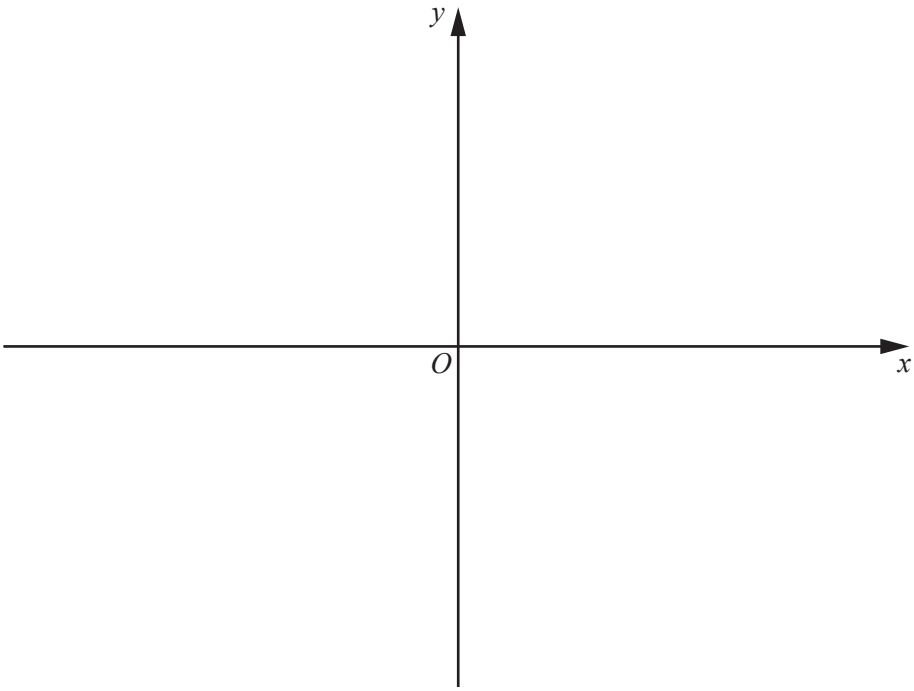

Sketch the graph of $y = |5x^2 - 14x - 3|$ on the axes below. Show clearly any points where your graph meets the coordinate axes. [4]

(iii) State the set of values of k for which $|5x^2 - 14x - 3| = k$ has exactly four solutions. [2]

www.mymathscloud.com
My Maths Cloud

10 A particle moves in a straight line such that its displacement, s metres, from a fixed point O at time t seconds, is given by $s = 4 + \cos 3t$, where $t \geqslant 0$. The particle is initially at rest.

(i) Find the exact value of t when the particle is next at rest. [2]

(ii) Find the distance travelled by the particle between $t = \frac{\pi}{4}$ and $t = \frac{\pi}{2}$ seconds. [3]

(iii) Find the greatest acceleration of the particle. [2]

www.mymathscloud.com
My Maths Cloud

11 **(a)** Solve $10\cos^2 x + 3\sin x = 9$ for $0° < x < 360°$. [5]

(b) Solve $3\tan 2y = 4\sin 2y$ for $0 < y < \pi$ radians. [5]

www.mymathscloud.com
My Maths Cloud

12

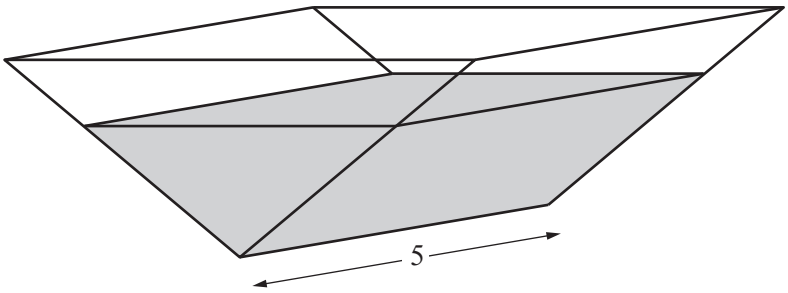

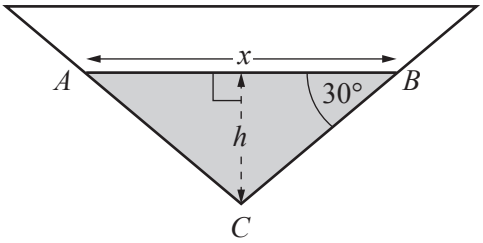

In this question all lengths are in metres.

A water container is in the shape of a triangular prism. The diagrams show the container and its cross-section. The cross-section of the water in the container is an isosceles triangle ABC, with angle ABC = angle BAC = 30°. The length of AB is x and the depth of water is h. The length of the container is 5.

(i) Show that $x = 2\sqrt{3}h$ and hence find the volume of water in the container in terms of h. [3]

www.mymathscloud.com
My Maths Cloud

(ii) The container is filled at a rate of $0.5\,\text{m}^3$ per minute. At the instant when h is $0.25\,\text{m}$, find

(a) the rate at which h is increasing, [4]

(b) the rate at which x is increasing. [2]

BLANK PAGE

www.mymathscloud.com
My Maths Cloud

Permission to reproduce items where third-party owned material protected by copyright is included has been sought and cleared where possible. Every reasonable effort has been made by the publisher (UCLES) to trace copyright holders, but if any items requiring clearance have unwittingly been included, the publisher will be pleased to make amends at the earliest possible opportunity.

To avoid the issue of disclosure of answer-related information to candidates, all copyright acknowledgements are reproduced online in the Cambridge International Examinations Copyright Acknowledgements Booklet. This is produced for each series of examinations and is freely available to download at www.cie.org.uk after the live examination series.

Cambridge International Examinations is part of the Cambridge Assessment Group. Cambridge Assessment is the brand name of University of Cambridge Local Examinations Syndicate (UCLES), which is itself a department of the University of Cambridge.

© UCLES 2018