www.mymathscloud.com
My Maths Cloud

Cambridge IGCSE

Cambridge International Examinations
Cambridge International General Certificate of Secondary Education

CANDIDATE NAME	

CENTRE NUMBER						CANDIDATE NUMBER				

ADDITIONAL MATHEMATICS **0606/22**

Paper 2 **May/June 2017**

2 hours

Candidates answer on the Question Paper.

Additional Materials: Electronic calculator

READ THESE INSTRUCTIONS FIRST

Write your Centre number, candidate number and name on all the work you hand in.
Write in dark blue or black pen.
You may use an HB pencil for any diagrams or graphs.
Do not use staples, paper clips, glue or correction fluid.
DO **NOT** WRITE IN ANY BARCODES.

Answer **all** the questions.
Give non-exact numerical answers correct to 3 significant figures, or 1 decimal place in the case of angles in degrees, unless a different level of accuracy is specified in the question.
The use of an electronic calculator is expected, where appropriate.
You are reminded of the need for clear presentation in your answers.

At the end of the examination, fasten all your work securely together.
The number of marks is given in brackets [ ] at the end of each question or part question.
The total number of marks for this paper is 80.

This document consists of **12** printed pages.

DC (LK/FD) 129464/2
© UCLES 2017

CAMBRIDGE International Examinations

[Turn over

Mathematical Formulae

www.mymathscloud.com
My Maths Cloud

1. ALGEBRA

Quadratic Equation

For the equation $ax^2 + bx + c = 0$,

$$x = \frac{-b \pm \sqrt{b^2 - 4ac}}{2a}$$

Binomial Theorem

$$(a + b)^n = a^n + \binom{n}{1}a^{n-1}b + \binom{n}{2}a^{n-2}b^2 + \ldots + \binom{n}{r}a^{n-r}b^r + \ldots + b^n,$$

where n is a positive integer and $\binom{n}{r} = \frac{n!}{(n-r)!r!}$

2. TRIGONOMETRY

Identities

$$\sin^2 A + \cos^2 A = 1$$

$$\sec^2 A = 1 + \tan^2 A$$

$$\operatorname{cosec}^2 A = 1 + \cot^2 A$$

Formulae for ΔABC

$$\frac{a}{\sin A} = \frac{b}{\sin B} = \frac{c}{\sin C}$$

$$a^2 = b^2 + c^2 - 2bc \cos A$$

$$\Delta = \frac{1}{2}bc \sin A$$

www.mymathscloud.com
My Maths Cloud

1 Solve $|5x + 3| = |1 - 3x|$. [3]

2 **Without using a calculator**, express $\left(\dfrac{1+\sqrt{5}}{3-\sqrt{5}}\right)^{-2}$ in the form $a + b\sqrt{5}$, where a and b are integers. [5]

www.mymathscloud.com
My Maths Cloud

3 **Without using a calculator**, factorise the expression $10x^3 - 21x^2 + 4$. [5]

4 The point P lies on the curve $y = 3x^2 - 7x + 11$. The normal to the curve at P has equation $5y + x = k$. Find the coordinates of P and the value of k. [6]

www.mymathscloud.com
My Maths Cloud

5 **(i)** Show that $\frac{d}{dx}[0.4x^5(0.2 - \ln 5x)] = kx^4 \ln 5x$, where k is an integer to be found. [2]

(ii) Express $\ln 125x^3$ in terms of $\ln 5x$. [1]

(iii) Hence find $\int (x^4 \ln 125x^3)\,dx$. [2]

6 Show that the roots of $px^2 + (p - q)x - q = 0$ are real for all real values of p and q. [4]

www.mymathscloud.com
My Maths Cloud

7 **(a)** Given that $a^7 = b$, where a and b are positive constants, find,

(i) $\log_a b$, [1]

(ii) $\log_b a$. [1]

(b) Solve the equation $\log_{81} y = -\frac{1}{4}$. [2]

(c) Solve the equation $\frac{32^{x^2-1}}{4^{x^2}} = 16$. [3]

www.mymathscloud.com
My Maths Cloud

8 **Solutions to this question by accurate drawing will not be accepted.**

The points A and B are $(-8, 8)$ and $(4, 0)$ respectively.

(i) Find the equation of the line AB. [2]

(ii) Calculate the length of AB. [2]

The point C is $(0, 7)$ and D is the mid-point of AB.

(iii) Show that angle ADC is a right angle. [3]

The point E is such that $\overrightarrow{AE} = \begin{pmatrix} 4 \\ -7 \end{pmatrix}$.

(iv) Write down the position vector of the point E. [1]

(v) Show that $ACBE$ is a parallelogram. [2]

www.mymathscloud.com
My Maths Cloud

9 A function f is defined, for $x \leqslant \frac{3}{2}$, by $\quad f(x) = 2x^2 - 6x + 5$.

(i) Express $f(x)$ in the form $a(x-b)^2 + c$, where a, b and c are constants. [3]

(ii)

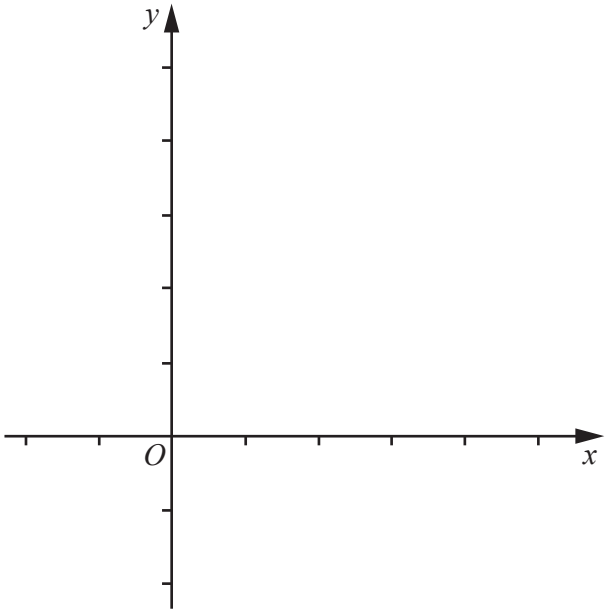

On the same axes, sketch the graphs of $y = f(x)$ and $y = f^{-1}(x)$, showing the geometrical relationship between them. [3]

(iii) Using your answer from part **(i)**, find an expression for $f^{-1}(x)$, stating its domain. [3]

www.mymathscloud.com
My Maths Cloud

10 Solve the equation

(i) $4\sin\left(3x - \frac{\pi}{4}\right) = 3$ for $0 \leqslant x \leqslant \frac{\pi}{2}$ radians, [4]

(ii) $2\tan^2 y + \sec^2 y = 14\sec y + 3$ for $0° \leqslant y \leqslant 360°$. [5]

www.mymathscloud.com
My Maths Cloud

11

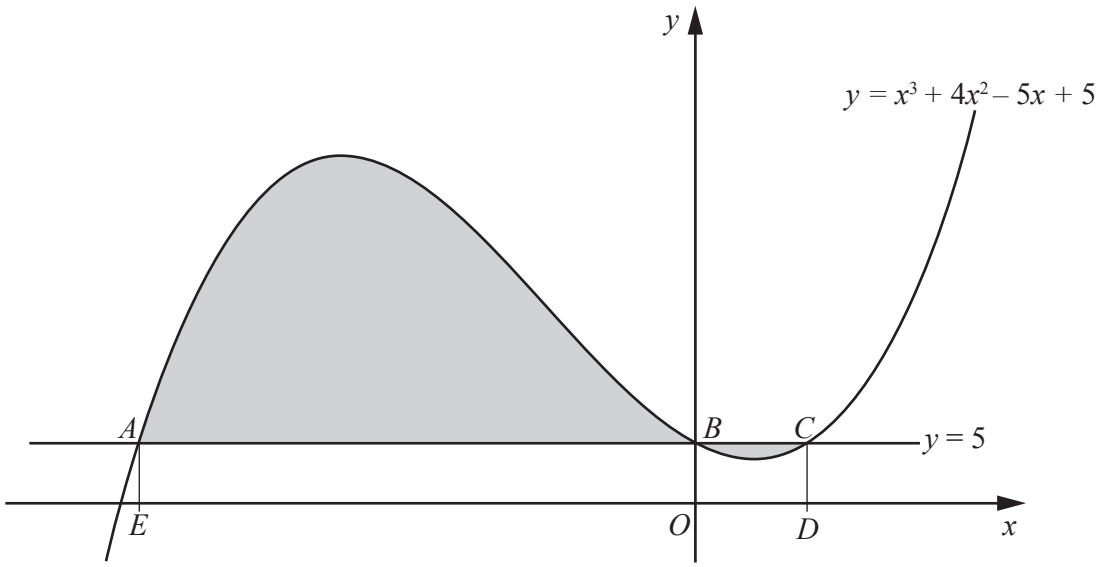

The diagram shows part of the curve $y = x^3 + 4x^2 - 5x + 5$ and the line $y = 5$. The curve and the line intersect at the points A, B and C. The points D and E are on the x-axis and the lines AE and CD are parallel to the y-axis.

(i) Find $\int (x^3 + 4x^2 - 5x + 5)\,\mathrm{d}x$. [2]

(ii) Find the area of each of the rectangles $OEAB$ and $OBCD$. [4]

www.mymathscloud.com
My Maths Cloud

(iii) Hence calculate the total area of the shaded regions enclosed between the line and the curve. You must show all your working. [4]

Question 12 is printed on the next page.

www.mymathscloud.com
My Maths Cloud

12 The function g is defined, for $x > -\frac{1}{2}$, by $g(x) = \frac{3}{2x+1}$.

(i) Show that $g'(x)$ is always negative. [2]

(ii) Write down the range of g. [1]

The function h is defined, for all real x, by $h(x) = kx + 3$, where k is a constant.

(iii) Find an expression for $hg(x)$. [1]

(iv) Given that $hg(0) = 5$, find the value of k. [2]

(v) State the domain of hg. [1]

Permission to reproduce items where third-party owned material protected by copyright is included has been sought and cleared where possible. Every reasonable effort has been made by the publisher (UCLES) to trace copyright holders, but if any items requiring clearance have unwittingly been included, the publisher will be pleased to make amends at the earliest possible opportunity.

To avoid the issue of disclosure of answer-related information to candidates, all copyright acknowledgements are reproduced online in the Cambridge International Examinations Copyright Acknowledgements Booklet. This is produced for each series of examinations and is freely available to download at www.cie.org.uk after the live examination series.

Cambridge International Examinations is part of the Cambridge Assessment Group. Cambridge Assessment is the brand name of University of Cambridge Local Examinations Syndicate (UCLES), which is itself a department of the University of Cambridge.

© UCLES 2017