www.mymathscloud.com
My Maths Cloud

Cambridge O Level

Cambridge Assessment International Education
Cambridge Ordinary Level

CANDIDATE NAME	

CENTRE NUMBER						CANDIDATE NUMBER				

9243226810

ADDITIONAL MATHEMATICS **4037/22**

Paper 2 **October/November 2019**

2 hours

Candidates answer on the Question Paper.

No Additional Materials are required.

READ THESE INSTRUCTIONS FIRST

Write your centre number, candidate number and name on all the work you hand in.
Write in dark blue or black pen.
You may use an HB pencil for any diagrams or graphs.
Do not use staples, paper clips, glue or correction fluid.
DO **NOT** WRITE IN ANY BARCODES.

Answer **all** the questions.
Give non-exact numerical answers correct to 3 significant figures, or 1 decimal place in the case of angles in degrees, unless a different level of accuracy is specified in the question.
The use of an electronic calculator is expected, where appropriate.
You are reminded of the need for clear presentation in your answers.

At the end of the examination, fasten all your work securely together.
The number of marks is given in brackets [ ] at the end of each question or part question.
The total number of marks for this paper is 80.

This document consists of **16** printed pages.

DC (CE/SG) 188777
© UCLES 2019

Cambridge Assessment International Education

[Turn over

Mathematical Formulae

www.mymathscloud.com
My Maths Cloud

1. ALGEBRA

Quadratic Equation

For the equation $ax^2 + bx + c = 0$,

$$x = \frac{-b \pm \sqrt{b^2 - 4ac}}{2a}$$

Binomial Theorem

$$(a + b)^n = a^n + \binom{n}{1}a^{n-1}b + \binom{n}{2}a^{n-2}b^2 + \ldots + \binom{n}{r}a^{n-r}b^r + \ldots + b^n,$$

where n is a positive integer and $\binom{n}{r} = \frac{n!}{(n-r)!r!}$

2. TRIGONOMETRY

Identities

$$\sin^2 A + \cos^2 A = 1$$

$$\sec^2 A = 1 + \tan^2 A$$

$$\operatorname{cosec}^2 A = 1 + \cot^2 A$$

Formulae for ΔABC

$$\frac{a}{\sin A} = \frac{b}{\sin B} = \frac{c}{\sin C}$$

$$a^2 = b^2 + c^2 - 2bc \cos A$$

$$\Delta = \frac{1}{2}bc \sin A$$

www.mymathscloud.com
My Maths Cloud

1 On each of the Venn diagrams below, shade the region indicated.

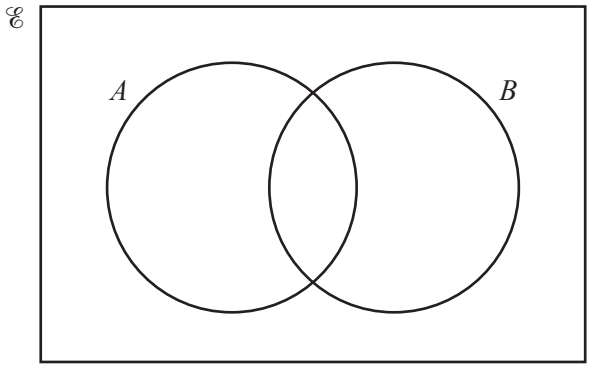

$(A' \cap B) \cup (A \cap B')$

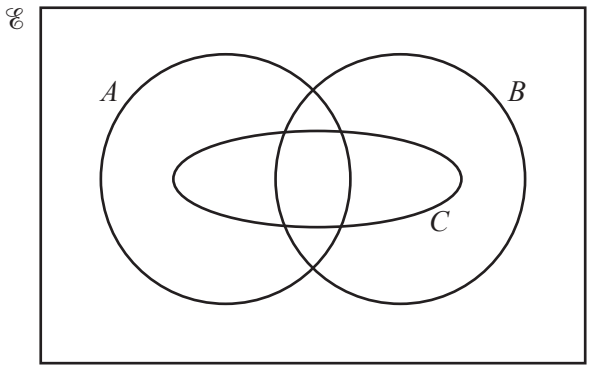

$(A \cap B) \cup C$

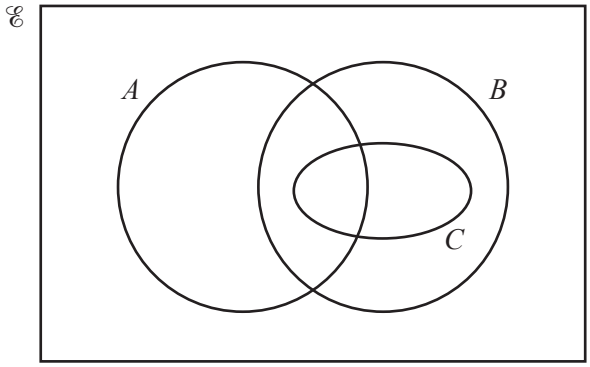

$A \cap B \cap C'$

[3]

www.mymathscloud.com
My Maths Cloud

2 Given that $y = 2\sin 3x + \cos 3x$, show that $\frac{d^2y}{dx^2} + \frac{dy}{dx} + 3y = k\sin 3x$, where k is a constant to be determined. [5]

www.mymathscloud.com
My Maths Cloud

3 A 5-digit code is formed using the following characters.

Letters	a	e	i	o	u	
Numbers	1	2	3	4	5	6
Symbols	@	*	#			

No character can be repeated in a code. Find the number of possible codes if

(i) there are no restrictions, [2]

(ii) the code starts with a symbol followed by two letters and then two numbers, [2]

(iii) the first two characters are numbers, and no other numbers appear in the code. [2]

4 Find the values of k for which the line $y = kx + 3$ does not meet the curve $y = x^2 + 5x + 12$. [5]

www.mymathscloud.com
My Maths Cloud

www.mymathscloud.com
My Maths Cloud

5 At the point where $x = 1$ on the curve $y = \dfrac{k}{(x+1)^2}$, the normal has a gradient of $\dfrac{1}{3}$.

(i) Find the value of the constant k. [4]

(ii) Using your value of k, find the equation of the tangent to the curve at $x = 2$. [3]

www.mymathscloud.com
My Maths Cloud

6 **(i)** Show that $\dfrac{\tan x}{1+\sec x}+\dfrac{1+\sec x}{\tan x}=\dfrac{2}{\sin x}$. [5]

(ii) Hence solve the equation $\dfrac{\tan x}{1+\sec x}+\dfrac{1+\sec x}{\tan x}=1+3\sin x$ for $0^\circ \leqslant x \leqslant 180^\circ$. [4]

www.mymathscloud.com
My Maths Cloud

www.mymathscloud.com
My Maths Cloud

7 **(a)** The cubic equation $x^3 + ax^2 + bx - 40 = 0$ has three positive integer roots. Two of the roots are 2 and 4. Find the other root and the value of each of the integers a and b. [4]

(b) **Do not use a calculator in this question.**

Solve the equation $x^3 - 5x^2 - 46x - 40 = 0$ given that it has three integer roots, only one of which is positive. [4]

www.mymathscloud.com
My Maths Cloud

8 **(i)** A particle A travels with a speed of $6.5\,\text{ms}^{-1}$ in the direction $-5\mathbf{i}-12\mathbf{j}$. Find the velocity, $\boldsymbol{v}_A$, of A. [2]

(ii) A particle B travels with velocity $\boldsymbol{v}_B = 12\mathbf{i}-9\mathbf{j}$. Find the speed, in ms^{-1}, of B. [2]

Particle A starts moving from the point with position vector $20\mathbf{i}-7\mathbf{j}$. At the same time particle B starts moving from the point with position vector $-67\mathbf{i}+11\mathbf{j}$.

(iii) Find $\boldsymbol{r}_A$, the position vector of A after t seconds, and $\boldsymbol{r}_B$, the position vector of B after t seconds. [2]

(iv) Find the time when the particles collide and the position vector of the point of collision. [3]

www.mymathscloud.com
My Maths Cloud

9

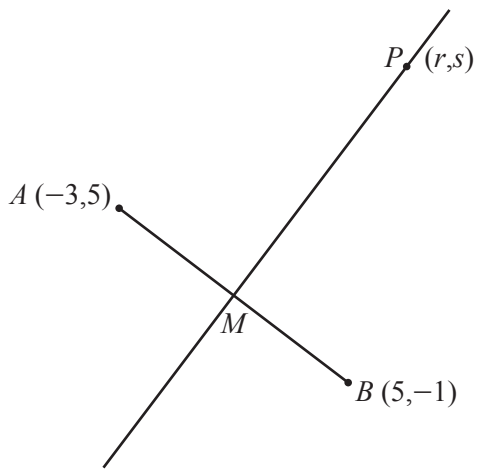

The diagram shows the points A (–3, 5) and B (5, –1). The mid-point of AB is M and the line PM is perpendicular to AB. The point P has coordinates (r, s).

(i) Find the equation of the line PM in the form $y = mx + c$, where m and c are exact constants. [5]

(ii) Hence find an expression for s in terms of r. [1]

(iii) Given that the length of PM is 10 units, find the value of r and of s. [3]

www.mymathscloud.com
My Maths Cloud

www.mymathscloud.com
My Maths Cloud

10 **(i)** Given that $y = \frac{\ln x}{x^2}$, find $\frac{dy}{dx}$. [3]

(ii) Find the coordinates of the stationary point on the curve $y = \frac{\ln x}{x^2}$. [3]

www.mymathscloud.com
My Maths Cloud

(iii) Using your answer to **part (i)**, find $\int \frac{\ln x}{x^3}\,dx$. [3]

(iv) Hence evaluate $\int_1^2 \frac{\ln x}{x^3}\,dx$. [2]

Question 11 is printed on the next page.

www.mymathscloud.com
My Maths Cloud

11 Do not use a calculator in this question.

Solve the quadratic equation $(\sqrt{5}-3)x^2+3x+(\sqrt{5}+3)=0$, giving your answers in the form $a+b\sqrt{5}$, where a and b are constants. [6]

Permission to reproduce items where third-party owned material protected by copyright is included has been sought and cleared where possible. Every reasonable effort has been made by the publisher (UCLES) to trace copyright holders, but if any items requiring clearance have unwittingly been included, the publisher will be pleased to make amends at the earliest possible opportunity.

To avoid the issue of disclosure of answer-related information to candidates, all copyright acknowledgements are reproduced online in the Cambridge Assessment International Education Copyright Acknowledgements Booklet. This is produced for each series of examinations and is freely available to download at www.cambridgeinternational.org after the live examination series.

Cambridge Assessment International Education is part of the Cambridge Assessment Group. Cambridge Assessment is the brand name of the University of Cambridge Local Examinations Syndicate (UCLES), which itself is a department of the University of Cambridge.

© UCLES 2019