www.mymathscloud.com
My Maths Cloud

UNIVERSITY OF CAMBRIDGE INTERNATIONAL EXAMINATIONS
General Certificate of Education
Advanced Subsidiary Level and Advanced Level

MATHEMATICS **9709/12**

Paper 1 Pure Mathematics 1 **(P1)** **October/November 2011**

1 hour 45 minutes

Additional Materials: Answer Booklet/Paper
Graph Paper
List of Formulae (MF9)

1691972400

READ THESE INSTRUCTIONS FIRST

If you have been given an Answer Booklet, follow the instructions on the front cover of the Booklet.
Write your Centre number, candidate number and name on all the work you hand in.
Write in dark blue or black pen.
You may use a soft pencil for any diagrams or graphs.
Do not use staples, paper clips, highlighters, glue or correction fluid.

Answer **all** the questions.
Give non-exact numerical answers correct to 3 significant figures, or 1 decimal place in the case of angles in degrees, unless a different level of accuracy is specified in the question.
The use of an electronic calculator is expected, where appropriate.
You are reminded of the need for clear presentation in your answers.

At the end of the examination, fasten all your work securely together.
The number of marks is given in brackets [ ] at the end of each question or part question.
The total number of marks for this paper is 75.
Questions carrying smaller numbers of marks are printed earlier in the paper, and questions carrying larger numbers of marks later in the paper.

This document consists of **4** printed pages.

© UCLES 2011
UNIVERSITY of CAMBRIDGE International Examinations
[Turn over

www.mymathscloud.com
My Maths Cloud

1 **(i)** Find the first 3 terms in the expansion of $(2 - y)^5$ in ascending powers of y. [2]

(ii) Use the result in part **(i)** to find the coefficient of x^2 in the expansion of $\left(2 - (2x - x^2)\right)^5$. [3]

2 The functions f and g are defined for $x \in \mathbb{R}$ by

$$\mathrm{f} : x \mapsto 3x + a,$$
$$\mathrm{g} : x \mapsto b - 2x,$$

where a and b are constants. Given that $\mathrm{ff}(2) = 10$ and $\mathrm{g}^{-1}(2) = 3$, find

(i) the values of a and b, [4]

(ii) an expression for $\mathrm{fg}(x)$. [2]

3 Relative to an origin O, the position vectors of points A and B are given by

$$\overrightarrow{OA} = 5\mathbf{i} + \mathbf{j} + 2\mathbf{k} \quad \text{and} \quad \overrightarrow{OB} = 2\mathbf{i} + 7\mathbf{j} + p\mathbf{k},$$

where p is a constant.

(i) Find the value of p for which angle AOB is $90°$. [3]

(ii) In the case where $p = 4$, find the vector which has magnitude 28 and is in the same direction as $\overrightarrow{AB}$. [4]

4 The equation of a curve is $y^2 + 2x = 13$ and the equation of a line is $2y + x = k$, where k is a constant.

(i) In the case where $k = 8$, find the coordinates of the points of intersection of the line and the curve. [4]

(ii) Find the value of k for which the line is a tangent to the curve. [3]

5 **(i)** Sketch, on the same diagram, the graphs of $y = \sin x$ and $y = \cos 2x$ for $0° \leqslant x \leqslant 180°$. [3]

(ii) Verify that $x = 30°$ is a root of the equation $\sin x = \cos 2x$, and state the other root of this equation for which $0° \leqslant x \leqslant 180°$. [2]

(iii) Hence state the set of values of x, for $0° \leqslant x \leqslant 180°$, for which $\sin x < \cos 2x$. [2]

www.mymathscloud.com
My Maths Cloud

6

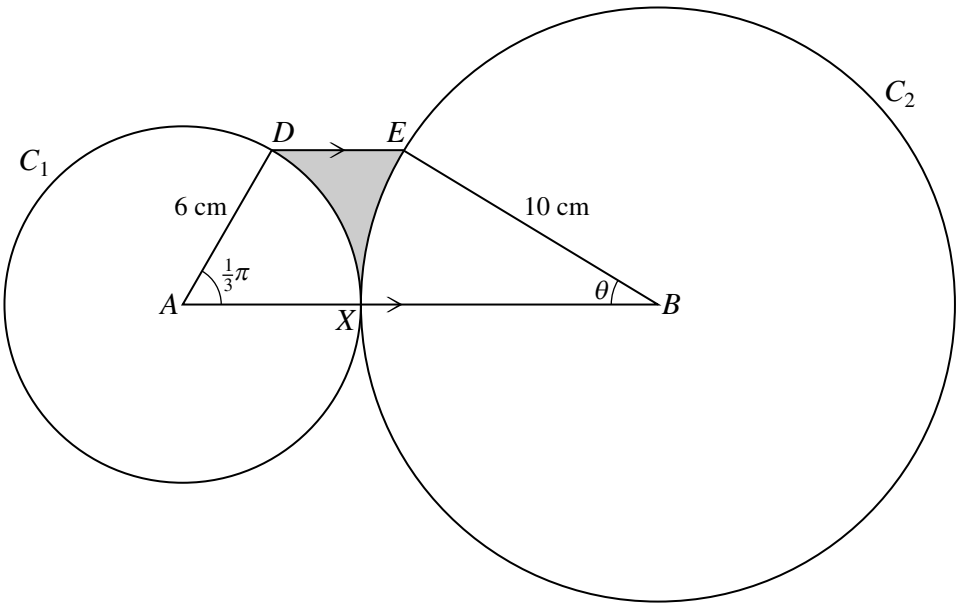

The diagram shows a circle C_1 touching a circle C_2 at a point X. Circle C_1 has centre A and radius 6 cm, and circle C_2 has centre B and radius 10 cm. Points D and E lie on C_1 and C_2 respectively and DE is parallel to AB. Angle $DAX = \frac{1}{3}\pi$ radians and angle $EBX = \theta$ radians.

(i) By considering the perpendicular distances of D and E from AB, show that the exact value of θ is $\sin^{-1}\left(\frac{3\sqrt{3}}{10}\right)$. [3]

(ii) Find the perimeter of the shaded region, correct to 4 significant figures. [5]

7 A curve is such that $\frac{dy}{dx} = 5 - \frac{8}{x^2}$. The line $3y + x = 17$ is the normal to the curve at the point P on the curve. Given that the x-coordinate of P is positive, find

(i) the coordinates of P, [4]

(ii) the equation of the curve. [4]

8 The equation of a curve is $y = \sqrt{(8x - x^2)}$. Find

(i) an expression for $\frac{dy}{dx}$, and the coordinates of the stationary point on the curve, [4]

(ii) the volume obtained when the region bounded by the curve and the x-axis is rotated through $360°$ about the x-axis. [4]

[Questions 9 and 10 are printed on the next page.]

www.mymathscloud.com
My Maths Cloud

9

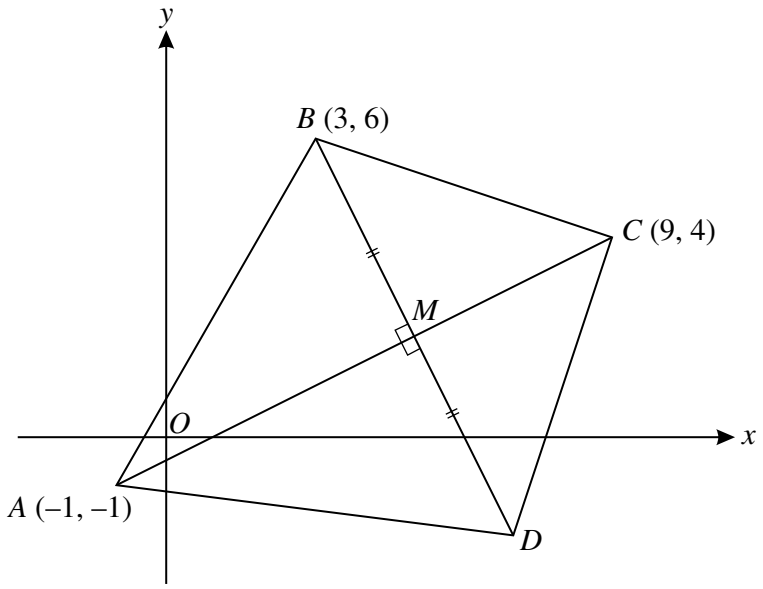

The diagram shows a quadrilateral $ABCD$ in which the point A is $(-1, -1)$, the point B is $(3, 6)$ and the point C is $(9, 4)$. The diagonals AC and BD intersect at M. Angle $BMA = 90°$ and $BM = MD$. Calculate

(i) the coordinates of M and D, [7]

(ii) the ratio $AM : MC$. [2]

10 **(a)** An arithmetic progression contains 25 terms and the first term is -15. The sum of all the terms in the progression is 525. Calculate

(i) the common difference of the progression, [2]

(ii) the last term in the progression, [2]

(iii) the sum of all the positive terms in the progression. [2]

(b) A college agrees a sponsorship deal in which grants will be received each year for sports equipment. This grant will be \$4000 in 2012 and will increase by 5% each year. Calculate

(i) the value of the grant in 2022, [2]

(ii) the total amount the college will receive in the years 2012 to 2022 inclusive. [2]

Permission to reproduce items where third-party owned material protected by copyright is included has been sought and cleared where possible. Every reasonable effort has been made by the publisher (UCLES) to trace copyright holders, but if any items requiring clearance have unwittingly been included, the publisher will be pleased to make amends at the earliest possible opportunity.

University of Cambridge International Examinations is part of the Cambridge Assessment Group. Cambridge Assessment is the brand name of University of Cambridge Local Examinations Syndicate (UCLES), which is itself a department of the University of Cambridge.

© UCLES 2011