Trigonometry in right-angled triangles

A LEVEL LINKS
Scheme of work: 4a. Trigonometric ratios and graphs

Key points

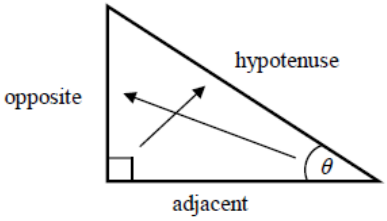

- In a right-angled triangle:
  - the side opposite the right angle is called the hypotenuse
  - the side opposite the angle θ is called the opposite
  - the side next to the angle θ is called the adjacent.

- In a right-angled triangle:
  - the ratio of the opposite side to the hypotenuse is the sine of angle θ, $\sin\theta = \dfrac{\text{opp}}{\text{hyp}}$
  - the ratio of the adjacent side to the hypotenuse is the cosine of angle θ, $\cos\theta = \dfrac{\text{adj}}{\text{hyp}}$
  - the ratio of the opposite side to the adjacent side is the tangent of angle θ, $\tan\theta = \dfrac{\text{opp}}{\text{adj}}$

- If the lengths of two sides of a right-angled triangle are given, you can find a missing angle using the inverse trigonometric functions: $\sin^{-1}$, $\cos^{-1}$, $\tan^{-1}$.

- The sine, cosine and tangent of some angles may be written exactly.

	0	**30°**	**45°**	**60°**	**90°**
sin	0	$\frac{1}{2}$	$\frac{\sqrt{2}}{2}$	$\frac{\sqrt{3}}{2}$	1
cos	1	$\frac{\sqrt{3}}{2}$	$\frac{\sqrt{2}}{2}$	$\frac{1}{2}$	0
tan	0	$\frac{\sqrt{3}}{3}$	1	$\sqrt{3}$	

Examples

Example 1

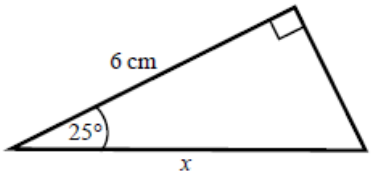

Calculate the length of side x.
Give your answer correct to 3 significant figures.

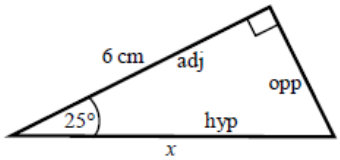	**1** Always start by labelling the sides.
$\cos\theta = \frac{\text{adj}}{\text{hyp}}$	**2** You are given the adjacent and the hypotenuse so use the cosine ratio.
$\cos 25° = \frac{6}{x}$	**3** Substitute the sides and angle into the cosine ratio.
$x = \frac{6}{\cos 25°}$	**4** Rearrange to make x the subject.
$x = 6.620\,267\,5...$	**5** Use your calculator to work out $6 \div \cos 25°$.
$x = 6.62$ cm	**6** Round your answer to 3 significant figures and write the units in your answer.

Example 2

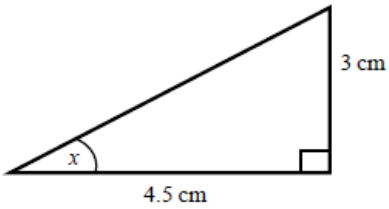

Calculate the size of angle x.
Give your answer correct to 3 significant figures.

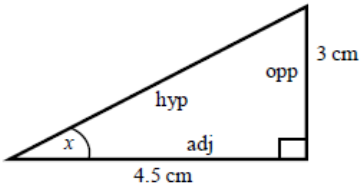	**1** Always start by labelling the sides.
$\tan\theta = \frac{\text{opp}}{\text{adj}}$	**2** You are given the opposite and the adjacent so use the tangent ratio.
$\tan x = \frac{3}{4.5}$	**3** Substitute the sides and angle into the tangent ratio.
$x = \tan^{-1}\left(\frac{3}{4.5}\right)$	**4** Use $\tan^{-1}$ to find the angle.
$x = 33.690\,067\,5...$	**5** Use your calculator to work out $\tan^{-1}(3 \div 4.5)$.
$x = 33.7°$	**6** Round your answer to 3 significant figures and write the units in your answer.

Example 3

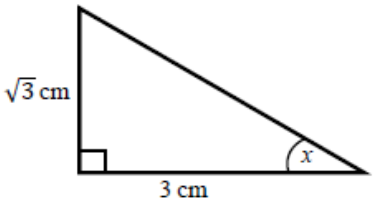

Calculate the exact size of angle x.

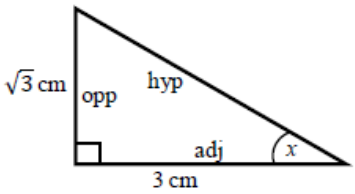 $\tan\theta = \frac{\text{opp}}{\text{adj}}$ $\tan x = \frac{\sqrt{3}}{3}$ $x = 30°$	**1** Always start by labelling the sides. **2** You are given the opposite and the adjacent so use the tangent ratio. **3** Substitute the sides and angle into the tangent ratio. **4** Use the table from the key points to find the angle.

Practice

1 Calculate the length of the unknown side in each triangle.
Give your answers correct to 3 significant figures.

a

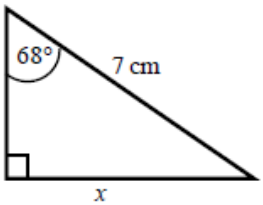

b

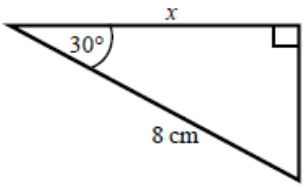

c

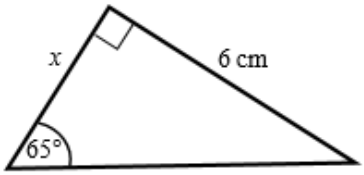

d

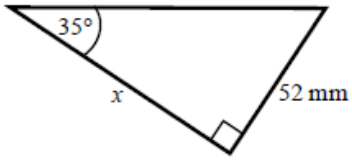

e

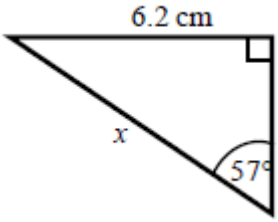

f

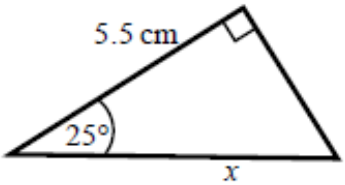

2 Calculate the size of angle x in each triangle.
Give your answers correct to 1 decimal place.

a

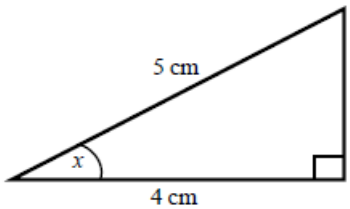

b

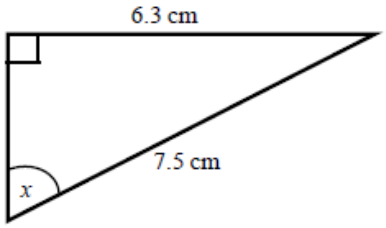

c

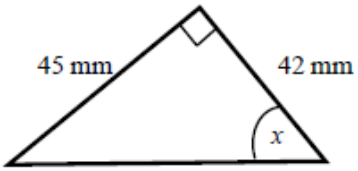

d

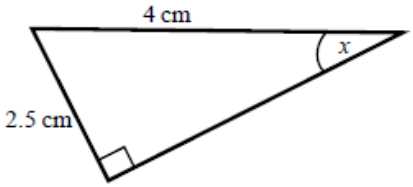

3

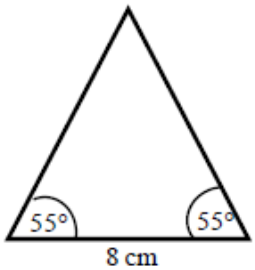

Work out the height of the isosceles triangle.
Give your answer correct to 3 significant figures.

> **Hint:**
>
> Split the triangle into two right-angled triangles.

4

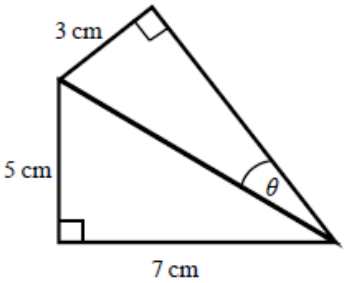

Calculate the size of angle θ.
Give your answer correct to 1 decimal place.

> **Hint:**
>
> First work out the length of the common side to both triangles, leaving your answer in surd form.

5 Find the exact value of x in each triangle.

a

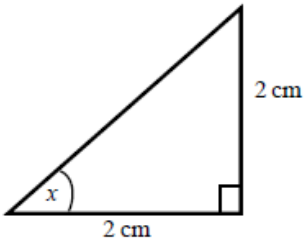

b

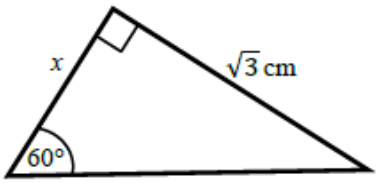

c

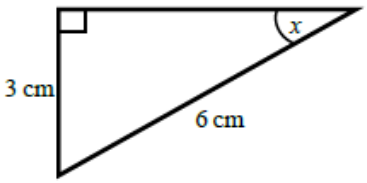

d

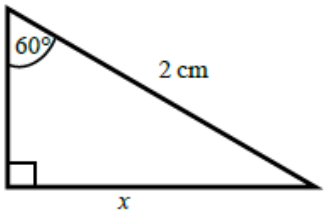

The cosine rule

A LEVEL LINKS
Scheme of work: 4a. Trigonometric ratios and graphs
Textbook: Pure Year 1, 9.1 The cosine rule

Key points

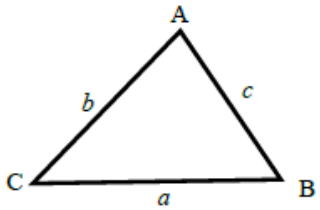

- a is the side opposite angle A.
  b is the side opposite angle B.
  c is the side opposite angle C.

- You can use the cosine rule to find the length of a side when two sides and the included angle are given.
- To calculate an unknown side use the formula $a^2 = b^2 + c^2 - 2bc\cos A$.
- Alternatively, you can use the cosine rule to find an unknown angle if the lengths of all three sides are given.
- To calculate an unknown angle use the formula $\cos A = \dfrac{b^2 + c^2 - a^2}{2bc}$.

Examples

Example 4

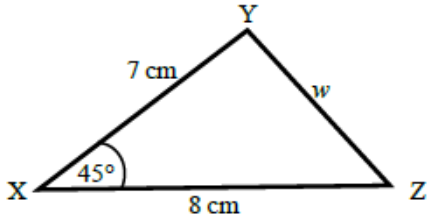

Work out the length of side w.
Give your answer correct to 3 significant figures.

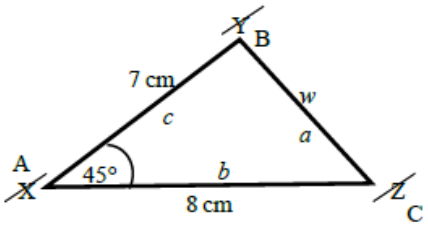	**1** Always start by labelling the angles and sides.
$a^2 = b^2 + c^2 - 2bc\cos A$	**2** Write the cosine rule to find the side.
$w^2 = 8^2 + 7^2 - 2\times 8\times 7\times \cos 45°$	**3** Substitute the values a, b and A into the formula.
$w^2 = 33.804\,040\,51...$ $w = \sqrt{33.80404051}$ $w = 5.81$ cm	**4** Use a calculator to find w^2 and then w. **5** Round your final answer to 3 significant figures and write the units in your answer.

Example 5

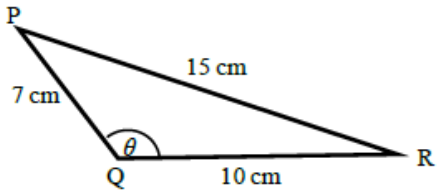

Work out the size of angle θ.
Give your answer correct to 1 decimal place.

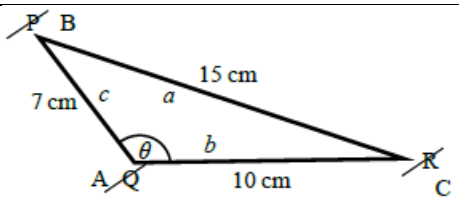 $\cos A = \dfrac{b^2 + c^2 - a^2}{2bc}$ $\cos\theta = \dfrac{10^2 + 7^2 - 15^2}{2 \times 10 \times 7}$ $\cos\theta = \dfrac{-76}{140}$ $\theta = 122.878\,349...$ $\theta = 122.9°$	**1** Always start by labelling the angles and sides. **2** Write the cosine rule to find the angle. **3** Substitute the values a, b and c into the formula. **4** Use $\cos^{-1}$ to find the angle. **5** Use your calculator to work out $\cos^{-1}(-76 \div 140)$. **6** Round your answer to 1 decimal place and write the units in your answer.

Practice

6 Work out the length of the unknown side in each triangle.
Give your answers correct to 3 significant figures.

a

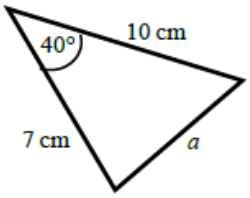

b

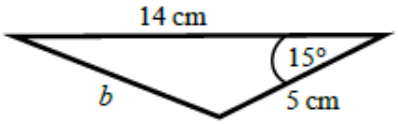

c

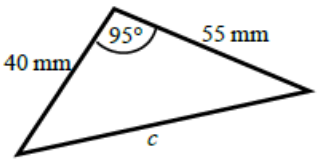

d

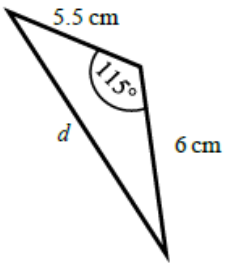

7 Calculate the angles labelled θ in each triangle.
Give your answer correct to 1 decimal place.

a

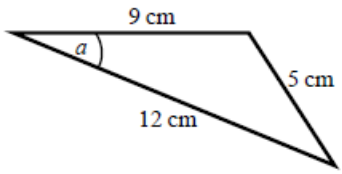

b

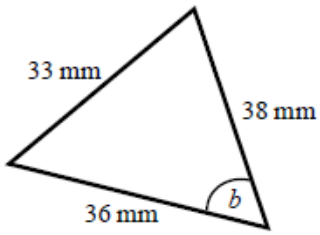

c

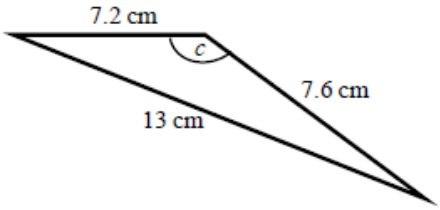

d

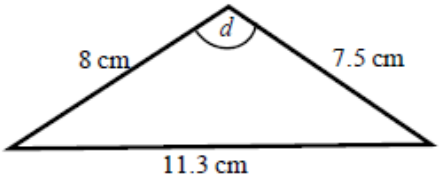

8

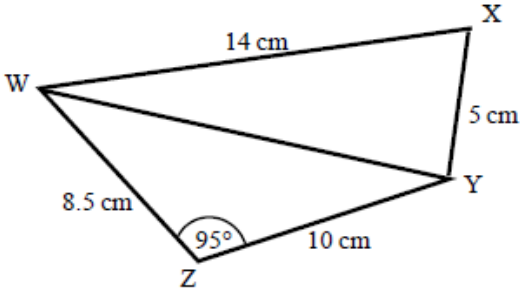

a Work out the length of WY.
Give your answer correct to
3 significant figures.

b Work out the size of angle WXY.
Give your answer correct to
1 decimal place.

The sine rule

A LEVEL LINKS
Scheme of work: 4a. Trigonometric ratios and graphs
Textbook: Pure Year 1, 9.2 The sine rule

Key points

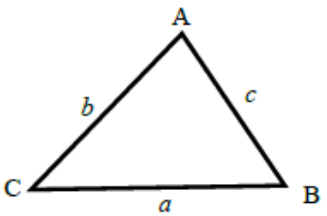

- a is the side opposite angle A.
  b is the side opposite angle B.
  c is the side opposite angle C.

- You can use the sine rule to find the length of a side when its opposite angle and another opposite side and angle are given.
- To calculate an unknown side use the formula $\frac{a}{\sin A} = \frac{b}{\sin B} = \frac{c}{\sin C}$.
- Alternatively, you can use the sine rule to find an unknown angle if the opposite side and another opposite side and angle are given.
- To calculate an unknown angle use the formula $\frac{\sin A}{a} = \frac{\sin B}{b} = \frac{\sin C}{c}$.

Examples

Example 6

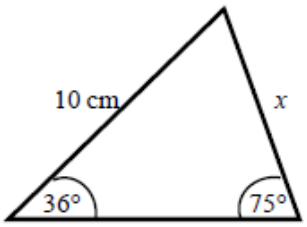

Work out the length of side x.
Give your answer correct to 3 significant figures.

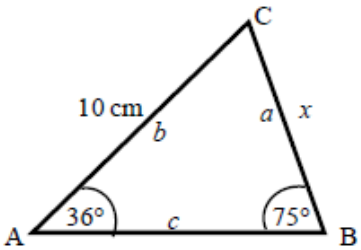	**1** Always start by labelling the angles and sides.
$\frac{a}{\sin A} = \frac{b}{\sin B}$	**2** Write the sine rule to find the side.
$\frac{x}{\sin 36°} = \frac{10}{\sin 75°}$	**3** Substitute the values a, b, A and B into the formula.
$x = \frac{10 \times \sin 36°}{\sin 75°}$	**4** Rearrange to make x the subject.
$x = 6.09$ cm	**5** Round your answer to 3 significant figures and write the units in your answer.

Example 7

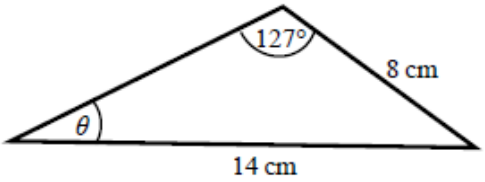

Work out the size of angle θ.
Give your answer correct to 1 decimal place.

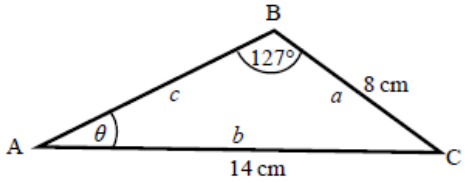 $\frac{\sin A}{a} = \frac{\sin B}{b}$ $\frac{\sin\theta}{8} = \frac{\sin 127°}{14}$ $\sin\theta = \frac{8 \times \sin 127°}{14}$ $\theta = 27.2°$	**1** Always start by labelling the angles and sides. **2** Write the sine rule to find the angle. **3** Substitute the values a, b, A and B into the formula. **4** Rearrange to make $\sin\theta$ the subject. **5** Use $\sin^{-1}$ to find the angle. Round your answer to 1 decimal place and write the units in your answer.

Practice

9 Find the length of the unknown side in each triangle.
Give your answers correct to 3 significant figures.

a

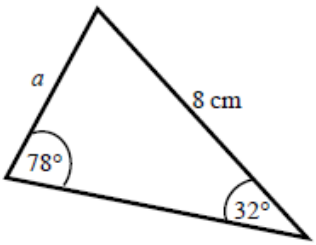

b

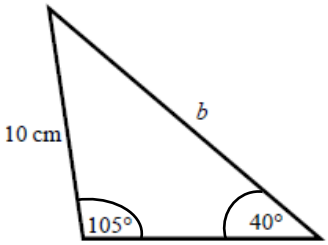

c

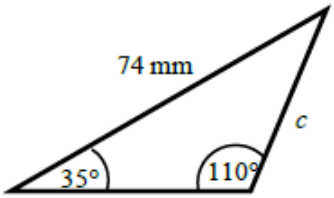

d

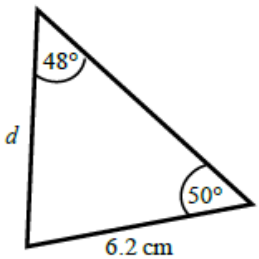

10 Calculate the angles labelled θ in each triangle.
Give your answer correct to 1 decimal place.

a

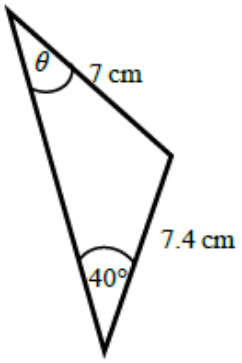

b

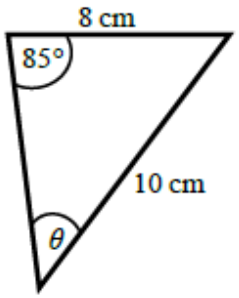

c

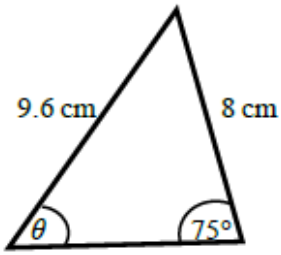

d

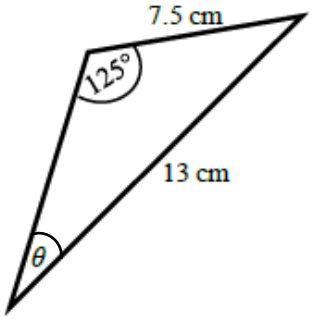

11

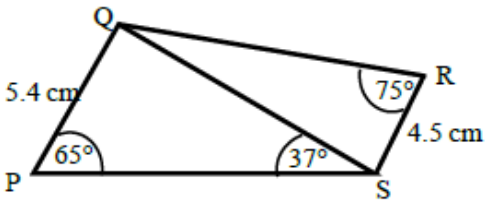

a Work out the length of QS.
Give your answer correct to 3 significant figures.

b Work out the size of angle RQS.
Give your answer correct to 1 decimal place.

Areas of triangles

A LEVEL LINKS
Scheme of work: 4a. Trigonometric ratios and graphs
Textbook: Pure Year 1, 9.3 Areas of triangles

Key points

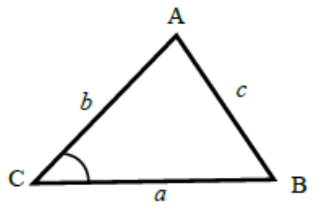

- a is the side opposite angle A.
  b is the side opposite angle B.
  c is the side opposite angle C.
- The area of the triangle is $\frac{1}{2}ab\sin C$.

Examples

Example 8

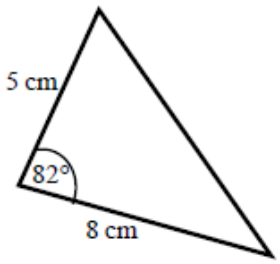

Find the area of the triangle.

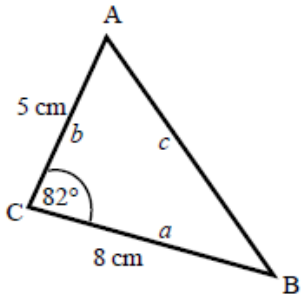	**1** Always start by labelling the sides and angles of the triangle.
Area = $\frac{1}{2}ab\sin C$	**2** State the formula for the area of a triangle.
Area = $\frac{1}{2}\times 8\times 5\times \sin 82°$	**3** Substitute the values of a, b and C into the formula for the area of a triangle.
Area = 19.805 361...	**4** Use a calculator to find the area.
Area = 19.8 cm^2	**5** Round your answer to 3 significant figures and write the units in your answer.

Practice

12 Work out the area of each triangle.
Give your answers correct to 3 significant figures.

a

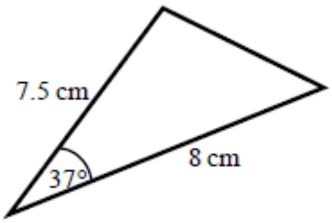

b

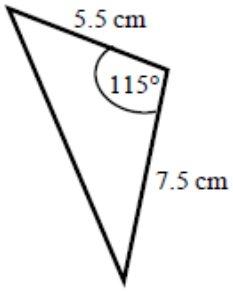

c

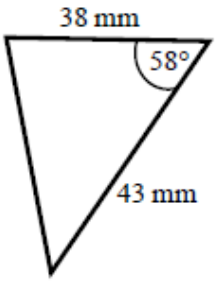

13

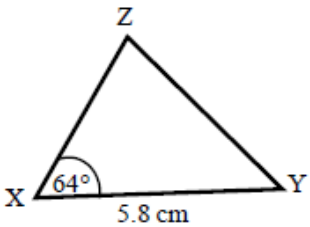

The area of triangle XYZ is 13.3 cm^2.
Work out the length of XZ.

> **Hint:**
>
> Rearrange the formula to make a side the subject.

Extend

14 Find the size of each lettered angle or side.
Give your answers correct to 3 significant figures.

> **Hint:**
>
> For each one, decide whether to use the cosine or sine rule.

a

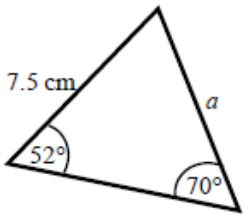

b

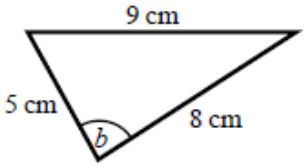

c

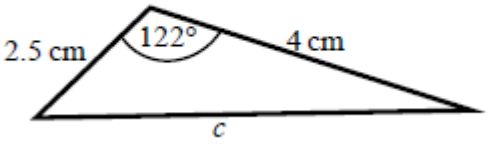

d

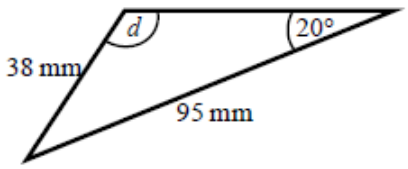

15

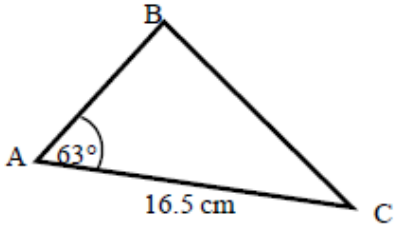

The area of triangle ABC is 86.7 cm^2.
Work out the length of BC.
Give your answer correct to 3 significant figures.

Answers

1	**a**	6.49 cm	**b**	6.93 cm	**c**	2.80 cm		
	d	74.3 mm	**e**	7.39 cm	**f**	6.07 cm		
2	**a**	36.9°	**b**	57.1°	**c**	47.0°	**d**	38.7°
3	5.71 cm							
4	20.4°							
5	**a**	45°	**b**	1 cm	**c**	30°	**d**	$\sqrt{3}$ cm
6	**a**	6.46 cm	**b**	9.26 cm	**c**	70.8 mm	**d**	9.70 cm
7	**a**	22.2°	**b**	52.9°	**c**	122.9°	**d**	93.6°
8	**a**	13.7 cm	**b**	76.0°				
9	**a**	4.33 cm	**b**	15.0 cm	**c**	45.2 mm	**d**	6.39 cm
10	**a**	42.8°	**b**	52.8°	**c**	53.6°	**d**	28.2°
11	**a**	8.13 cm	**b**	32.3°				
12	**a**	18.1 cm^2	**b**	18.7 cm^2	**c**	693 mm^2		
13	5.10 cm							
14	**a**	6.29 cm	**b**	84.3°	**c**	5.73 cm	**d**	58.8°
15	15.3 cm							